Exciting Outdoor Math

P

Preschool

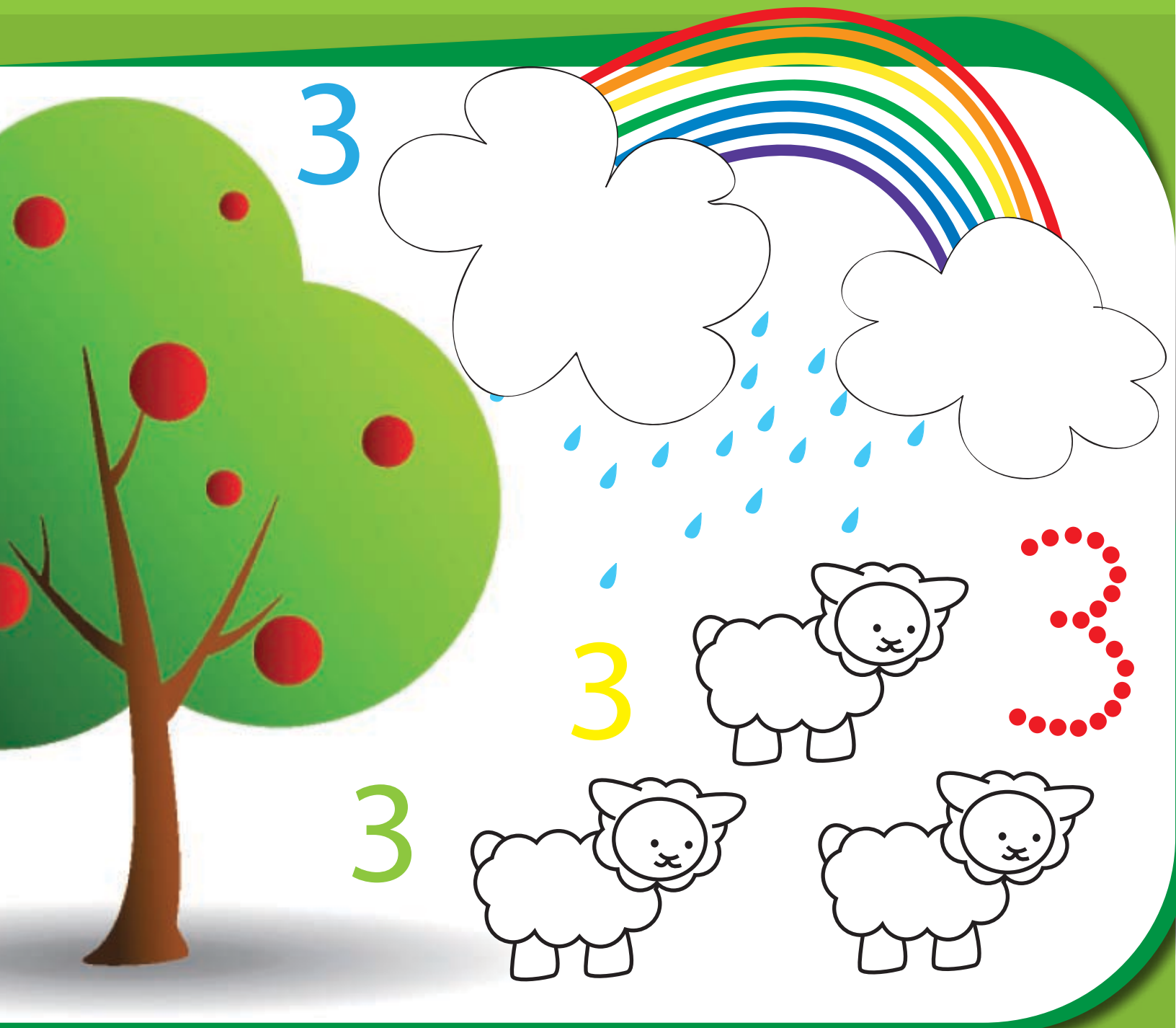

education.com

Table of Contents

Exciting Outdoor Math

Number Tracing: Zero
Number Tracing: One
Number Tracing: Two
Number Tracing: Three
Number Tracing: Four
Number Tracing: Five
Count and Color the Raindrops
Circle What Belongs
How Many Colors Does a Rainbow Have?
Preschool Math: Day and Night
Birdy Birds
How Many Are There? #1
How Many Are There? #2
Add the Numbers
Preschool Math: Subtraction

Certificate of Completion

Want more workbooks? Join Education.com Plus to save time and money.
http://www.education.com/education-plus/

Copyright © 2012 Education.com. All Rights Reserved

0 Zero

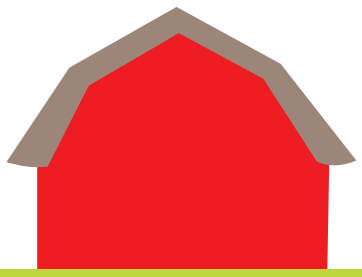

Trace the number 0, then write your own.

How many animals do you see in the picture?
Color a square on the graph for each animal.

Copyright 2008-2009 Education.com

Created by : education.com
www.education.com/worksheets

One

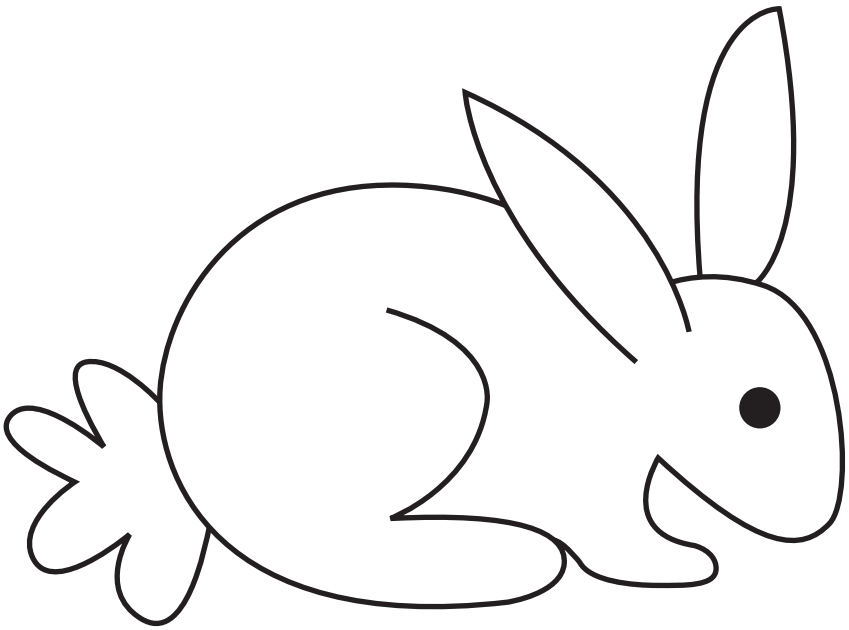

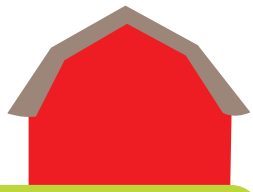

This is the number 1.
There is 1 rabbit at the farm. Color the rabbit.

Trace the number 1.

Copyright 2008-2009 Education.com

Created by : education.com
www.education.com/worksheets

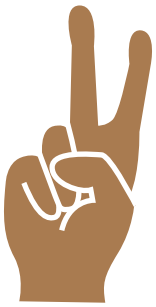

Two

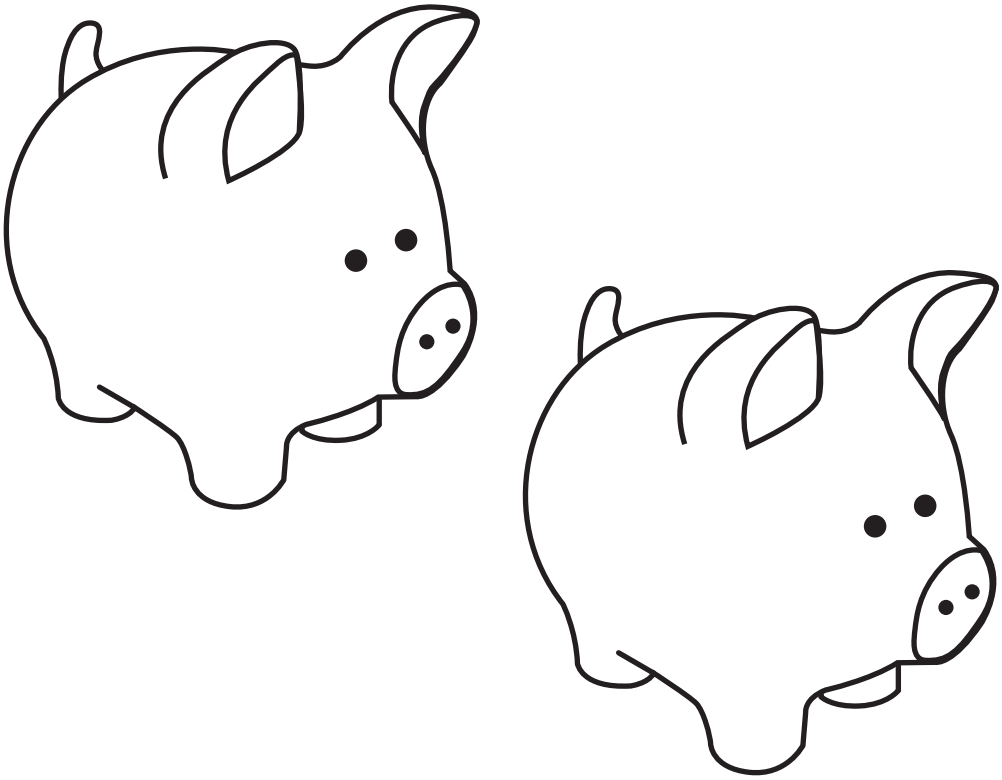

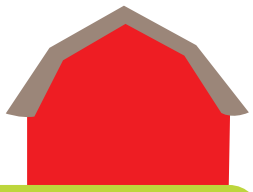

This is the number 2.
There are 2 piglets at the farm. Color the piglets.

2 2 2 2 2 2

Trace the number 2.

Created by : education.com
www.education.com/worksheets

Copyright 2008-2009 Education.com

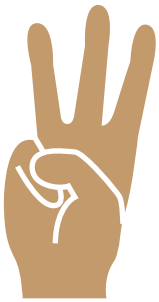

Three

This is the number 3.

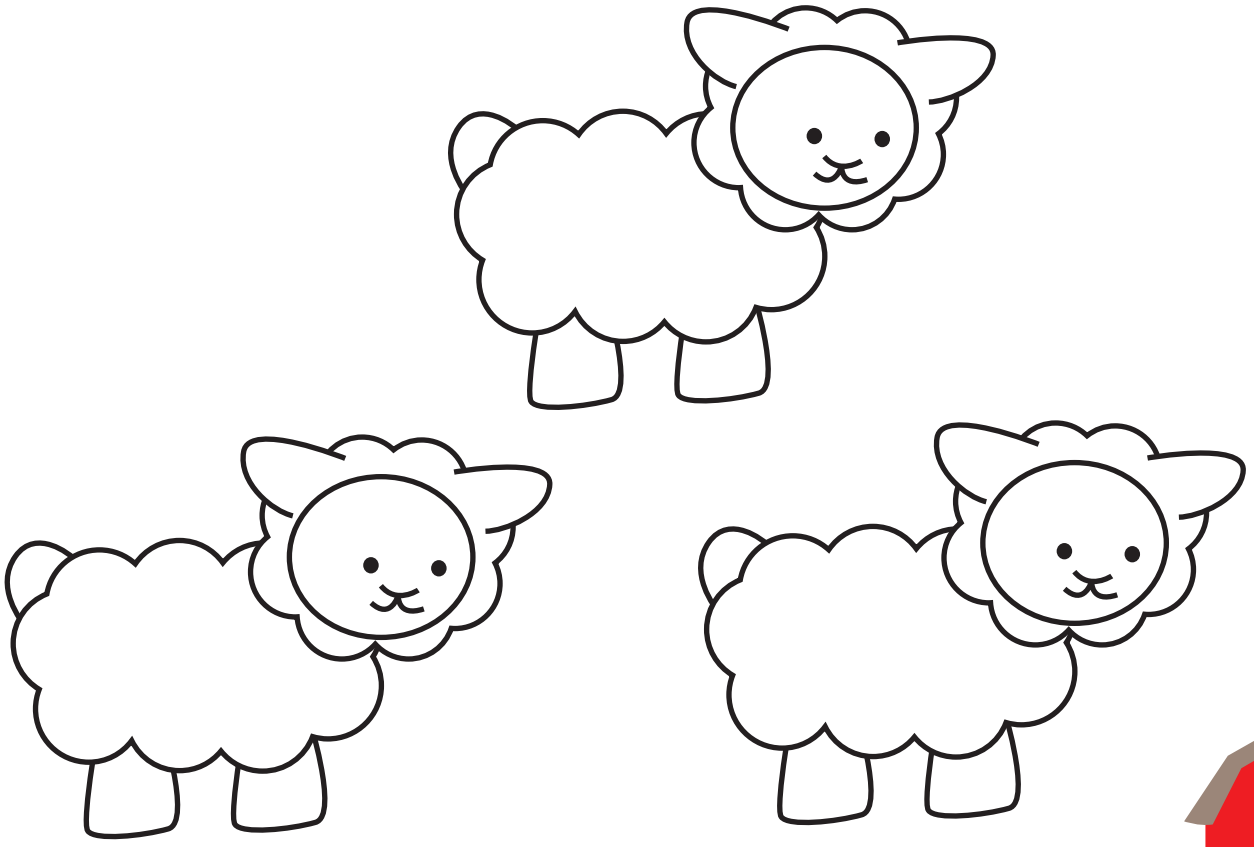

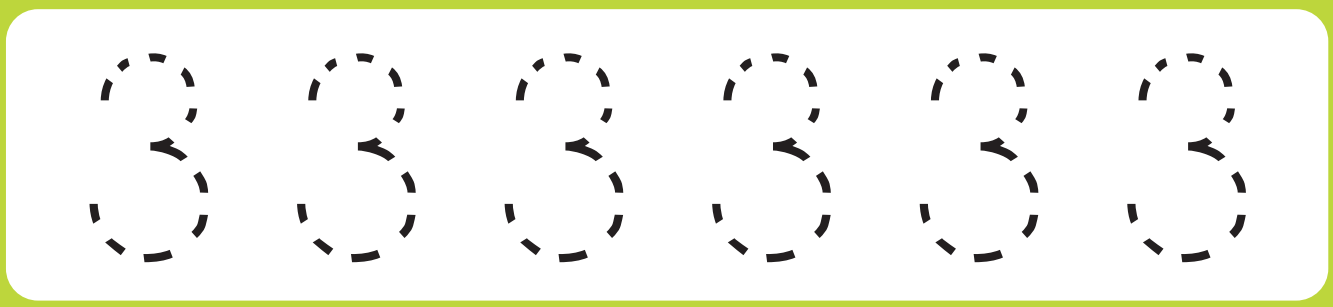

There are 3 sheep at the farm. Color the sheep.

Trace the number 3.

Created by : education.com
www.education.com/worksheets

Copyright 2008-2009 Education.com

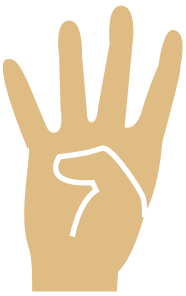

Four

This is the number 4.

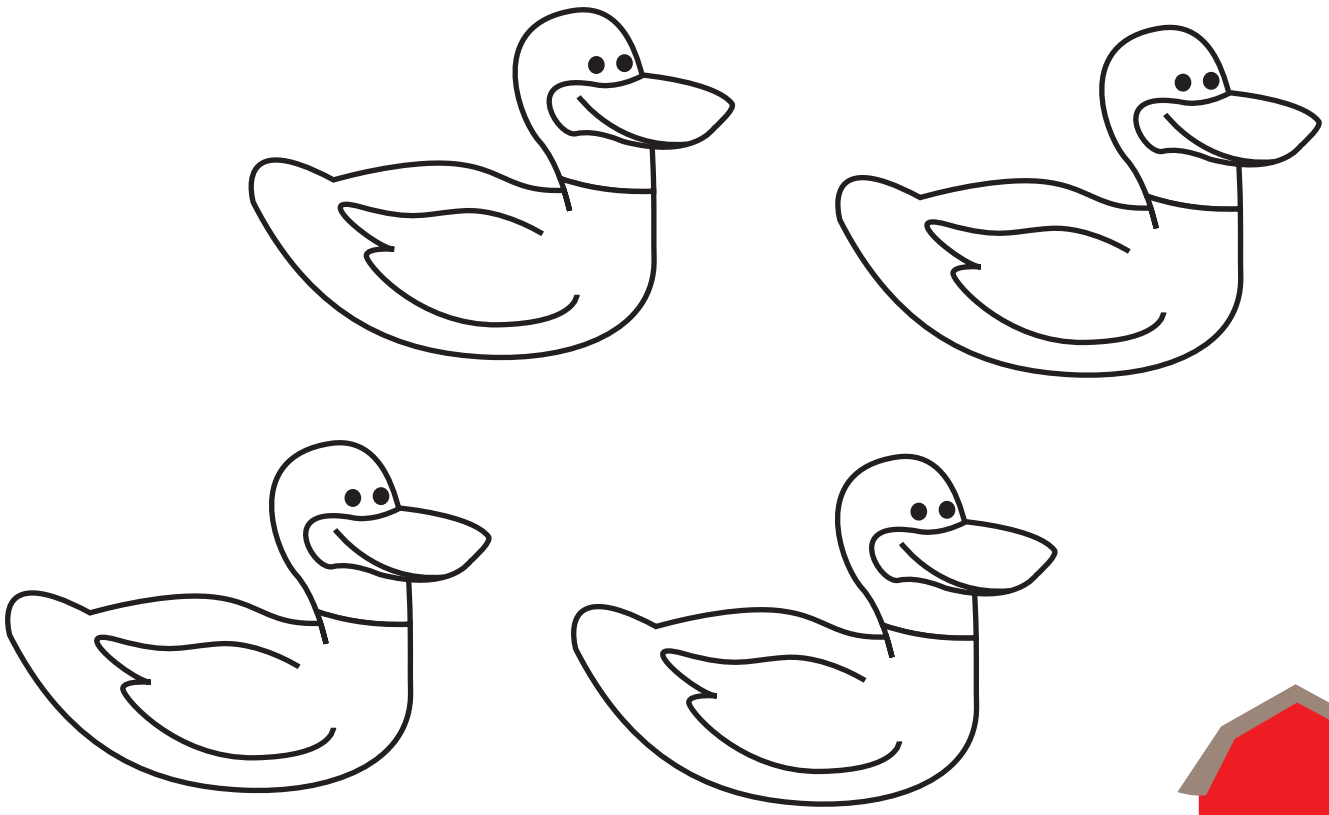

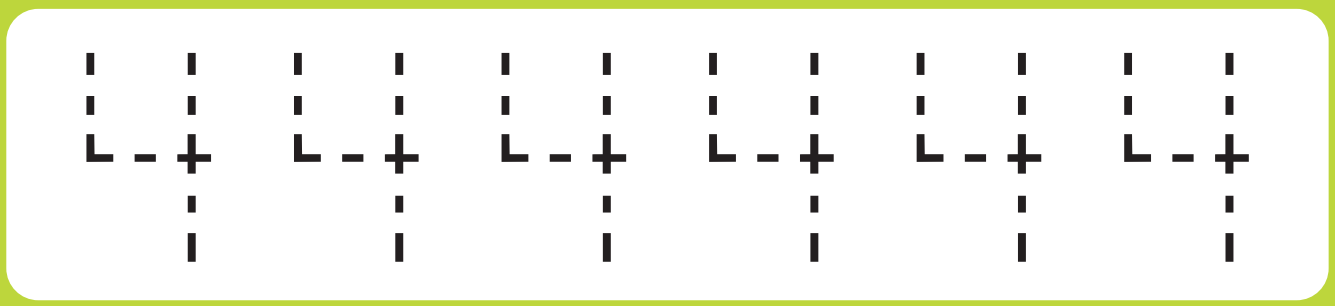

There are 4 ducks at the farm. Color the ducks.

Trace the number 4.

Copyright 2008-2009 Education.com

Created by : education.com
www.education.com/worksheets

Five

This is the number 5.

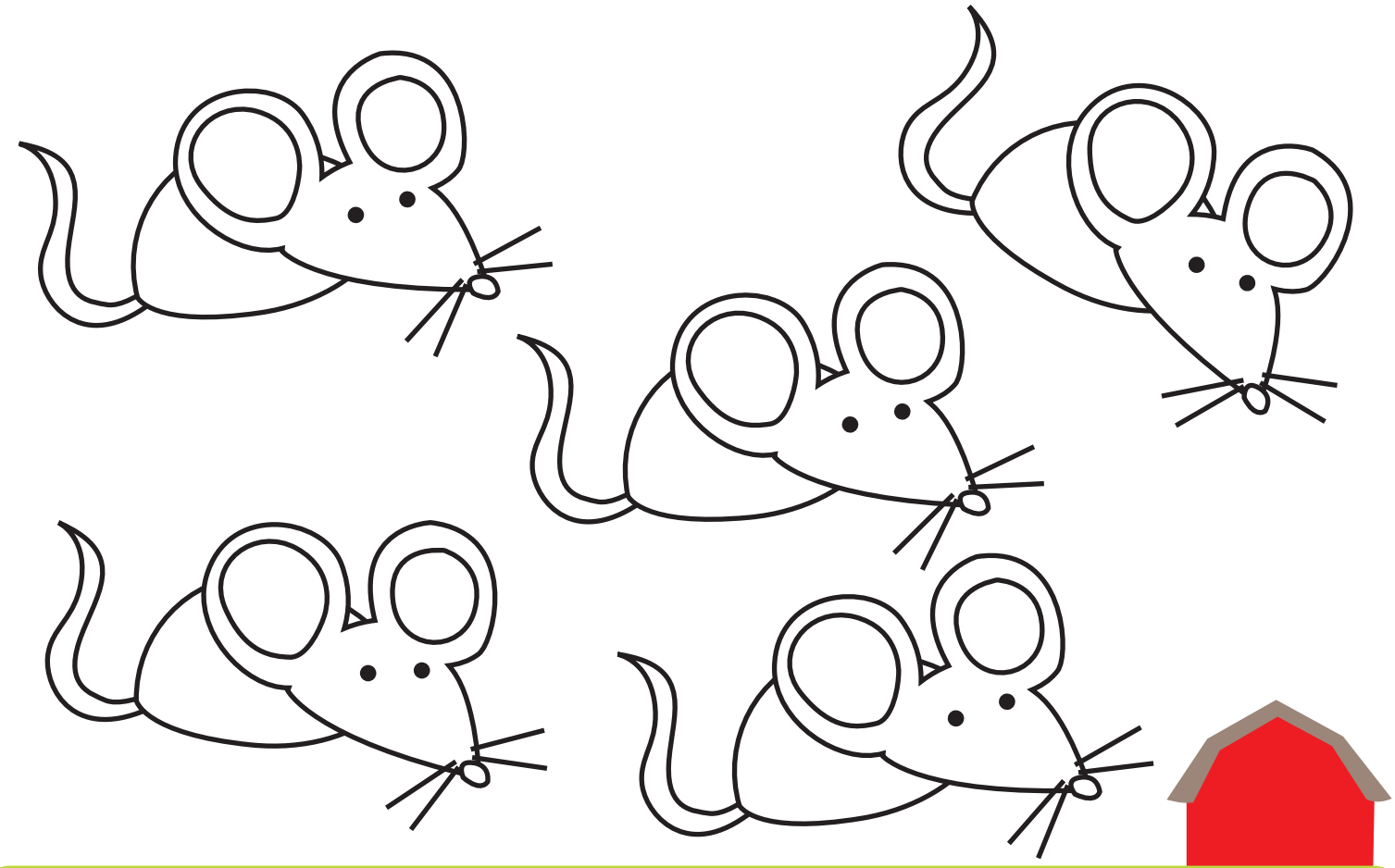

There are 5 mice at the farm. Color the mice.

5 5 5 5 5 5

Trace the number 5.

Created by : education.com
www.education.com/worksheets

Copyright 2008-2009 Education.com

Color the rain drops and match the number!

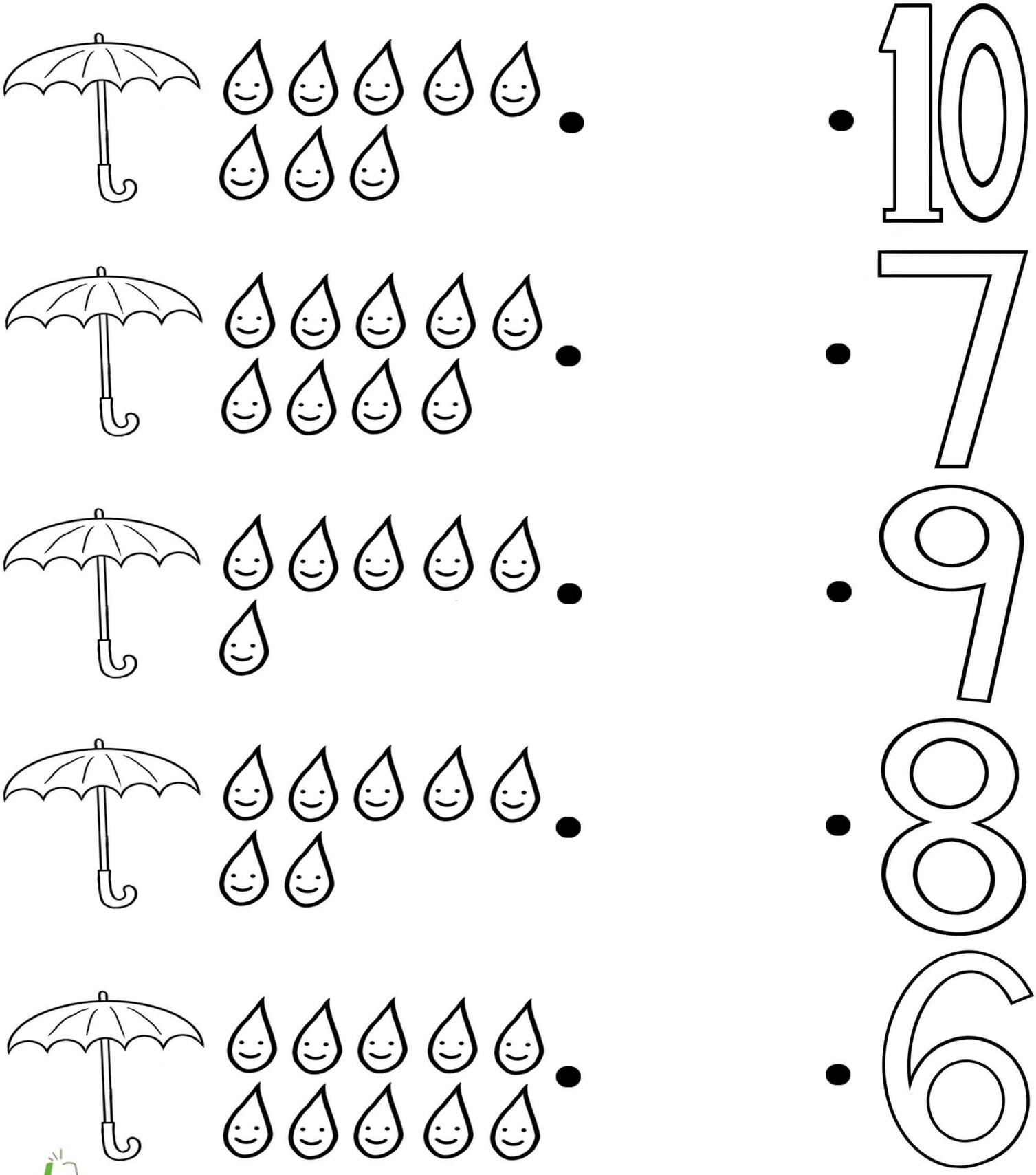

education.com Copyright © 2011-2012 by Education.com

More worksheets at www.education.com/worksheets

CIRCLE WHAT BELONGS

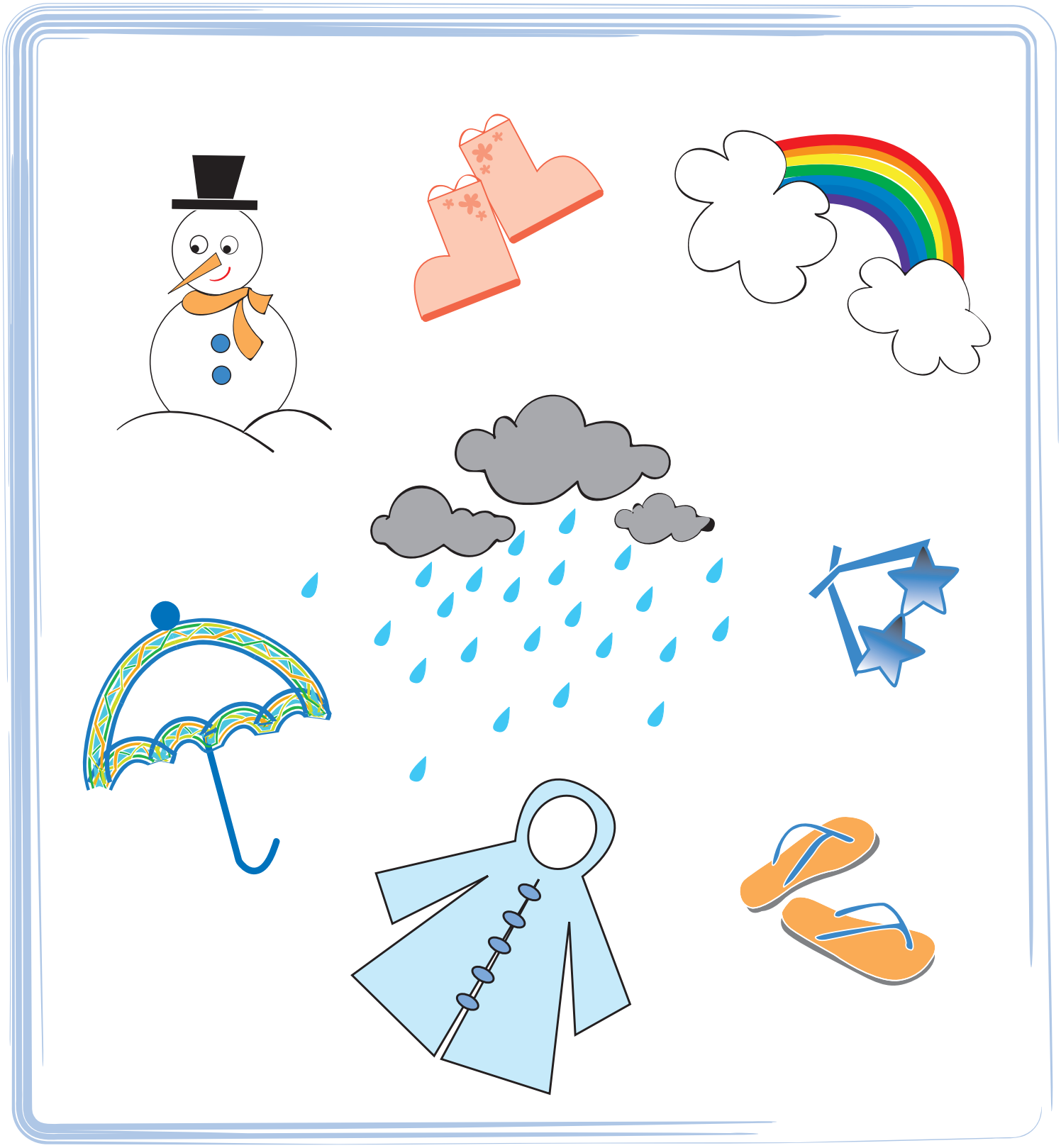

CIRCLE WHAT YOU SEE ON A RAINY DAY.

Copyright 2010-2011 Education.com

created by: education.com
www.education.com/worksheets

How many colors does a rainbow have?

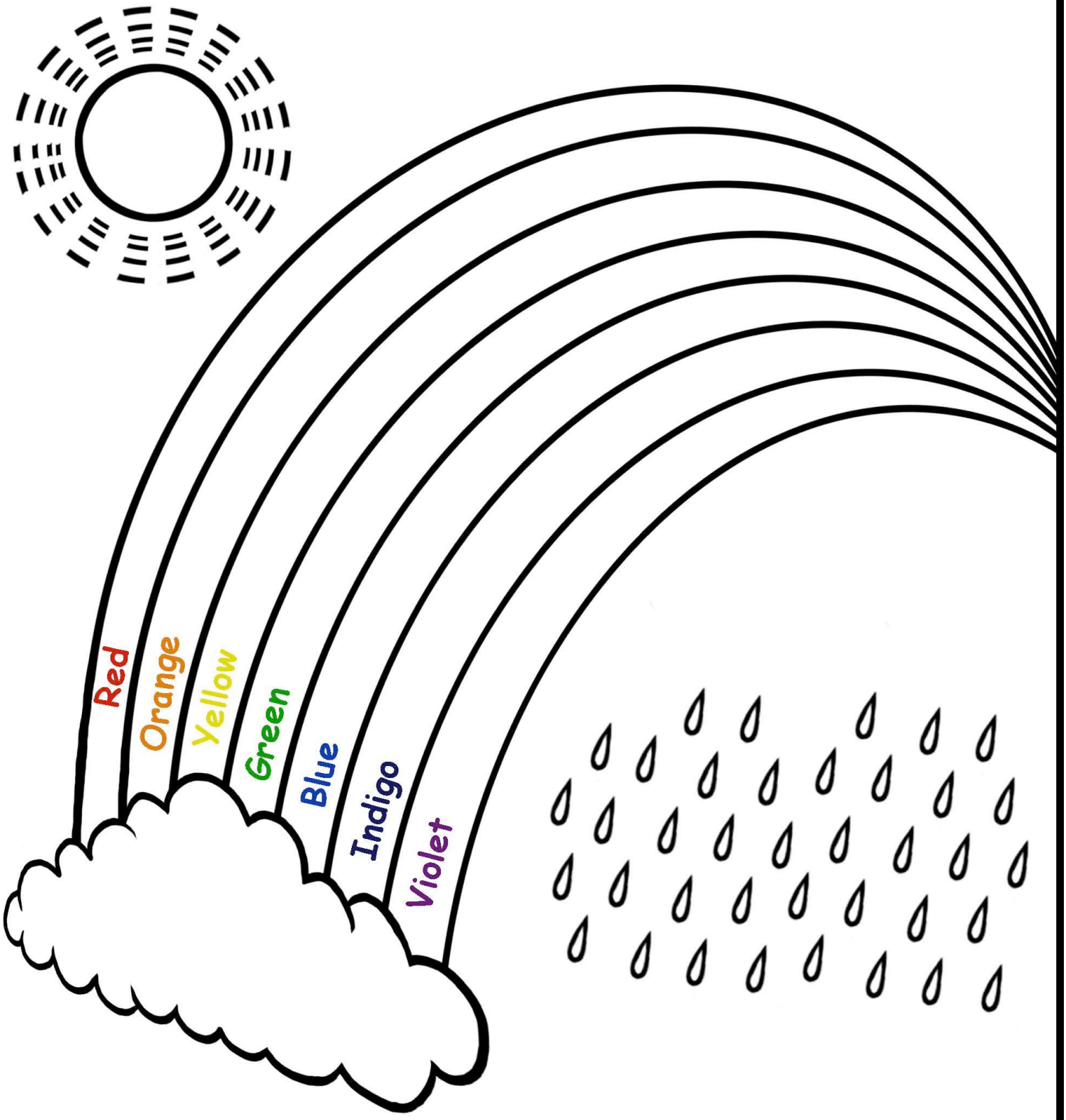

education.com Copyright © 2011-2012 by Education.com

More worksheets at www.education.com/worksheets

Preschool MATH Day and Night

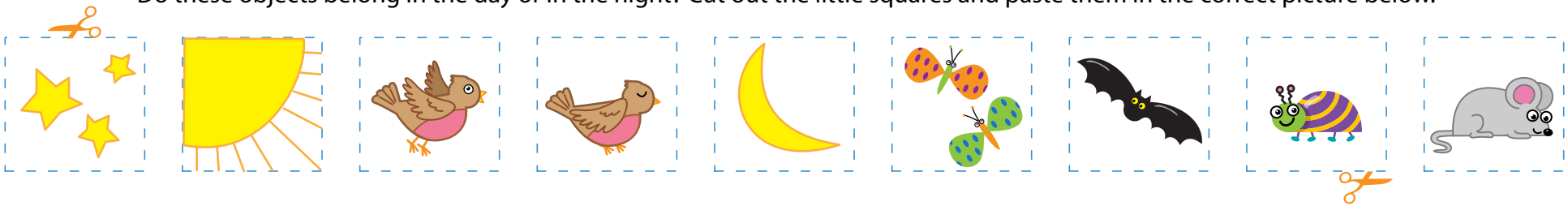

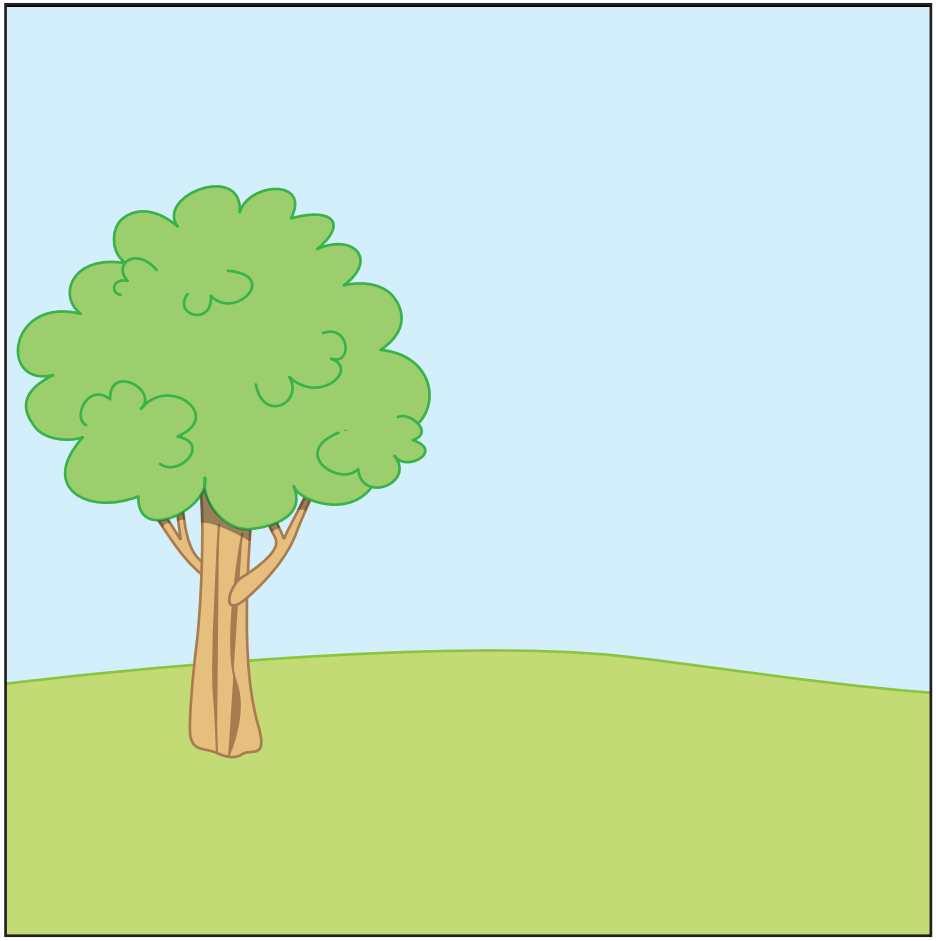

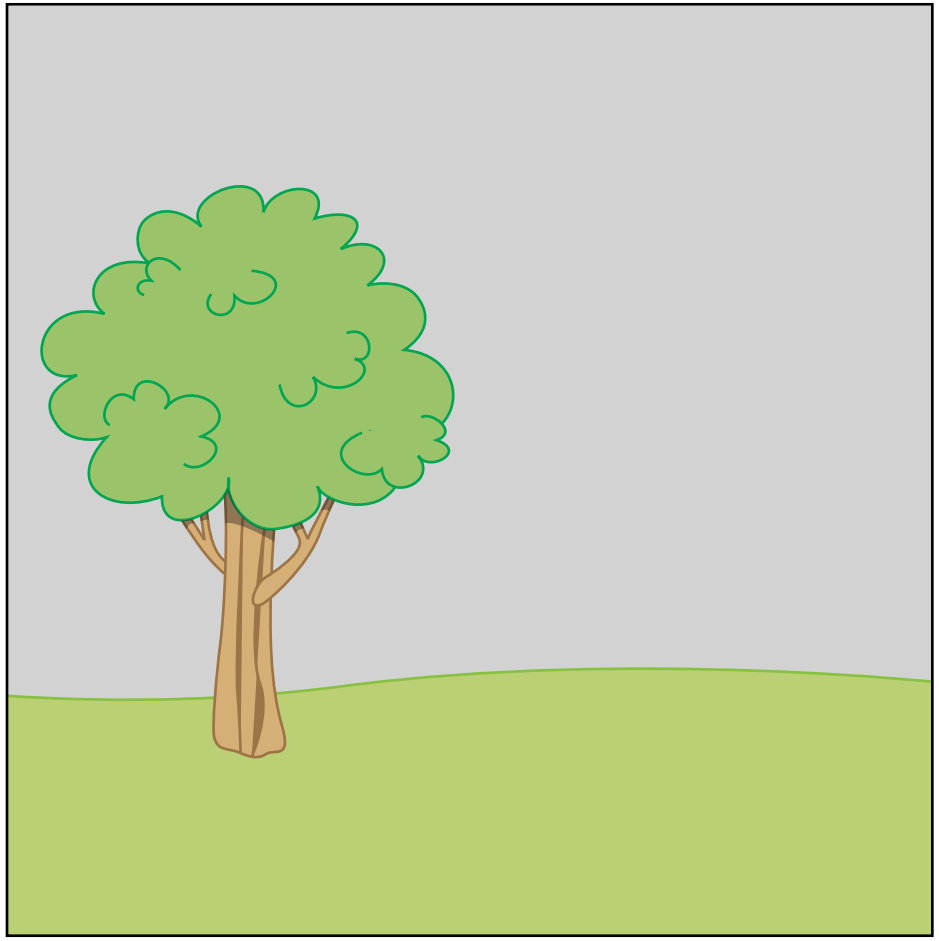

Do these objects belong in the day or in the night? Cut out the little squares and paste them in the correct picture below.

Copyright 2010-2011 Education.com

Created by : education.com
www.education.com/worksheets

Math
Counting

Birdy Birds

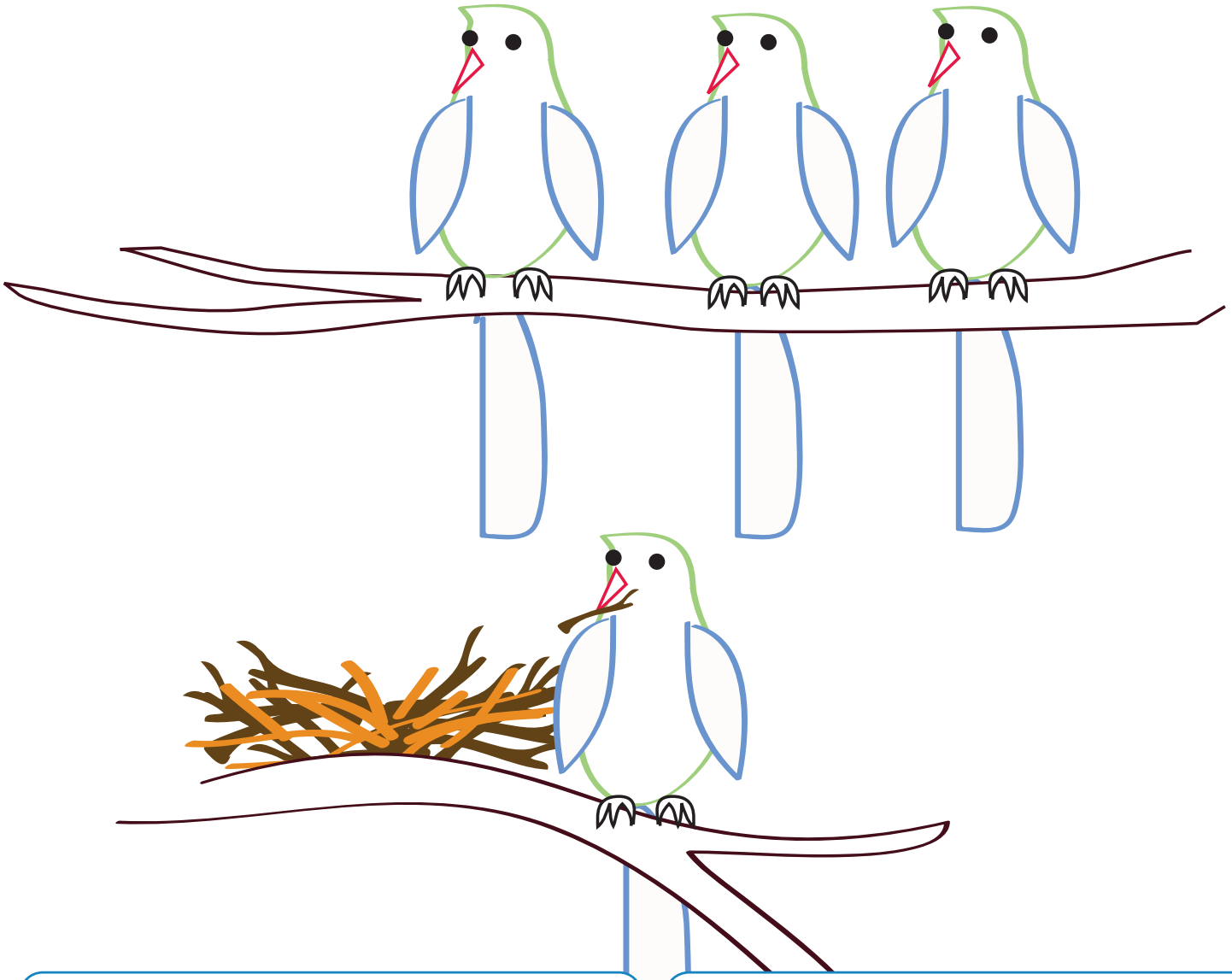

Color the birds and fill in the blanks with the correct numbers.

1 bird

1 bird has _____ beak.
1 bird has _____ wings.
1 bird has _____ legs.

4 birds

4 birds have _____ beaks.
4 birds have _____ wings.
4 birds have _____ legs.

education.com Copyright © 2010-2011 by Education.com

How Many Are There?

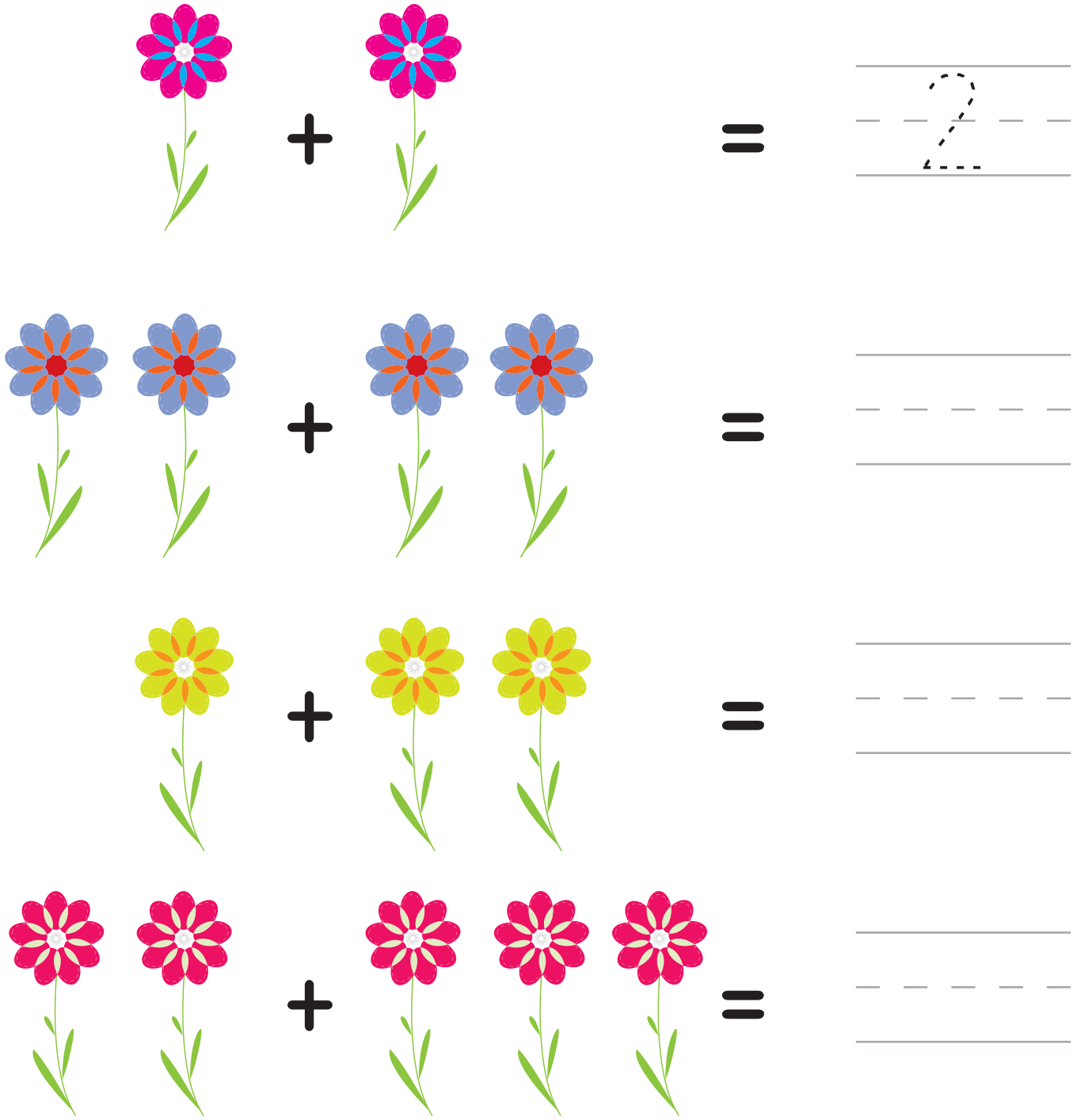

Add together the pretty flowers
and write down how many there are!

education.com Copyright © 2010-2011 by Education.com

How Many Are There?

Add together the trees
and write down how many there are!

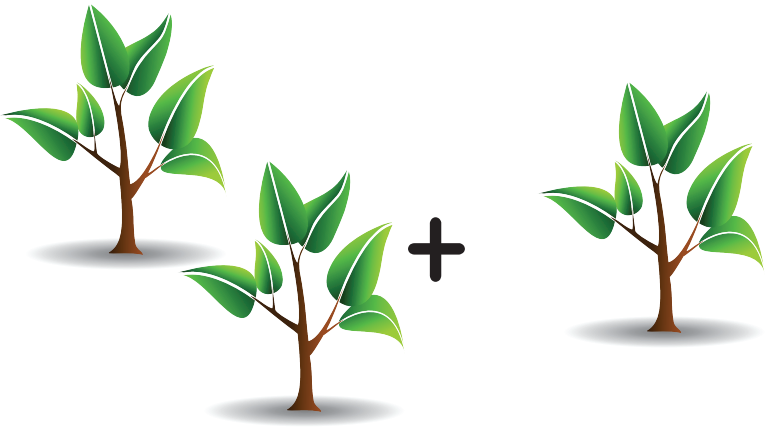

+ = 3

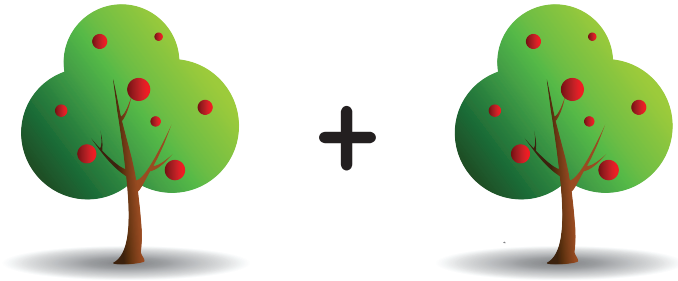

+ =

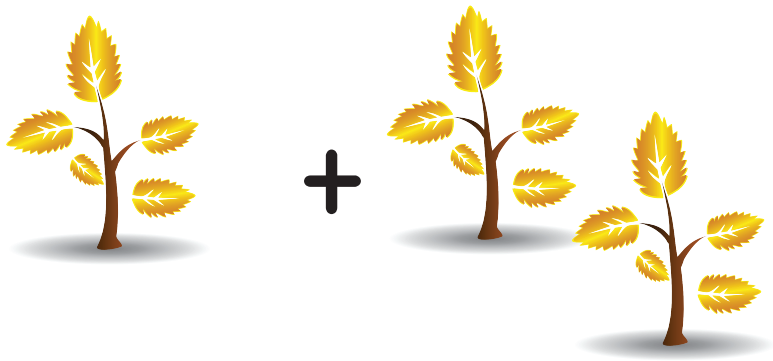

+ =

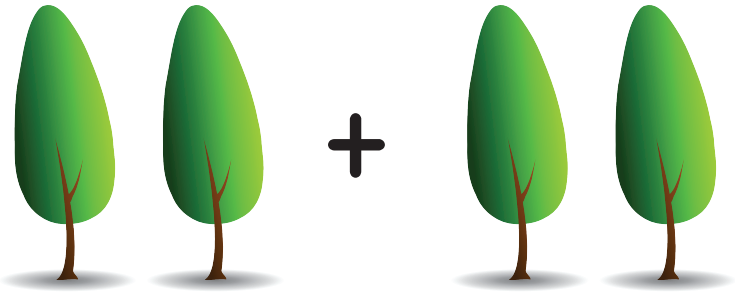

+ =

education.com Copyright © 2010-2011 by Education.com

ADD THE NUMBERS

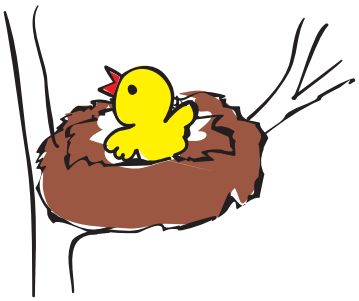

LITTLE BIRDY NEEDS HELP FINDING THE RIGHT EGG.
ADD THE NUMBERS IN EACH BOX AND COLOR THE EGG WITH THE CORRECT ANSWER.
CAN YOU HELP BIRDY FIND THE EGGS WITH THE CORRECT ANSWERS ?

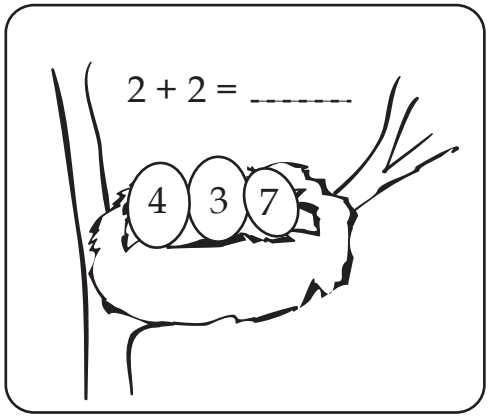

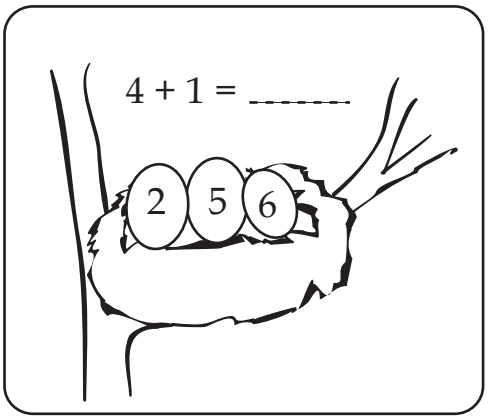

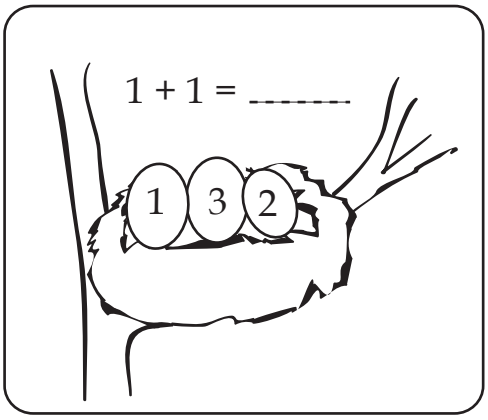

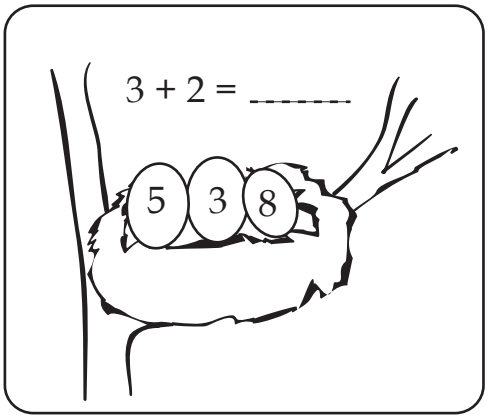

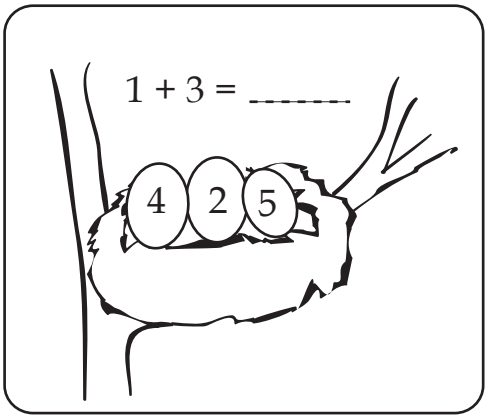

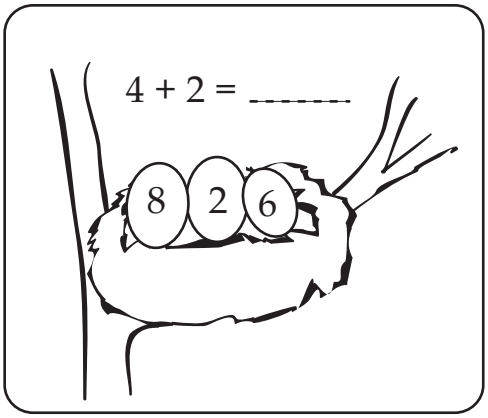

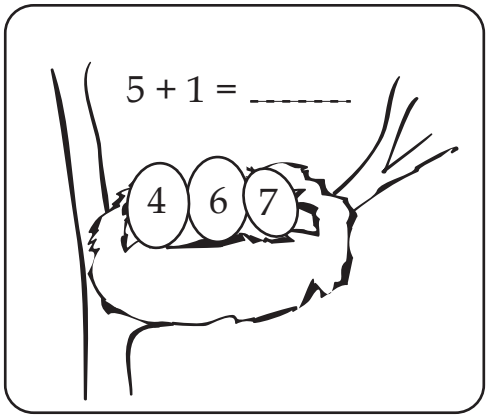

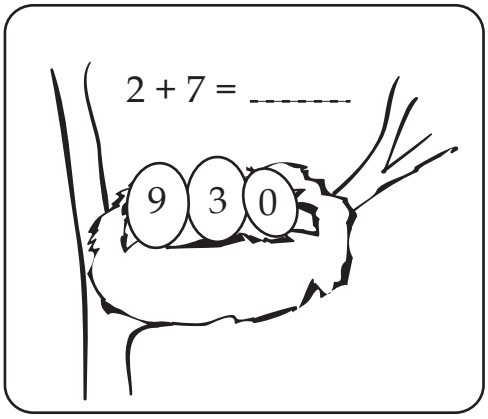

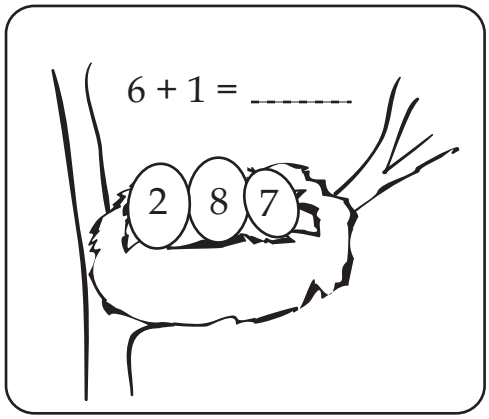

Copyright 2010-2011 Education.com

created by: education.com
www.education.com/worksheets

Preschool MATH Subtraction

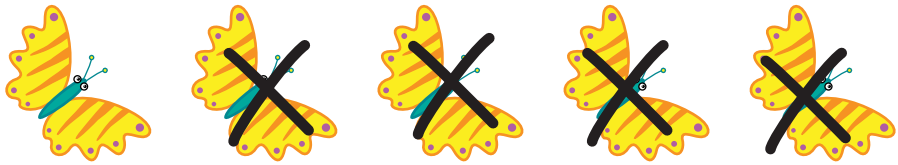

Count the butterflies, then cross out the number of butterflies you need to subtract. How many do you have left?

Then color in the art at the bottom of the page!

5 - 4 = 1

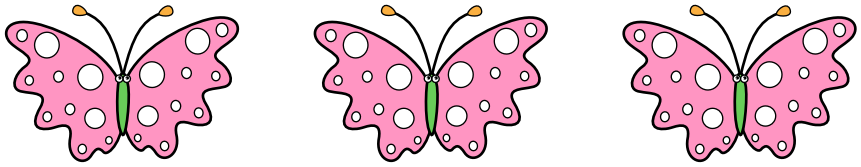

3 - 1 = ____

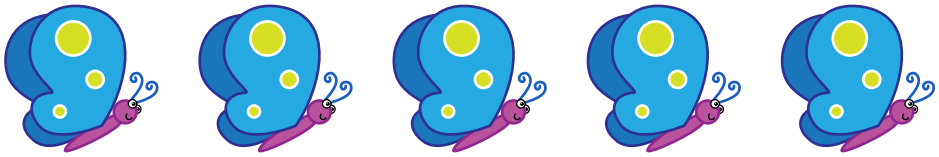

5 - 4 = ____

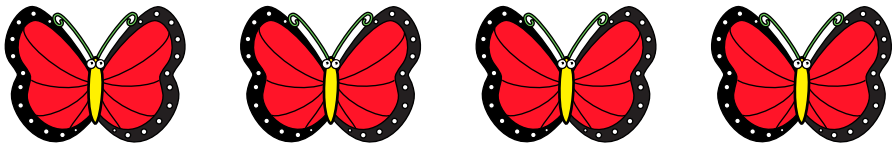

4 - 1 = ____

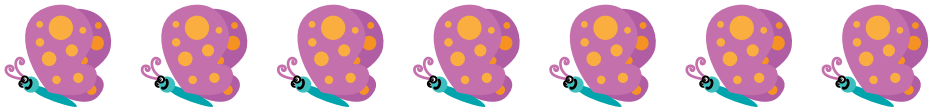

7 - 3 = ____

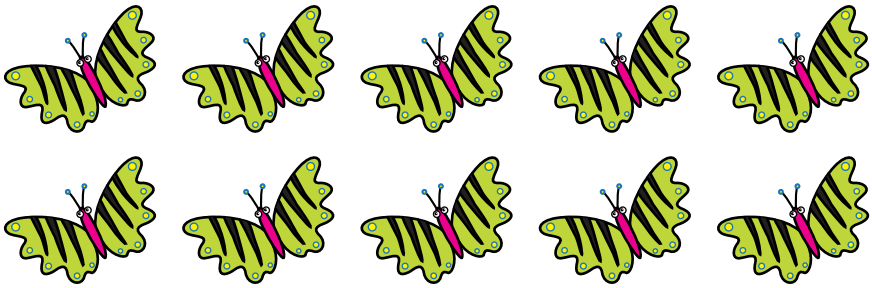

10 - 6 = ____

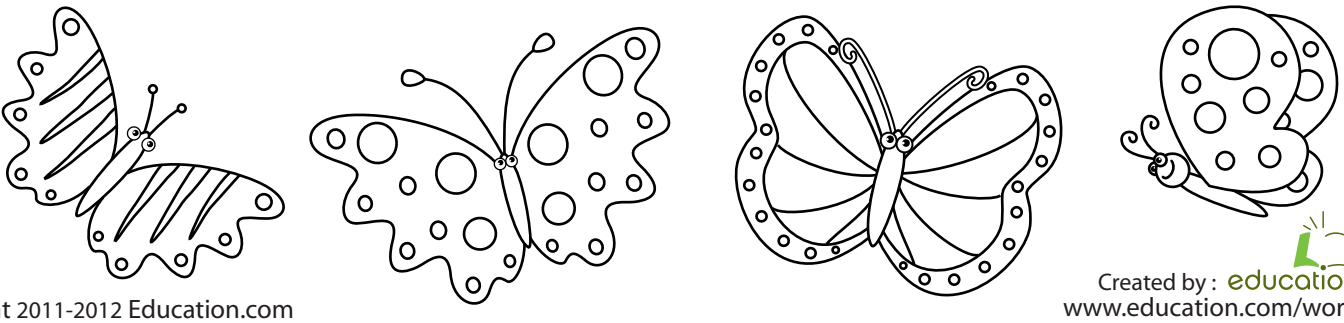

Copyright 2011-2012 Education.com

Created by : education.com
www.education.com/worksheets

Great job!

_____

is an Education.com math superstar

education.com