Fair Shares

1st GRADE

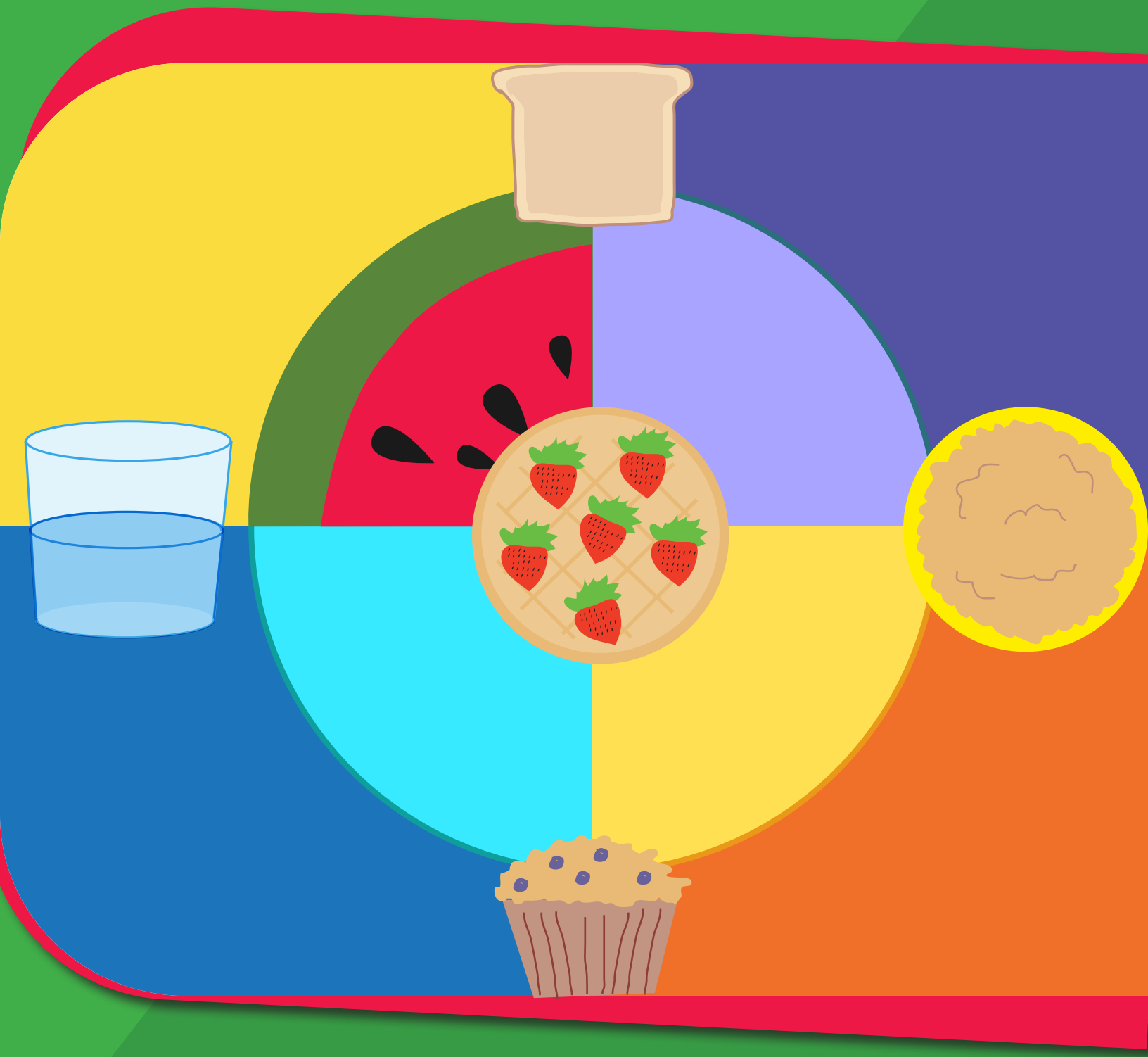

education.com

Table of Contents

Fair Shares

Symmetry #1
Symmetry #2
Blank Pie Chart: Halves
Half Breakfast
Fraction Frenzy 1/2
Blank Pie Chart: Quarters
Fraction Frenzy: 1/4
Find 1/4
1/4 Gardening
Halves and Fourths
Fraction Coloring
Pizza Fractions
Fraction Action: 3/4
Coloring Plants
Coloring Sweets
Coloring Fractions

Certificate of Completion

Want more workbooks? Join Education.com Plus to save time and money.
http://www.education.com/education-plus/

Copyright © 2012 Education.com. All Rights Reserved

SYMMETRY

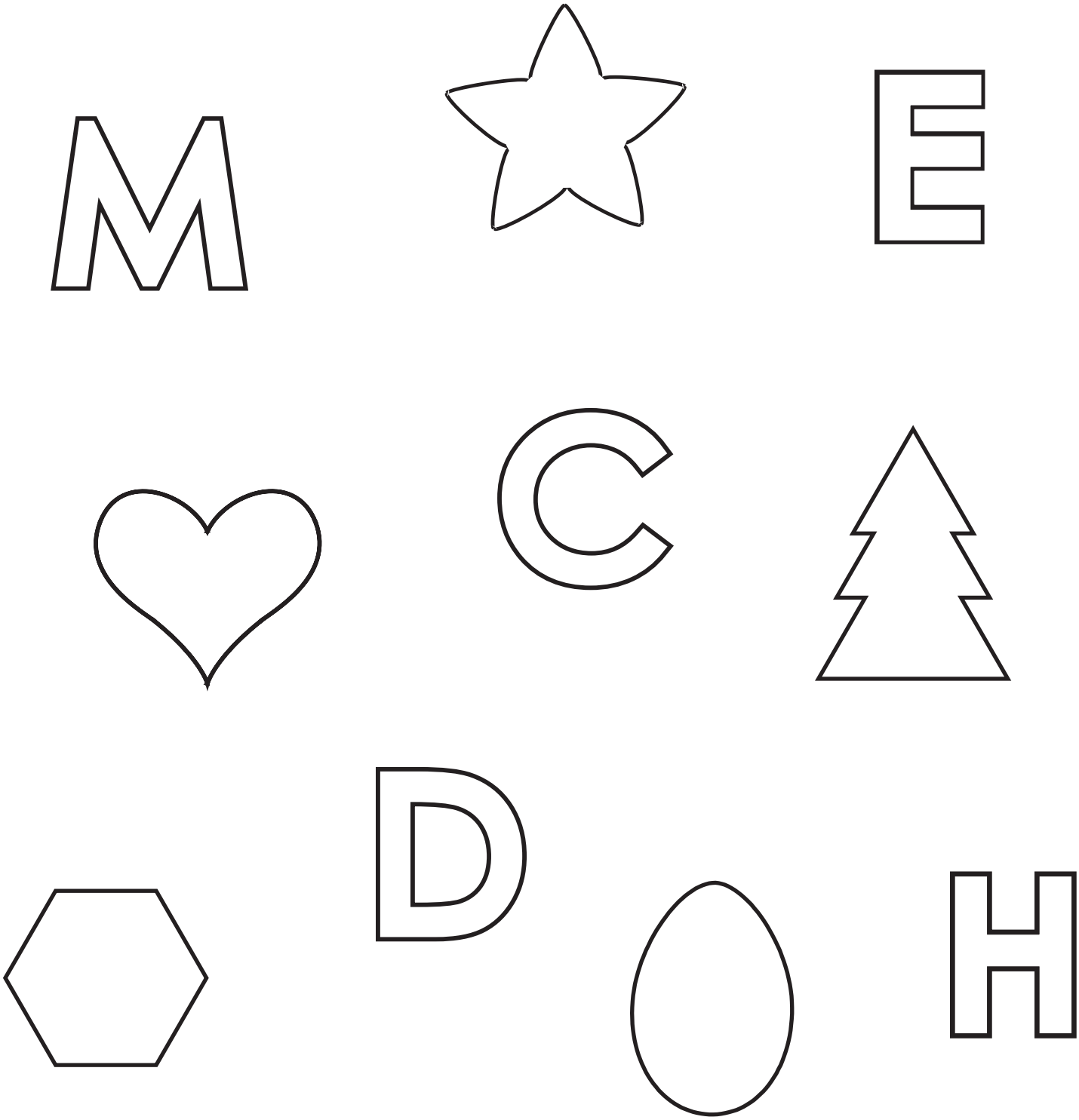

Draw a line of symmetry on each shape.

Created by : education.com
www.education.com/worksheets

Copyright 2008-2009 Education.com

SYMMETRY

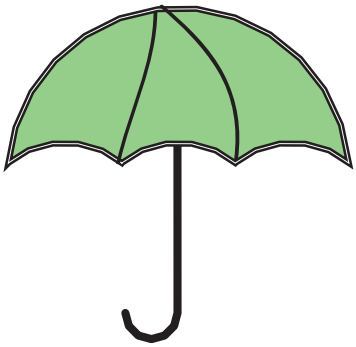

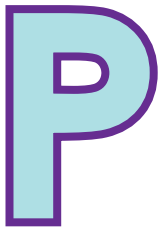

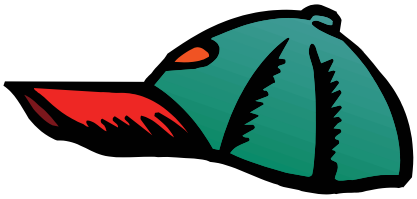

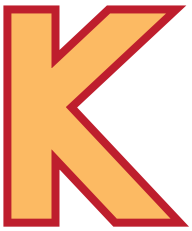

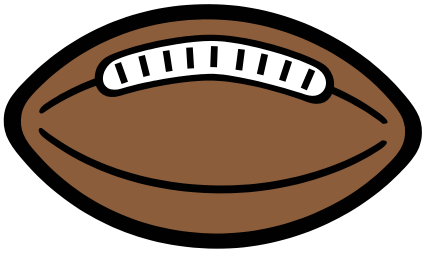

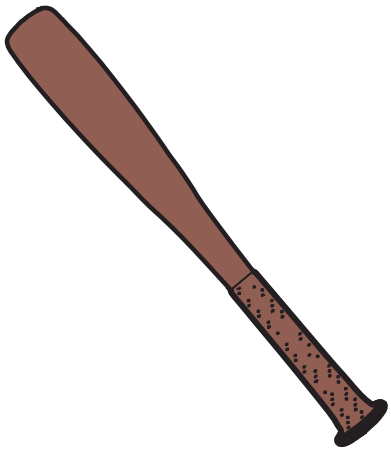

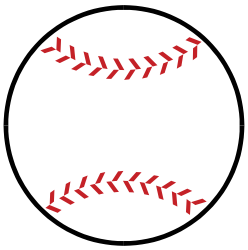

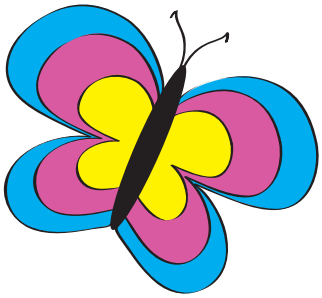

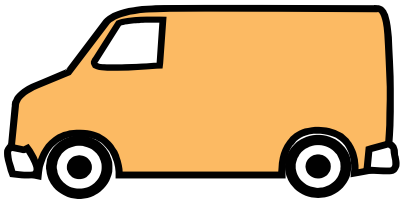

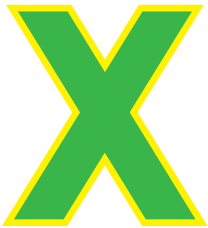

Circle the objects that are not symmetrical.

Copyright 2008-2009 Education.com

Created by : education.com
www.education.com/worksheets

Blank Pie Chart: Halves

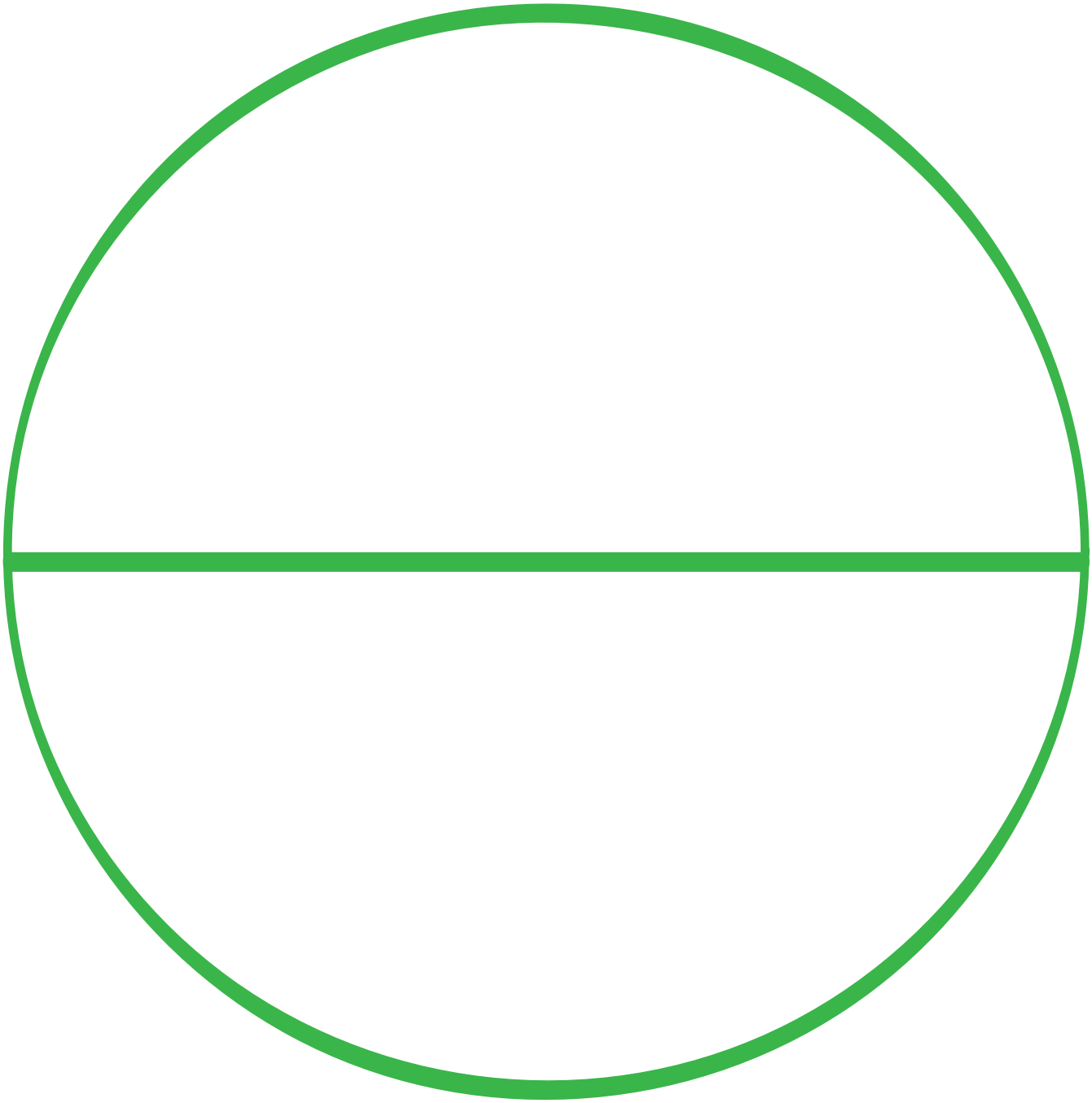

education.com Copyright © 2011-2012 by Education.com

$\frac{1}{2}$ Breakfast

What's for breakfast? Learn about halves during breakfast!

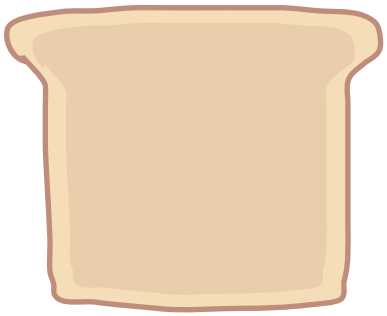

Draw a line to cut this toast in half.

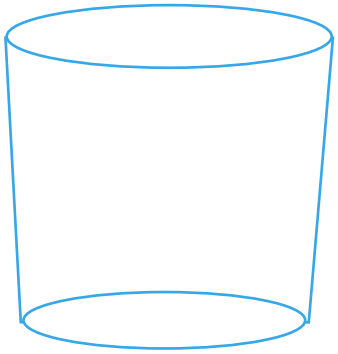

Color in half of a glass of orange juice.

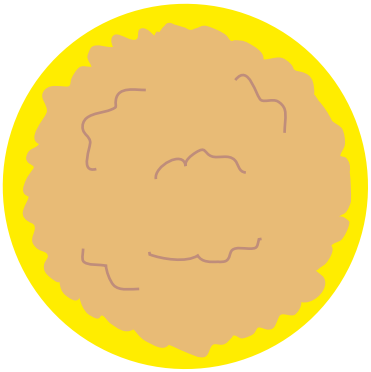

Draw blueberries on half of the bowl of oatmeal.

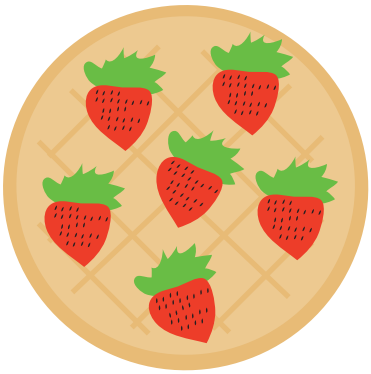

Draw a yellow yolk on half of the serving of fried eggs.

Circle half of the strawberries on the waffle.

Draw cereal in half of the empty cereal bowl.

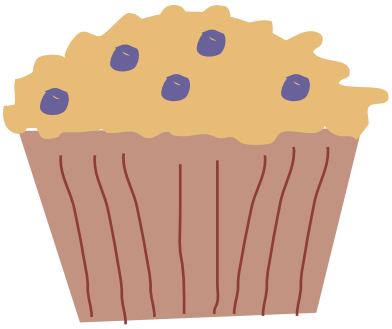

Draw a line to cut this muffin in half.

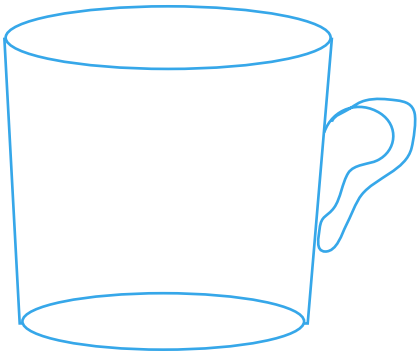

Color in half of a mug of coffee

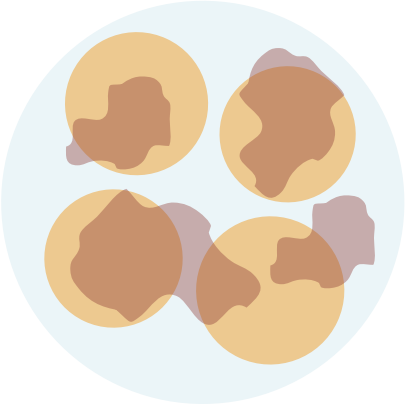

Draw butter pats on half of the pancakes.

education.com Copyright © 2012-2013 Education.com

More worksheets at www.education.com/worksheets

Fraction Frenzy $\frac{1}{2}$

One half of a whole is one part of 2 equal parts.
Circle the pie that is divided in half.

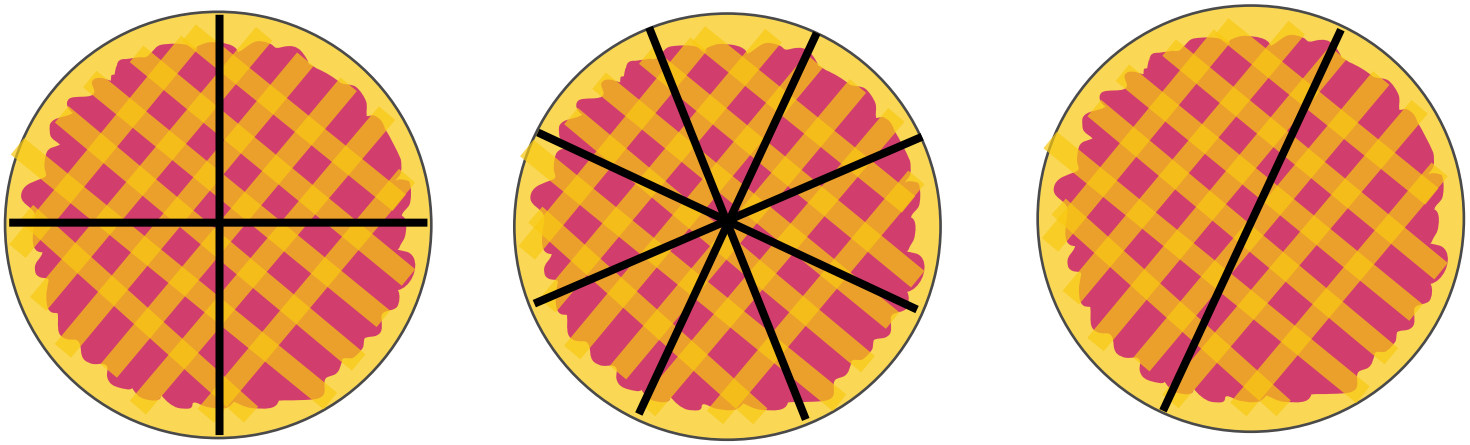

Color in one half of each shape.

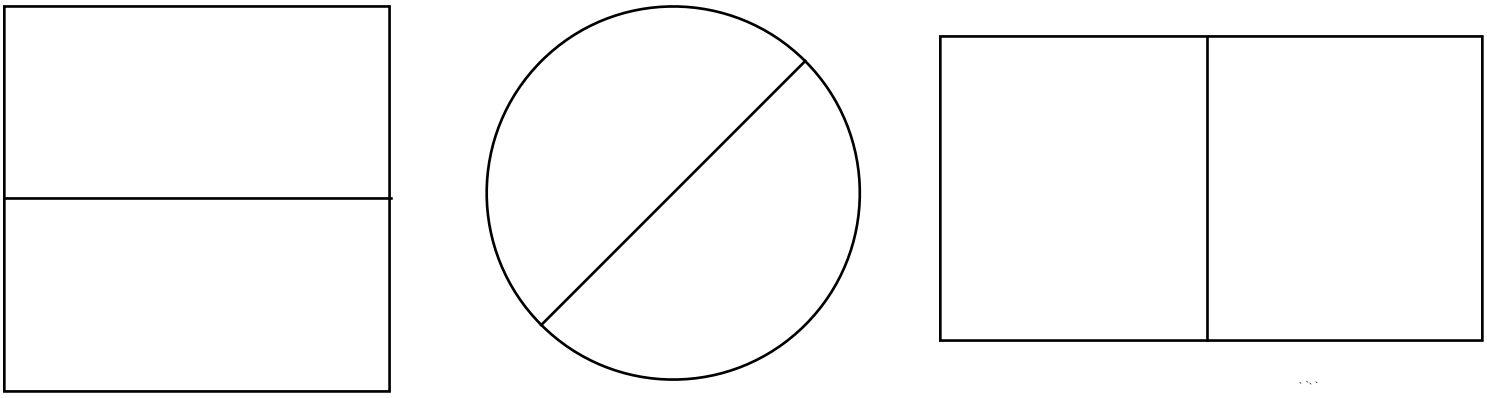

Divide these shapes into halves.

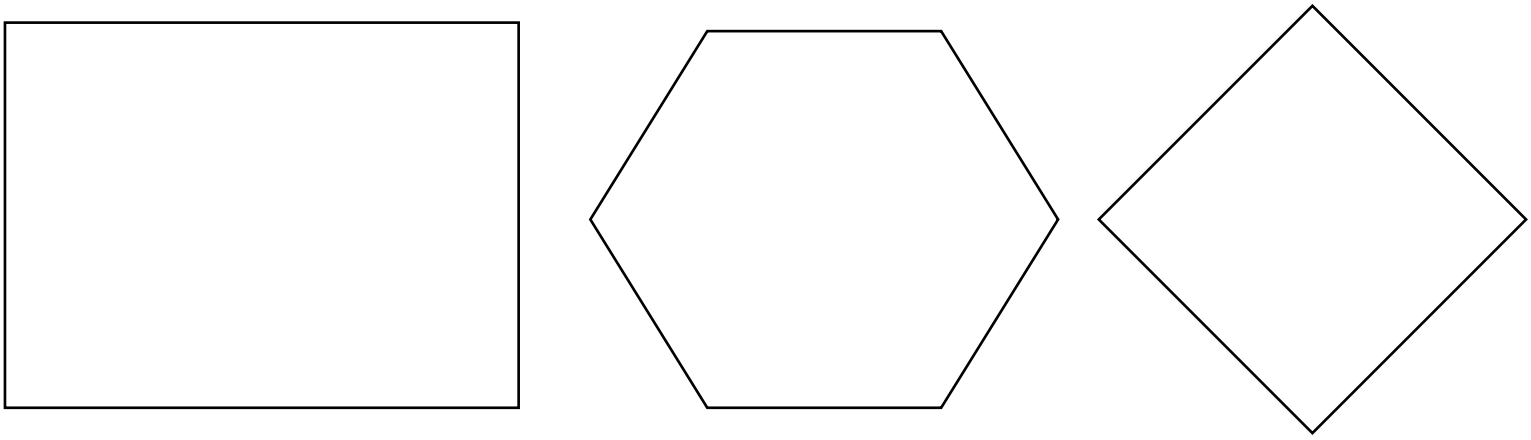

education.com Copyright © 2012-2013 Education.com

Blank Pie Chart: Quarters

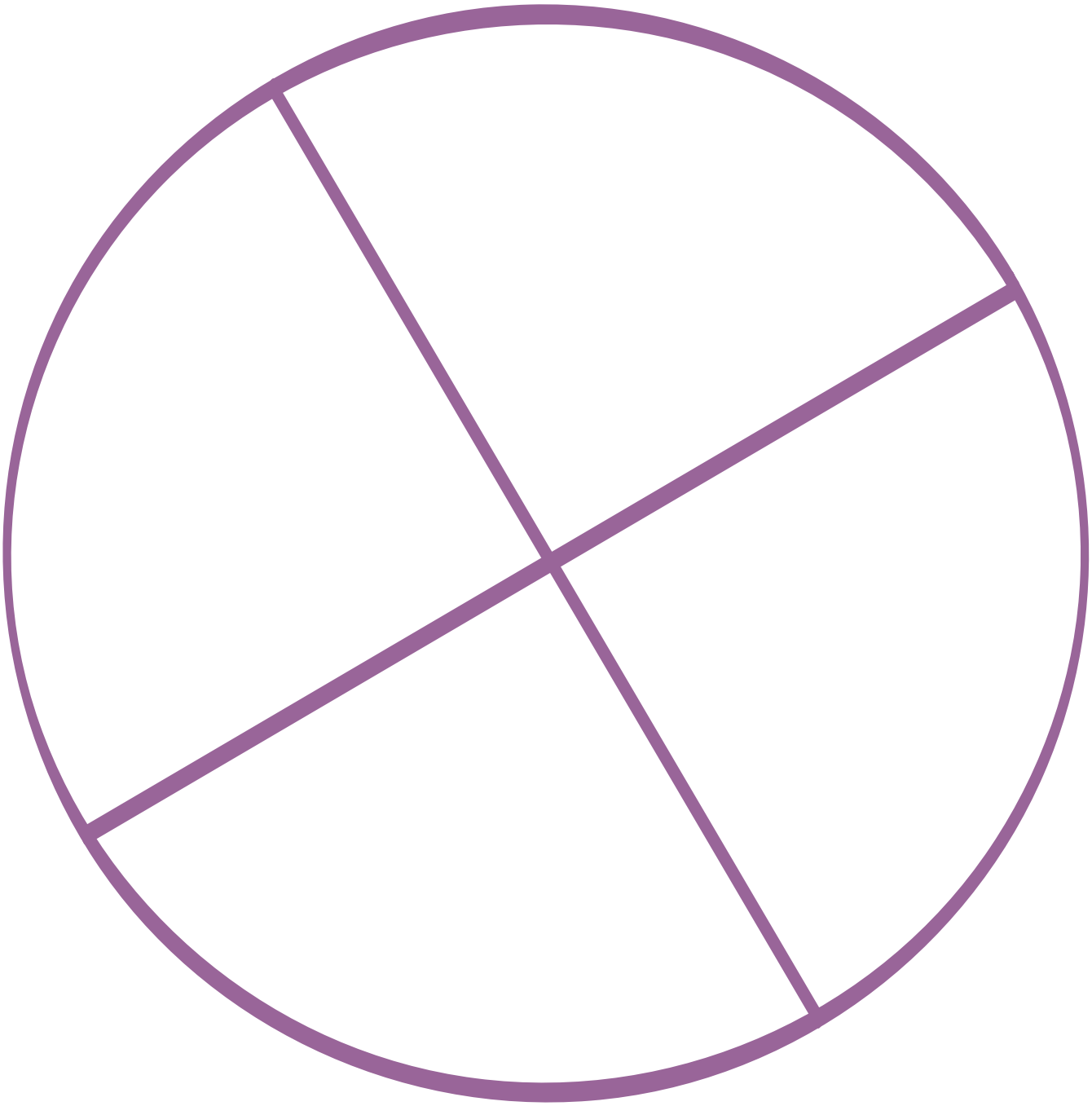

education.com Copyright © 2011-2012 by Education.com

Fraction Frenzy $\frac{1}{4}$

One fourth of a whole is one part of 4 equal parts.
Circle the pizza that is divided into fourths.

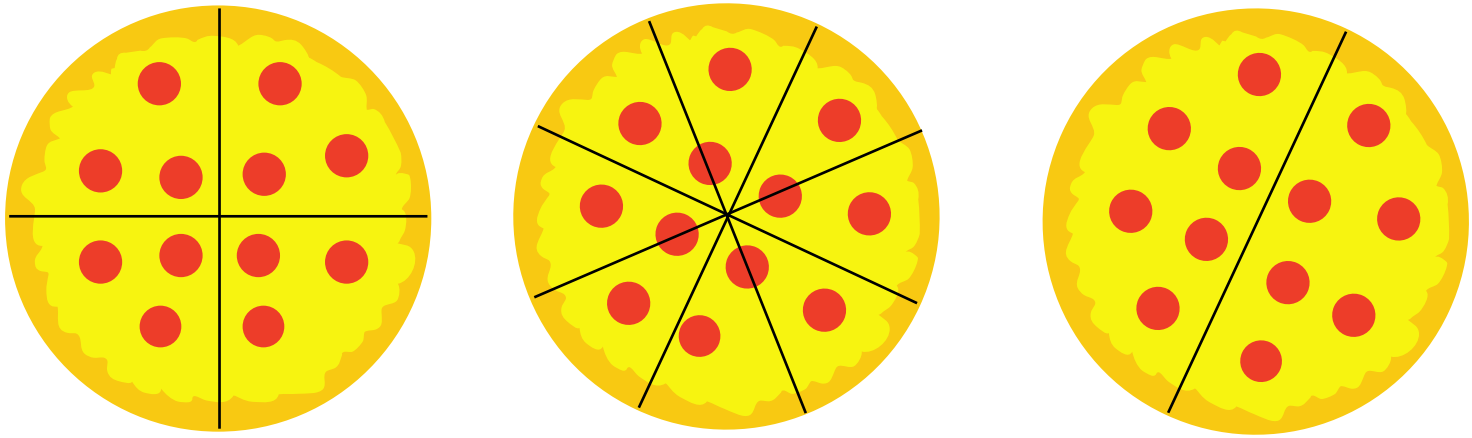

Color in one fourth of each shape.

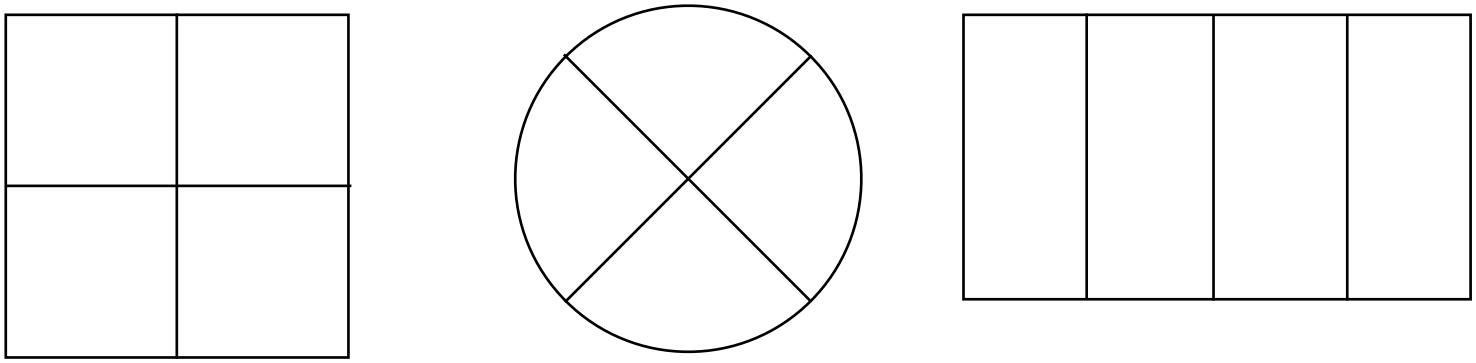

Divide these shapes into fourths.

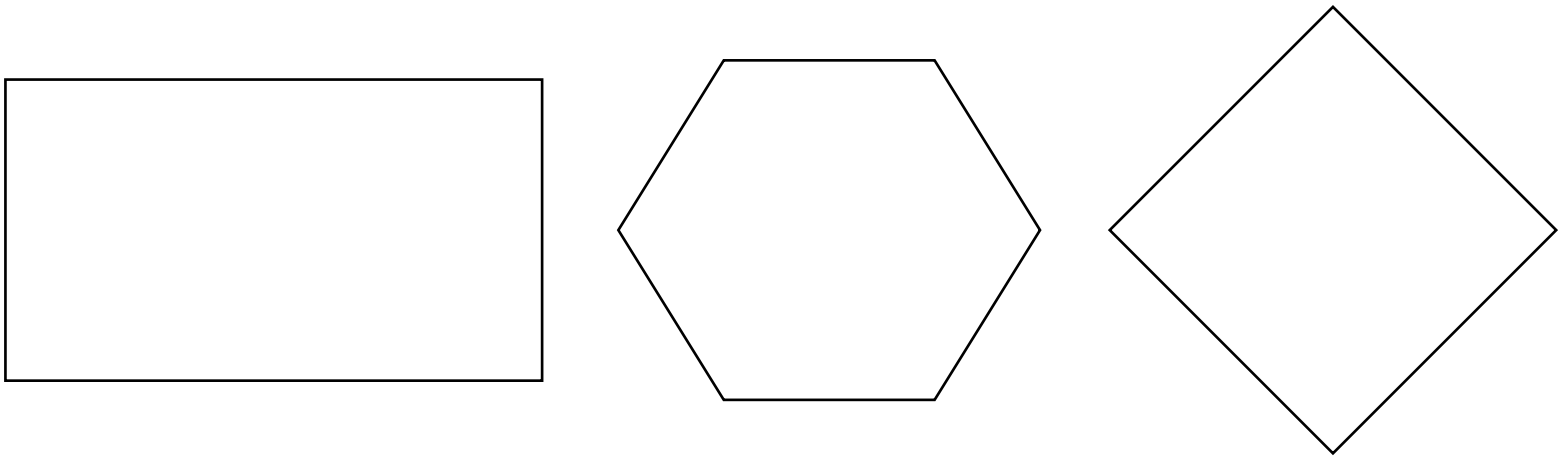

education.com Copyright © 2012-2013 Education.com

More worksheets at www.education.com/worksheets

Find $\frac{1}{4}$

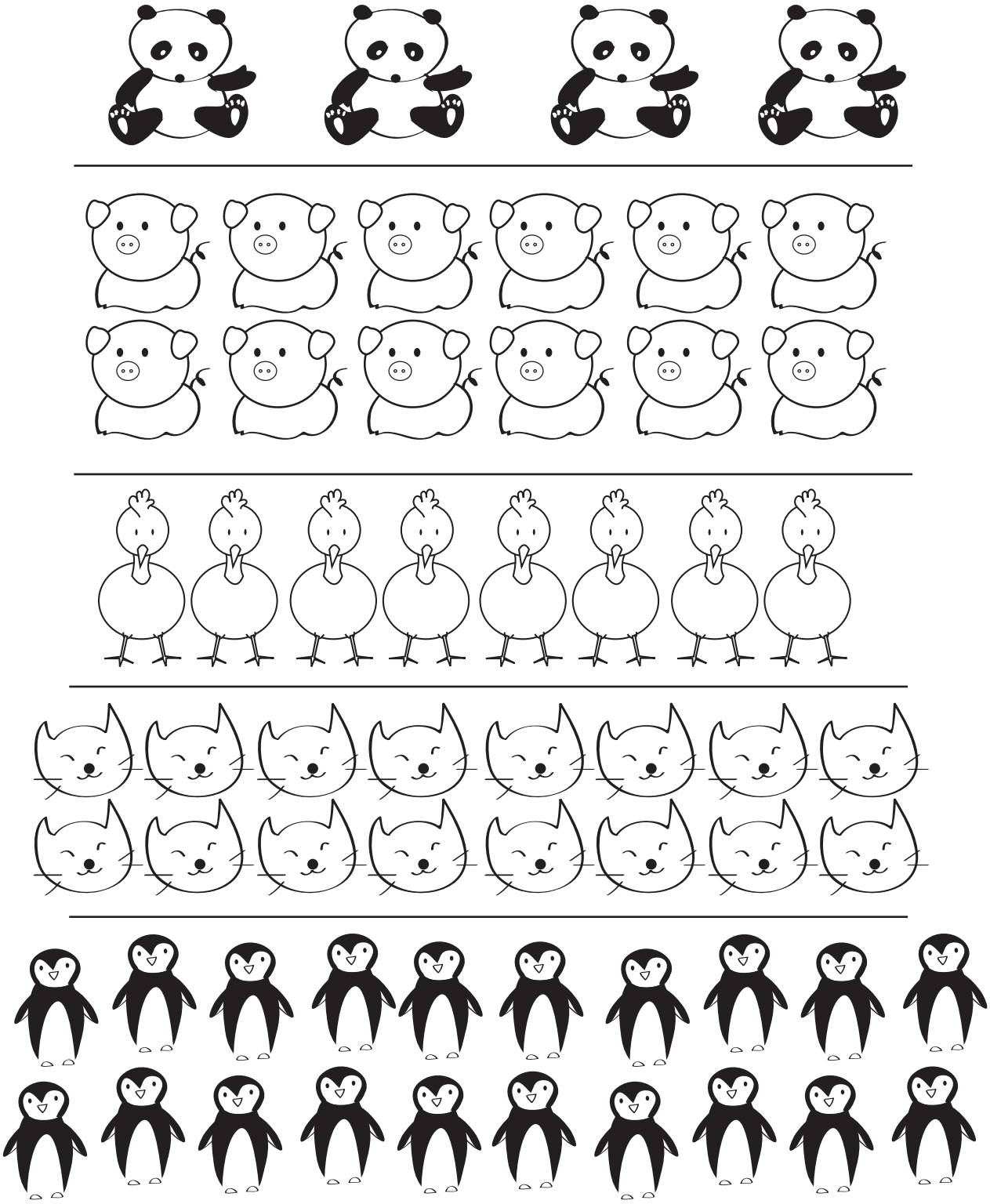

Circle $\frac{1}{4}$ of each group.

education.com Copyright © 2009-2010 by Education.com

$\frac{1}{4}$ Gardening

A farmer needs help figuring out her garden.

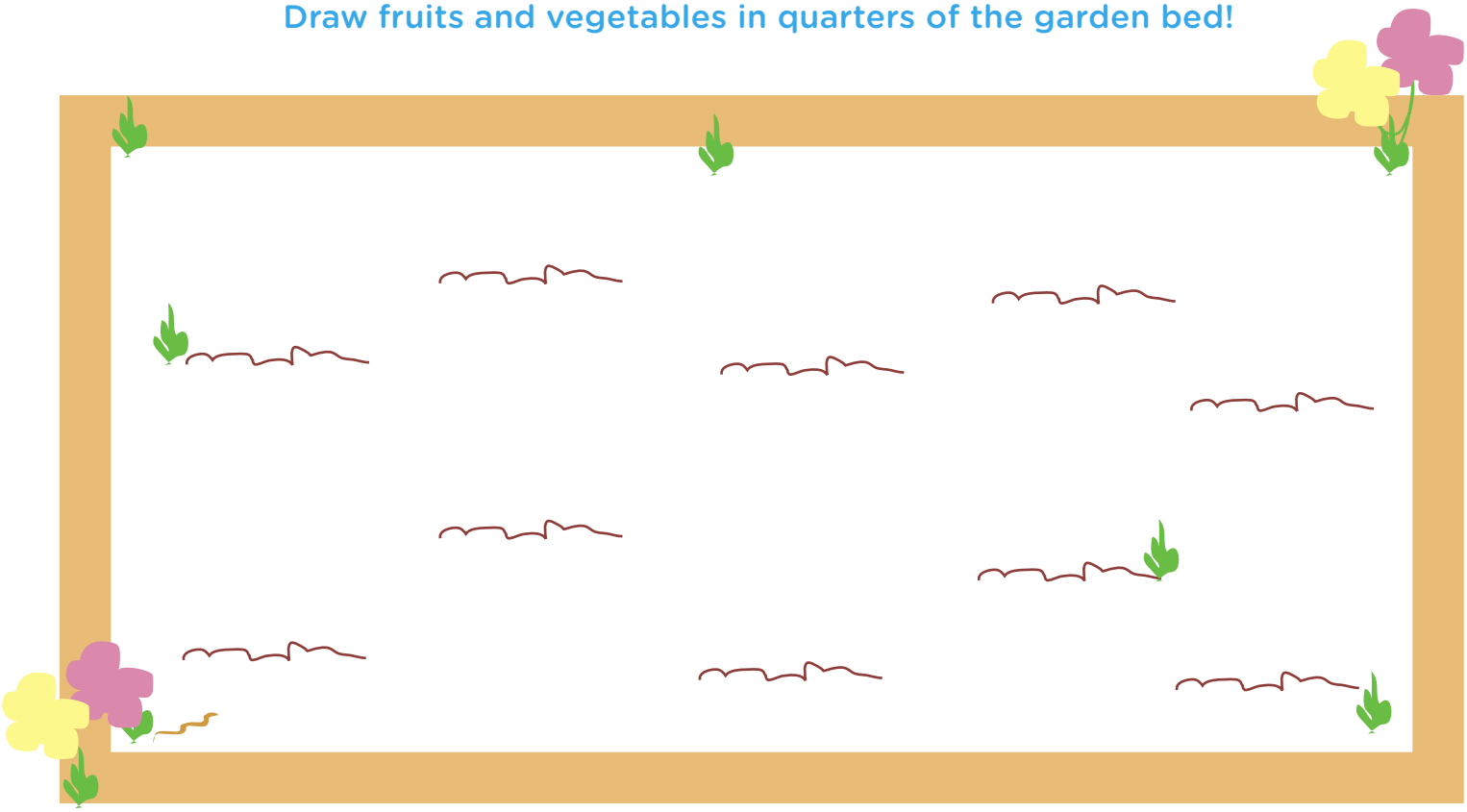

Draw fruits and vegetables in quarters of the garden bed!

Draw STRAWBERRIES on 1/4 of the garden.
Draw BEANS on 1/4 of the garden.
Draw LETTUCE on 1/4 of the garden.
Draw CORN on 1/4 of the garden.

Draw worms coming out of 1/4 of the apples from the farm!

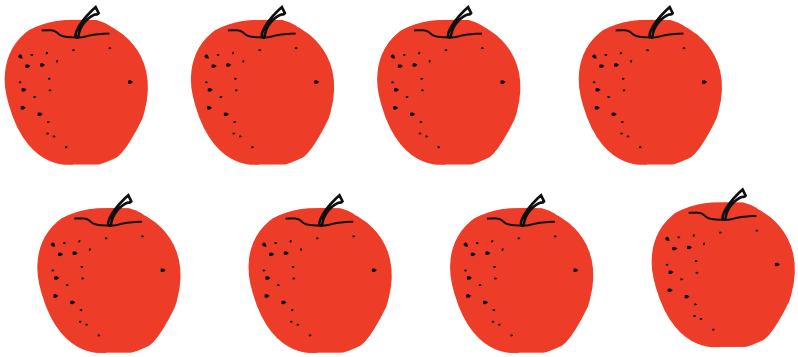

Color 1/4 of the grapes from the farmer's grapevine!

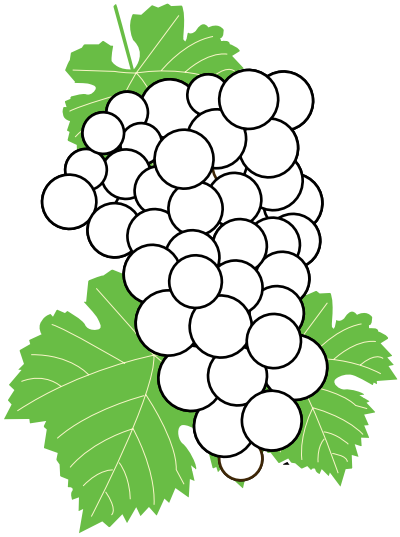

education.com Copyright © 2012-2013 Education.com

Halves and Fourths

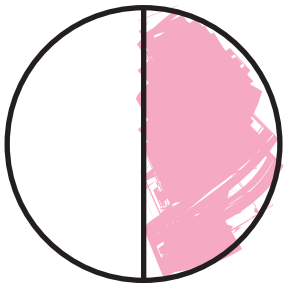

$\frac{1}{2}$ $\frac{\text{1 part is shaded}}{\text{2 parts in total}}$

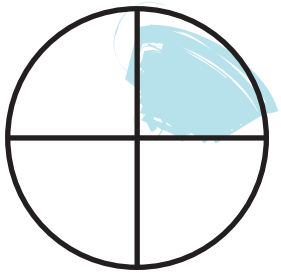

$\frac{1}{4}$ $\frac{\text{1 part is shaded}}{\text{4 parts in total}}$

Answer each question below with $\frac{1}{2}$ or $\frac{1}{4}$.

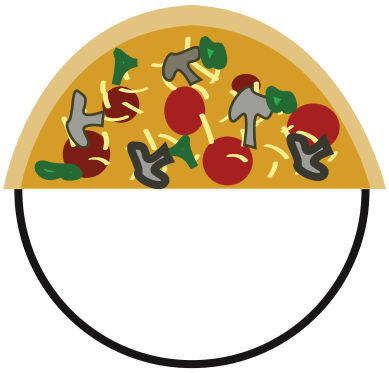

How much of the pizza is left?

_____

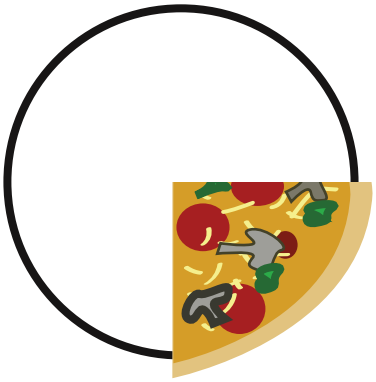

How much of the pizza is left?

_____

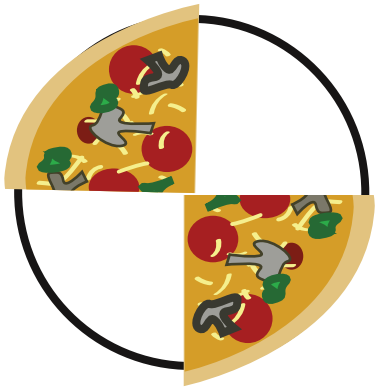

How much of the pizza is left?

_____

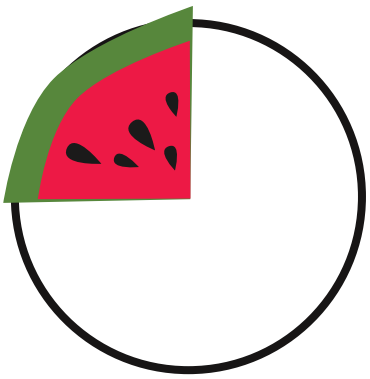

How much of the watermelon is left?

_____

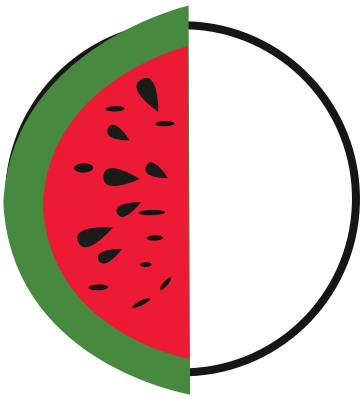

How much of the watermelon is left?

_____

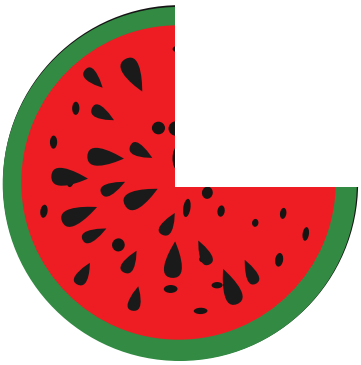

How much of the watermelon is eaten?

_____

education.com Copyright 2012-2013 by Education.com

Fraction Coloring!

Color $\frac{1}{2}$ blue.

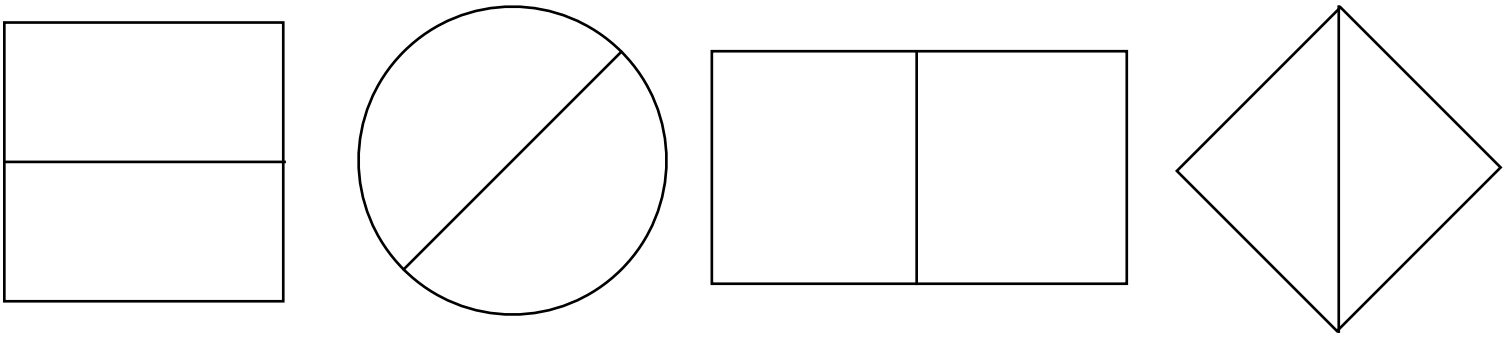

Color $\frac{1}{3}$ red.

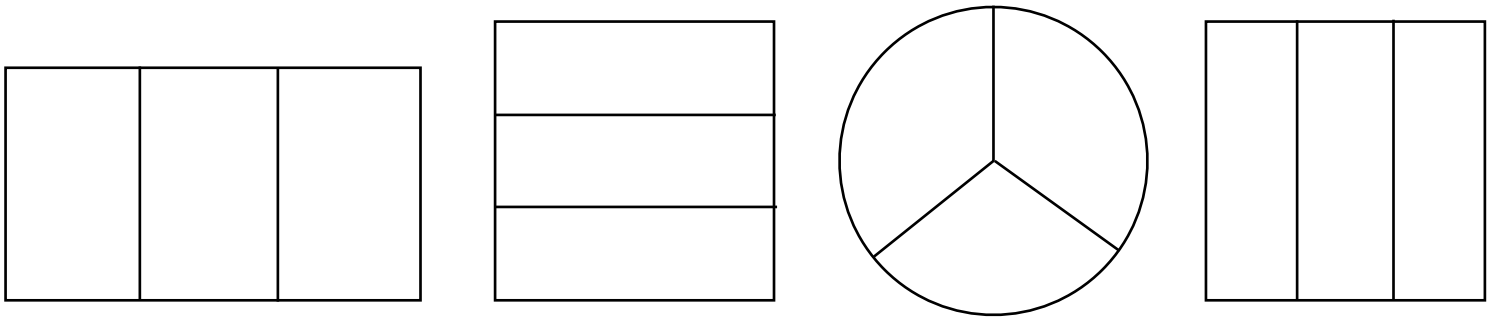

Color $\frac{1}{4}$ green.

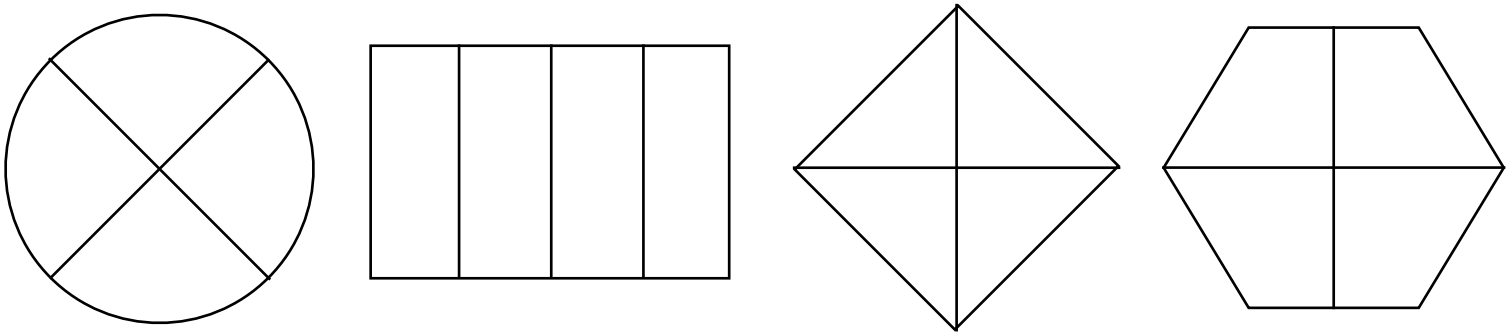

education.com Copyright © 2012-2013 Education.com

More worksheets at www.education.com/worksheets

PIZZA FRACTIONS #1

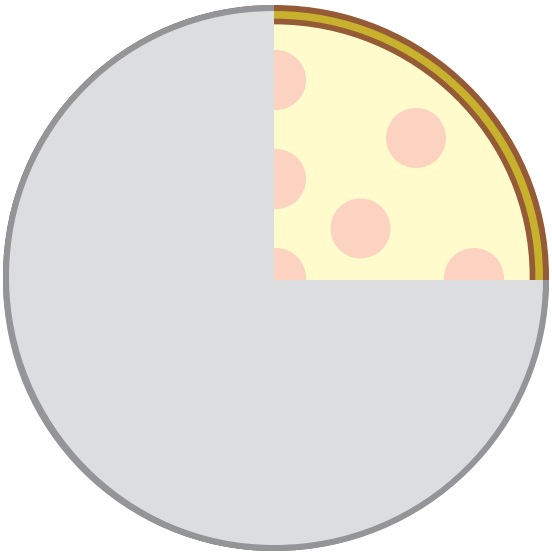

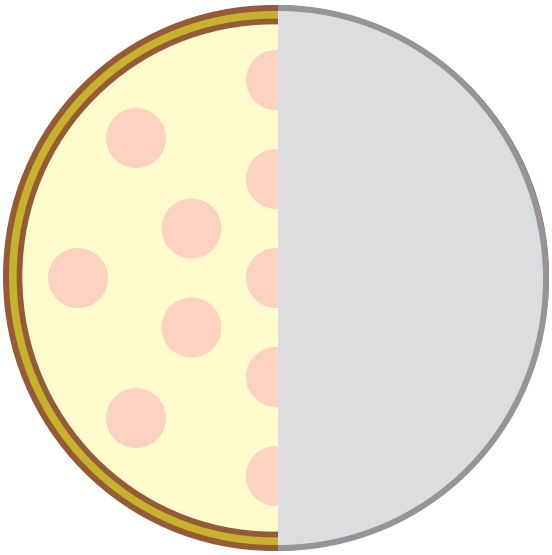

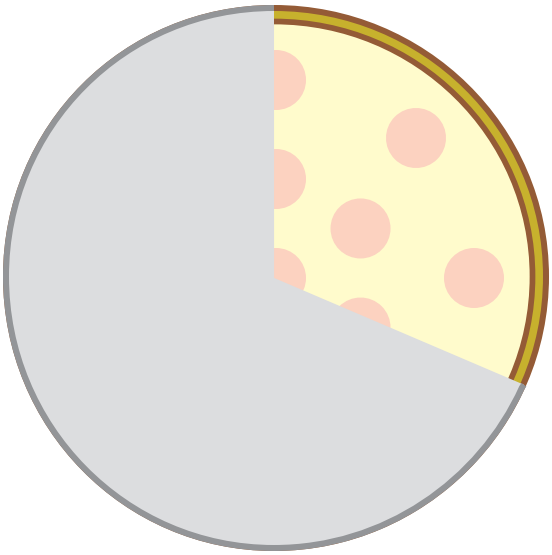

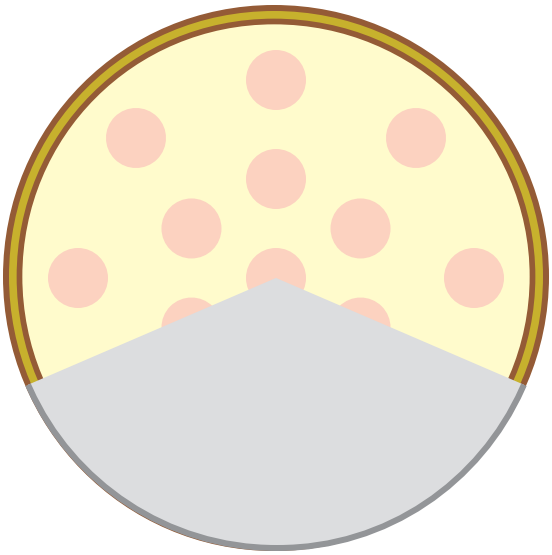

Each pizza shows a fraction. Write the fraction below each pizza.

Copyright 2011-2012 Education.com

Created by : education.com
www.education.com/worksheets

FRACTION ACTION!

Circle the shapes below that show **3/4**.

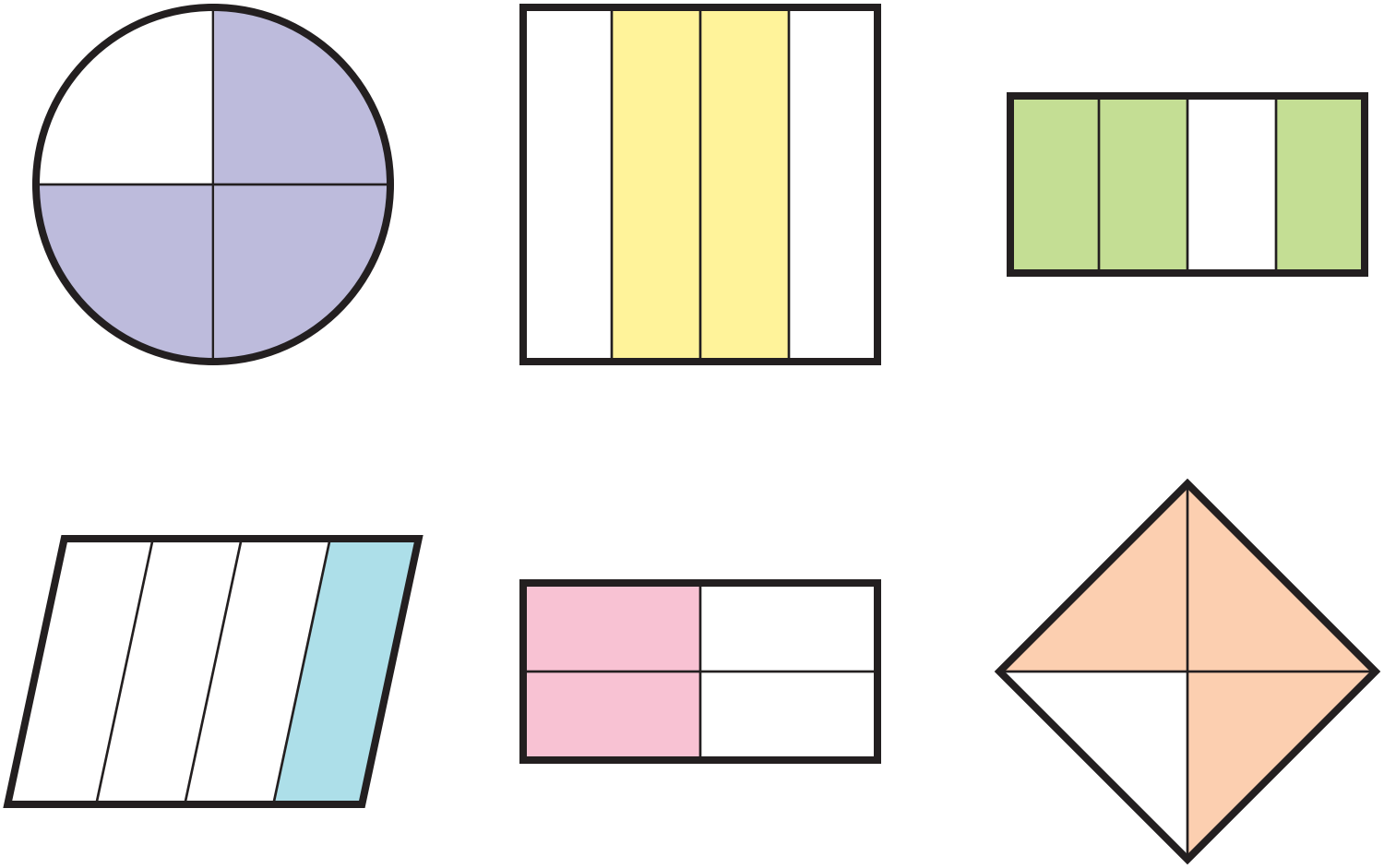

Color three parts of each shape below to make **3/4**.

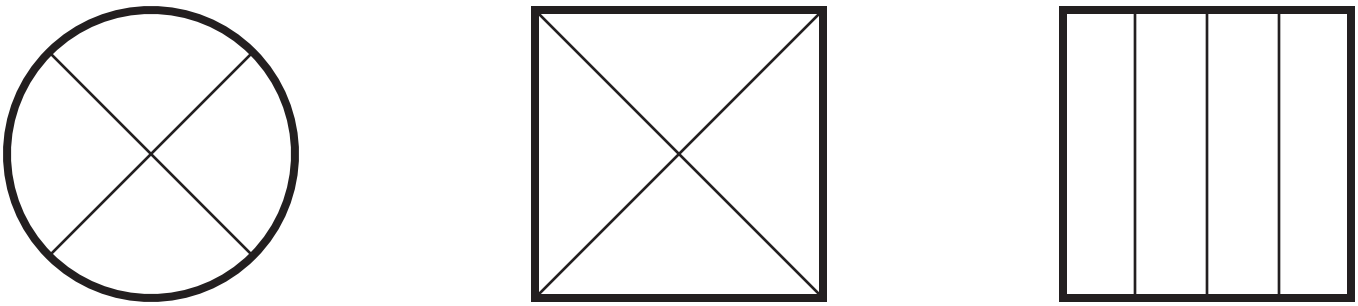

education.com Copyright © 2011-2012 by Education.com

1st Grade

Math

Fractions

Coloring Plants

Color the plants to match the fractions.

$\frac{1}{3}$

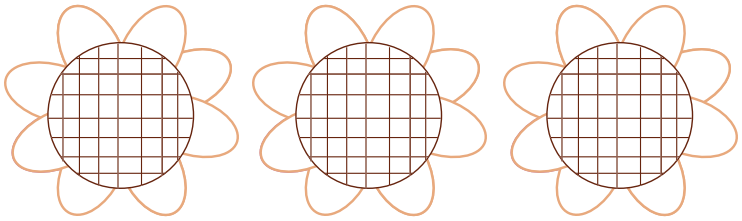

$\frac{2}{5}$

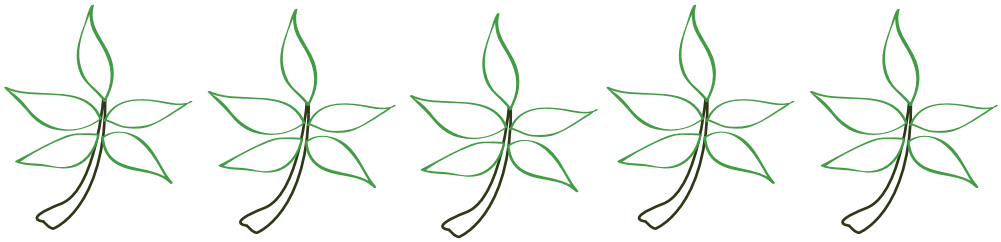

$\frac{3}{6}$

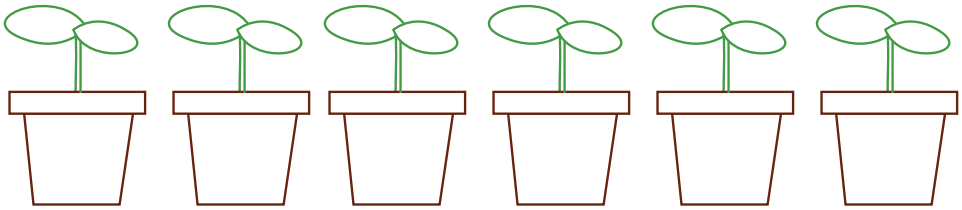

$\frac{4}{7}$

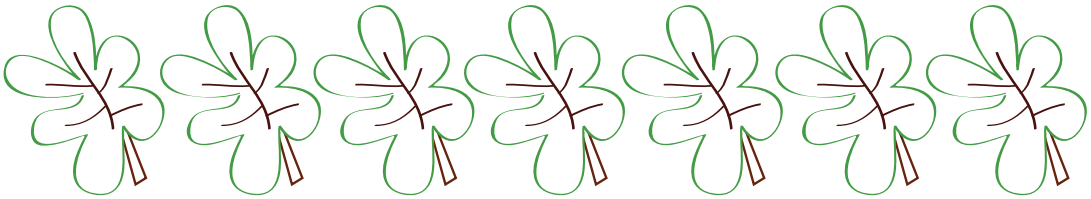

$\frac{6}{9}$

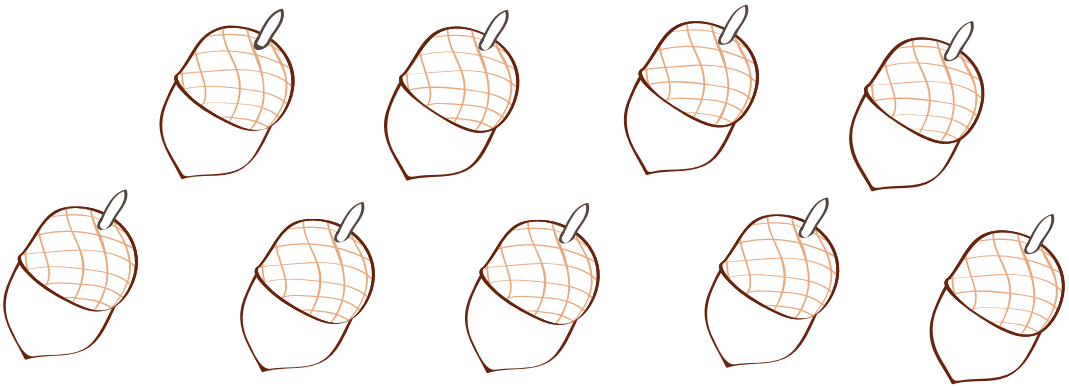

education.com Copyright © 2010-2011 by Education.com

1st Grade

Math

Fractions

Coloring Sweets!

Color the sweets to match the fractions.

$\frac{1}{2}$

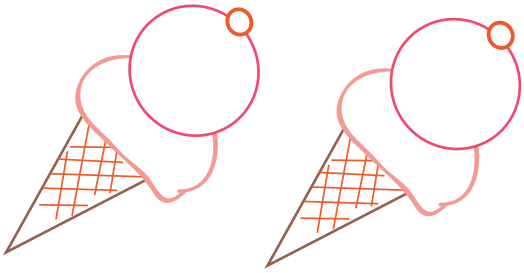

$\frac{2}{3}$

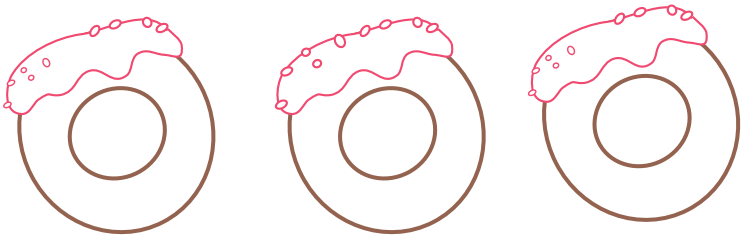

$\frac{3}{4}$

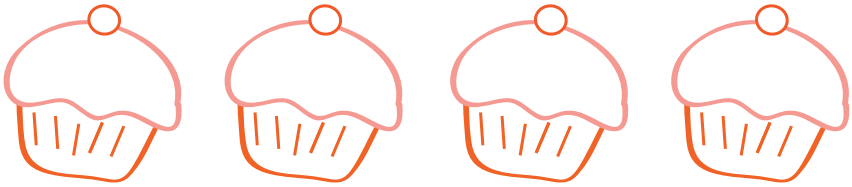

$\frac{3}{5}$

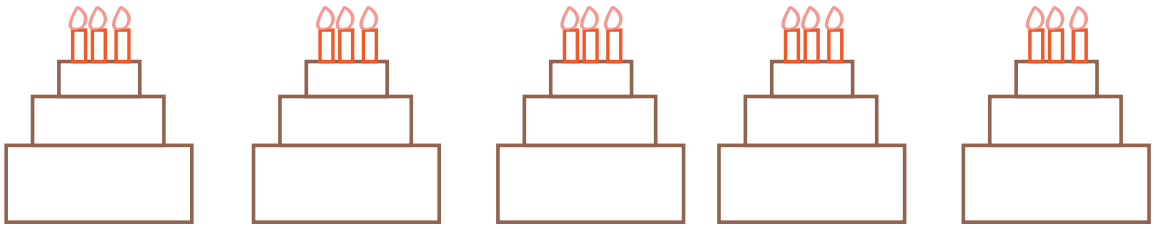

$\frac{4}{6}$

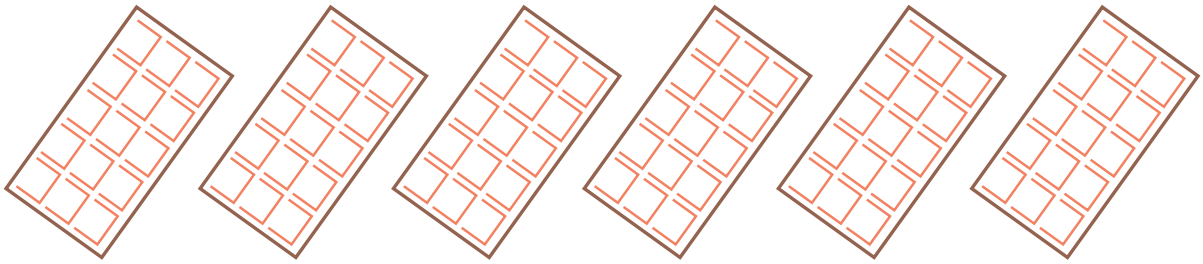

education.com Copyright © 2010-2011 by Education.com

Coloring Fractions

Color in the fraction of each shape written below it.

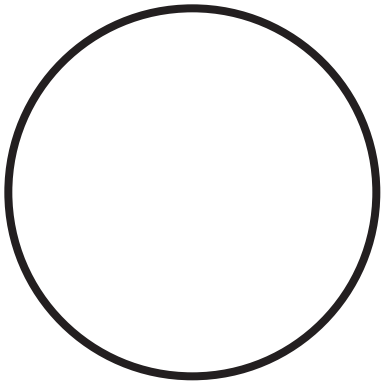

1/4

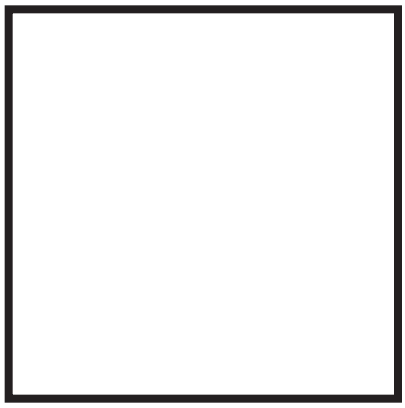

1/4

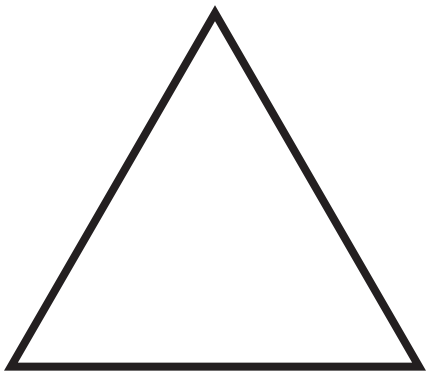

1/2

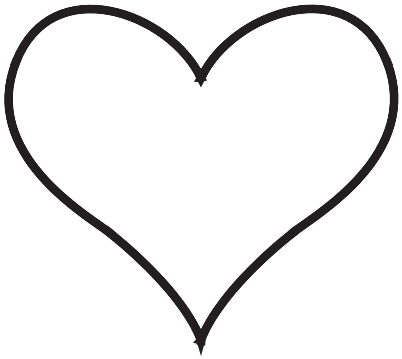

1/2

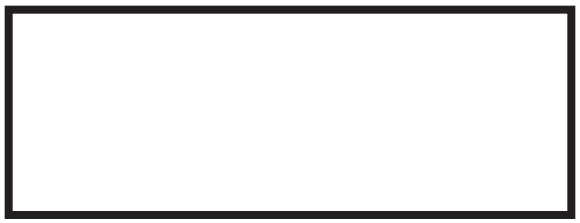

1/3

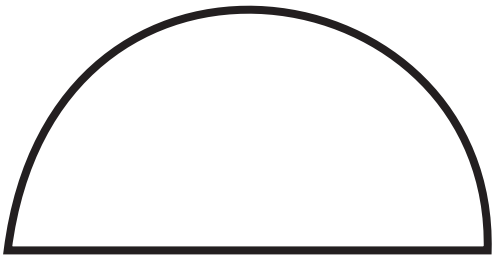

1/3

Copyright 2008-2009 Education.com

Created by : education.com
www.education.com/worksheets

Great job!

_____

is an Education.com math superstar

education.com