MATH essentials

K

Kindergarten

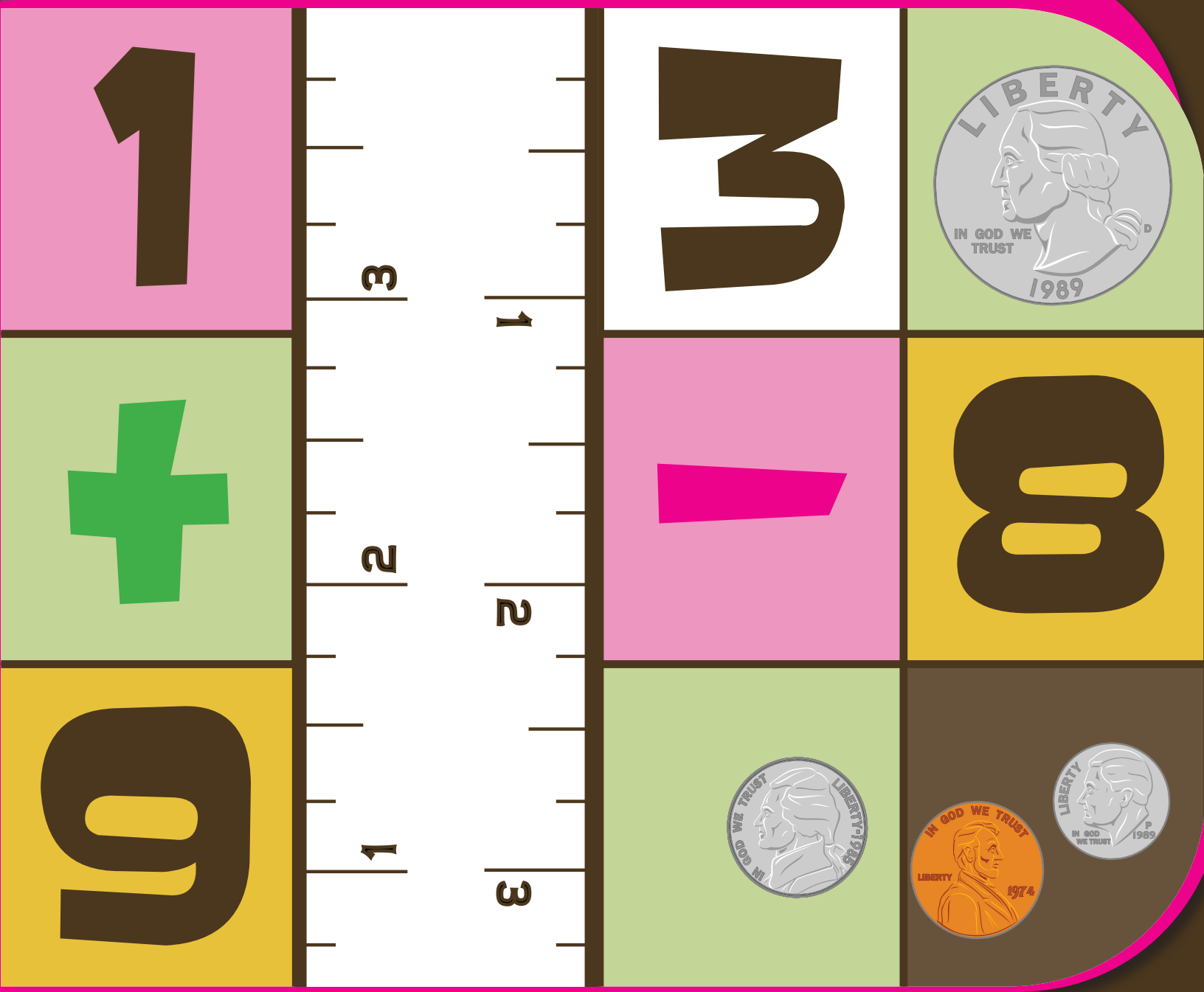

education.com

Table of Contents

Kindergarten Math Essentials

Missing Numbers: 1-5
Missing Numbers: 5-10
Number Match Up
Connect the Dots: Ice Cream Cone
Help the Grocer Count the Fruit
Which Alien is Taller?
Measure Space
Compare Weights
Sort and Count Fruits
Animal Jumble
Crowsed Campground: Counting Campers
Sudoku Colors
Match the Coins
Money Sort
Can You Find the Nickels
My Coin Sorting Graph
Draw to Add
Twinkle, Twinkle Addition
Number Maze 3
Picture Puzzle

Certificate of Completion

Want more workbooks? Join Education.com Plus to save time and money.
http://www.education.com/education-plus/

Copyright © 2012 Education.com. All Rights Reserved

Missing Numbers

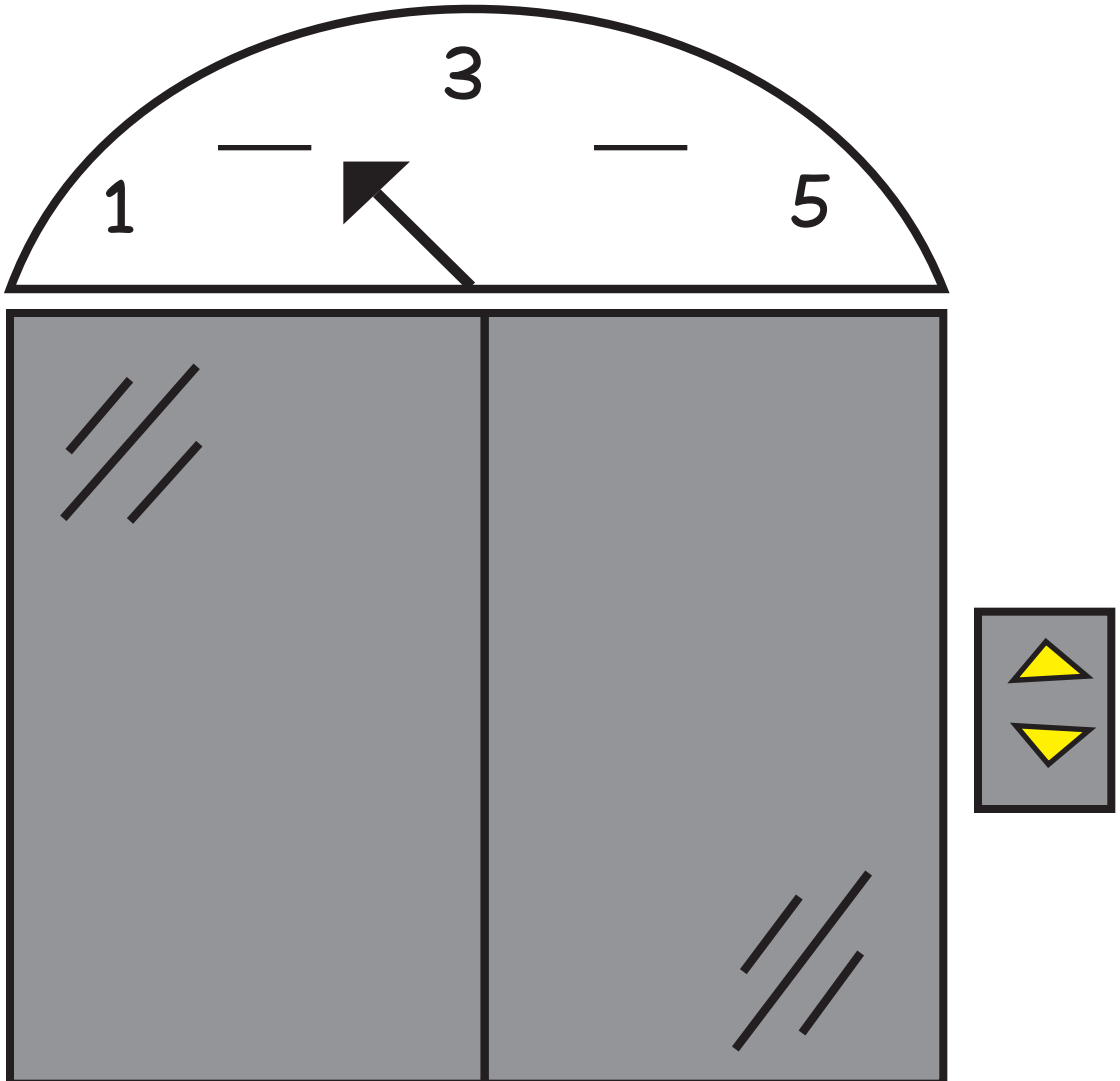

Fill in the missing numbers on the elevator.

Copyright 2008-2009 Education.com

Created by : education.com
www.education.com/worksheets

Missing Numbers

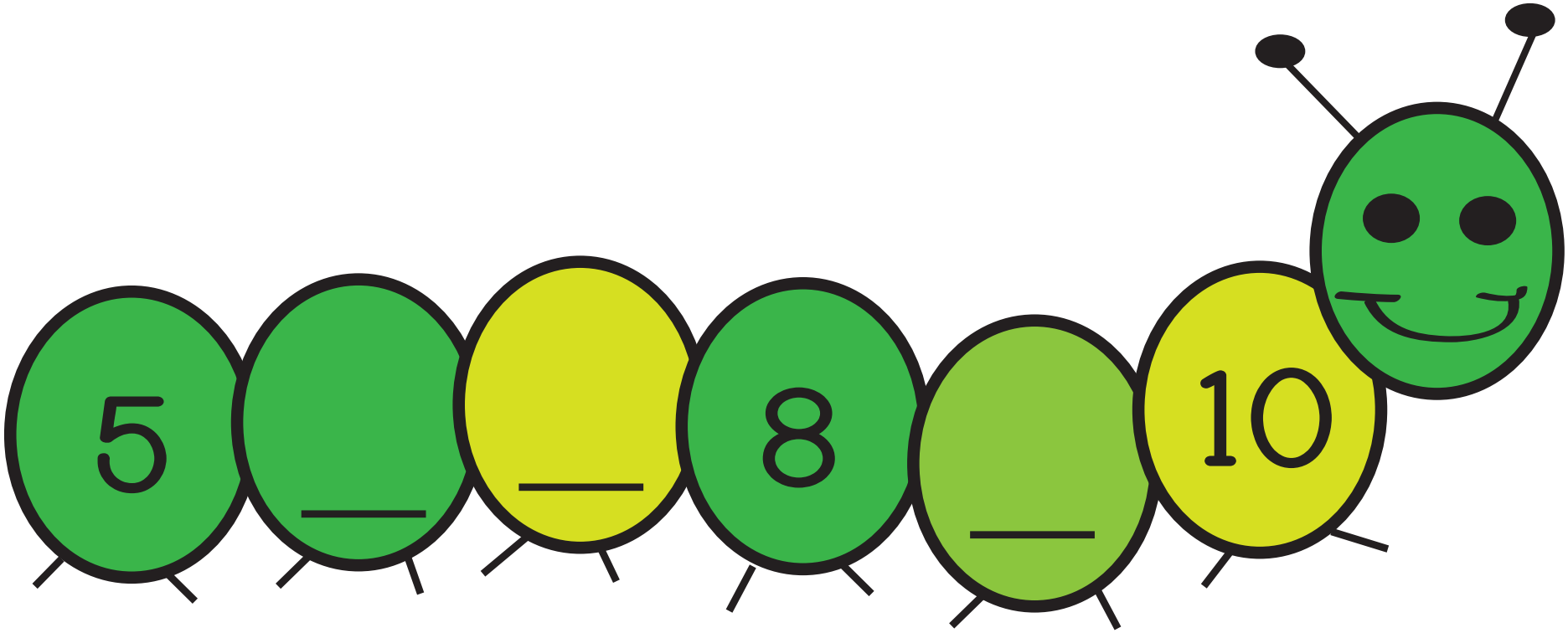

Fill in the missing numbers on the caterpillar.

Copyright 2008-2009 Education.com

Created by : education.com
www.education.com/worksheets

Math
Numbers

Number Match Up

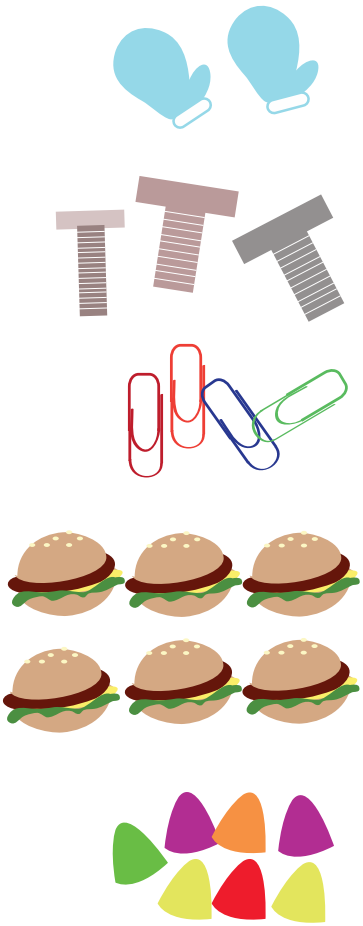

Draw a line to match each number with the correct group of items.

4

7

3

6

2

Now write the numbers that match the words below.

One	Five	Nine

education.com Copyright © 2010-2011 by Education.com

Connect the Dots

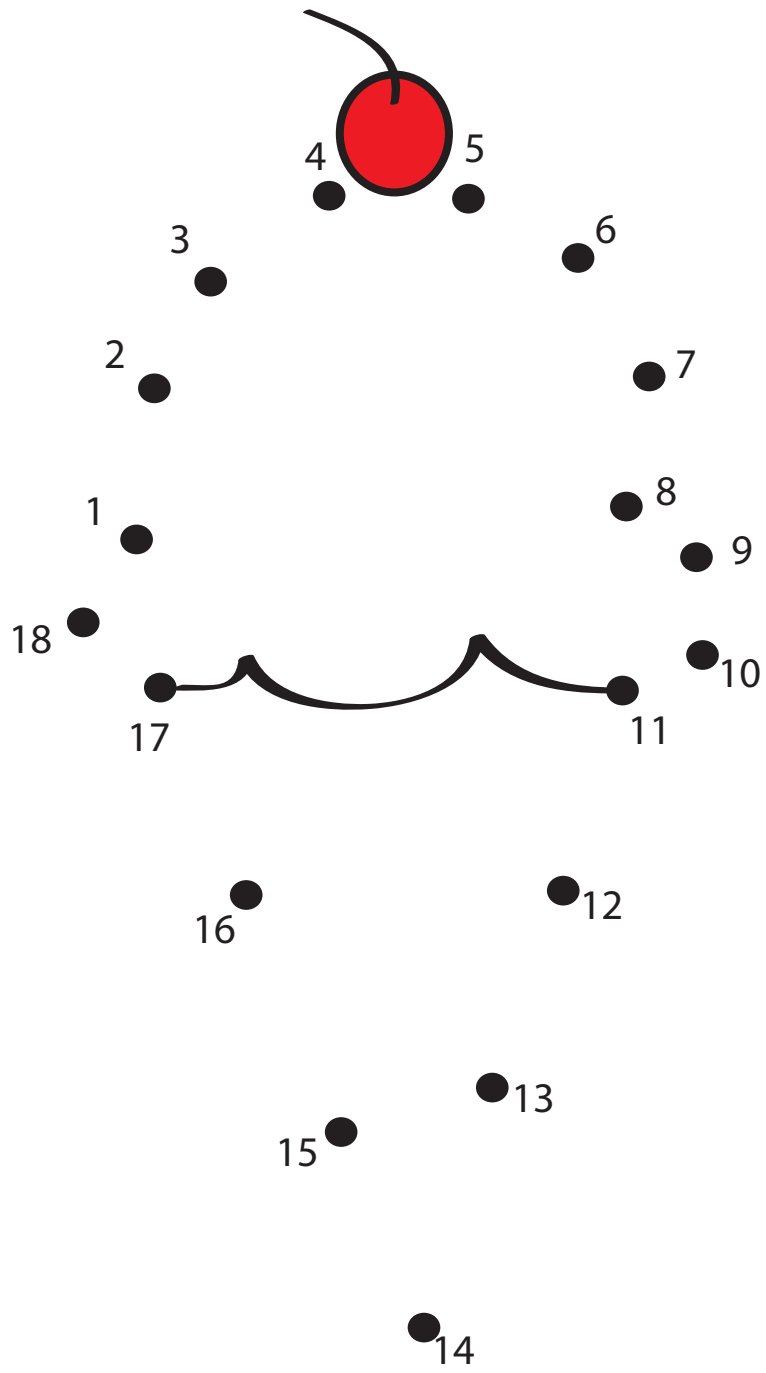

Start with the number 1 dot. Connect all the dots in numerical order to discover a picture that starts with the letter I.

Copyright 2008-2009 Education.com

Created by : education.com
www.education.com/worksheets

Help the Grocer Count the Fruit

Write the amount of fruit shown in each box.

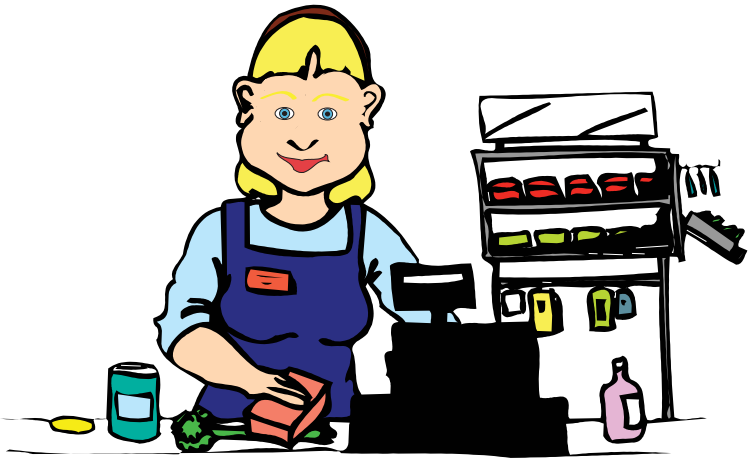

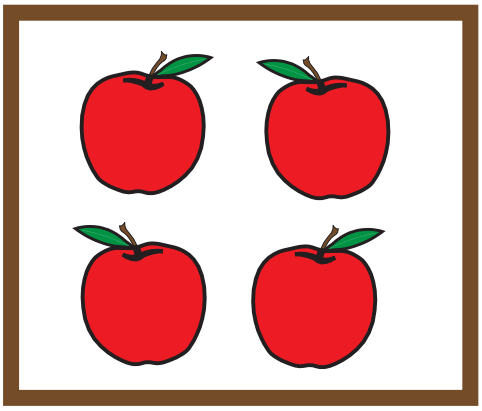

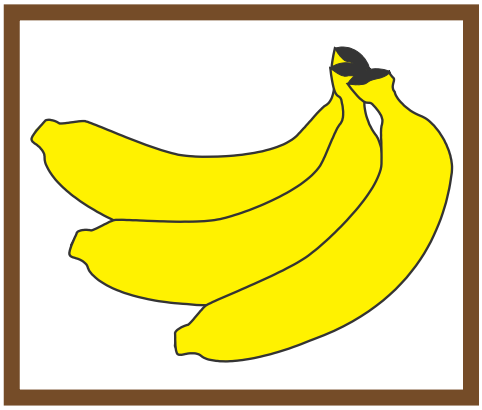

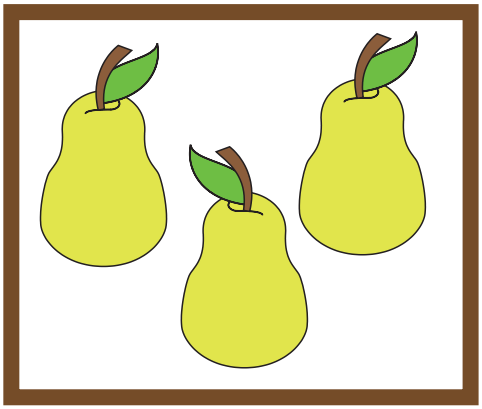

_____ _____ _____

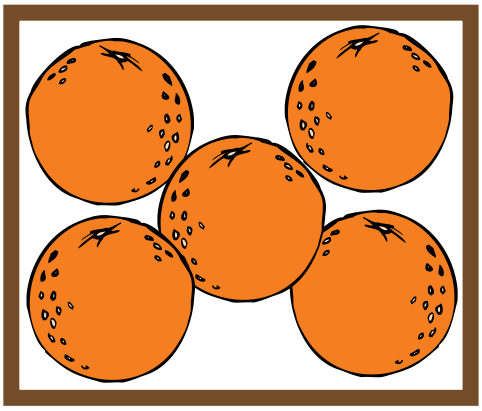

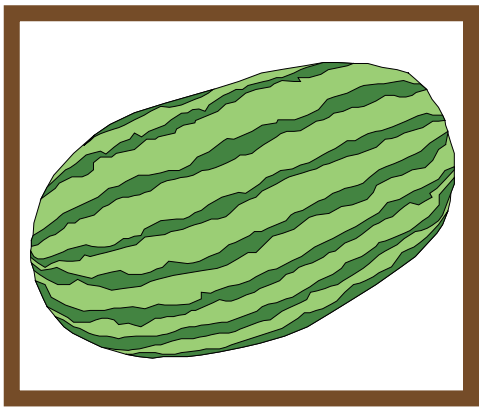

_____ _____

Copyright 2008-2009 Education.com

Created by : education.com
www.education.com/worksheets

Which Alien is taller?

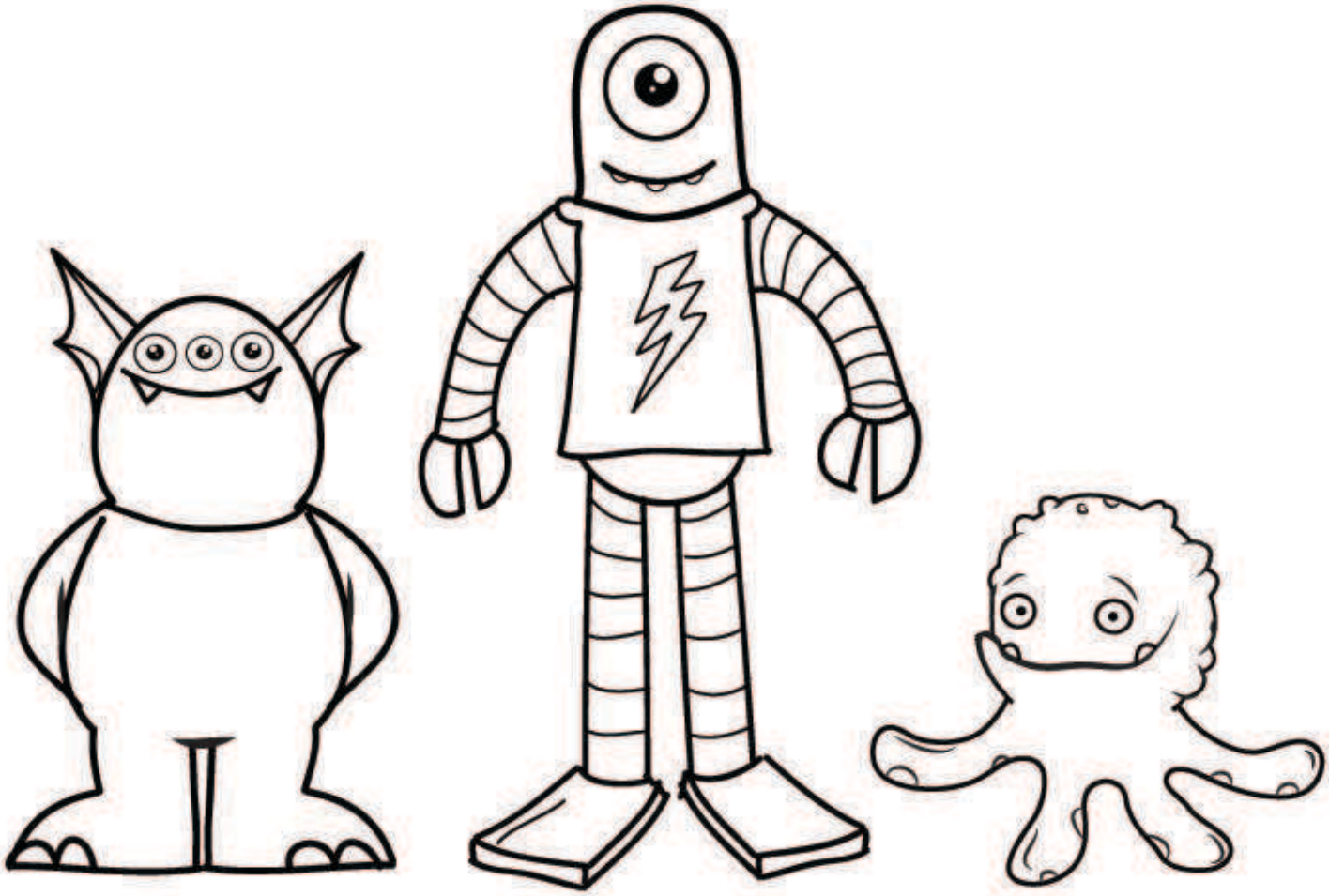

Number each Space Alien from tallest to shortest.

A. _____ B. _____ C. _____

education.com Copyright © 2011-2012 by Education.com More worksheets at www.education.com/worksheets

MEASURE SPACE

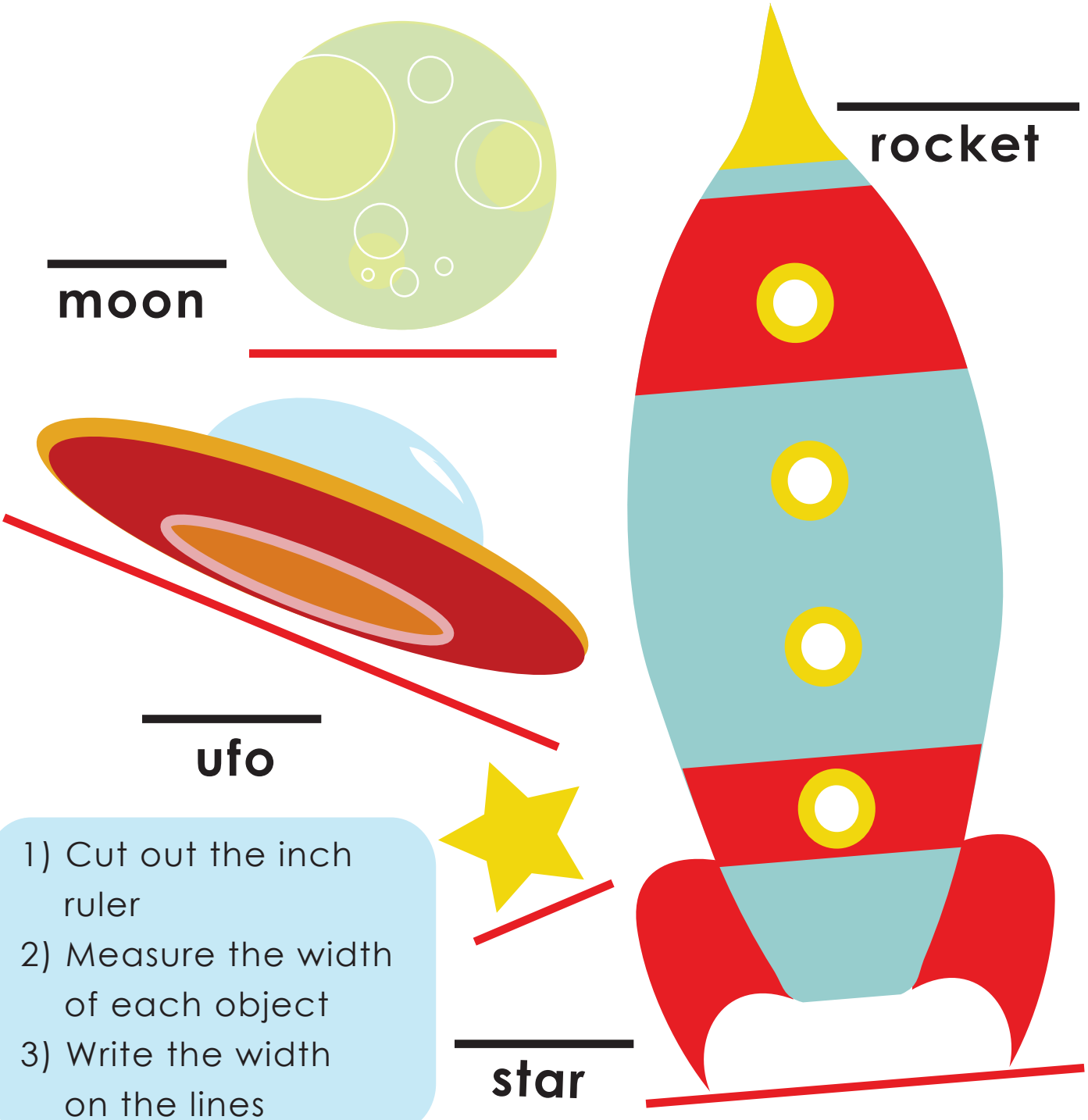

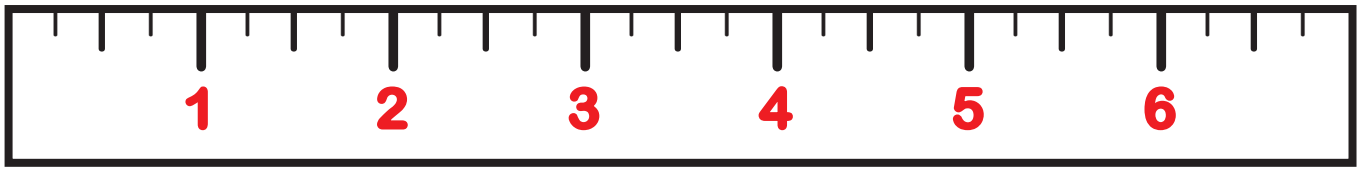

1) Cut out the inch ruler
2) Measure the width of each object
3) Write the width on the lines

education.com Copyright © 2011-2012 by Education.com

More worksheets at www.education.com/worksheets

COMPARE WEIGHTS

Circle the heaviest object. Draw a square around the lightest object.

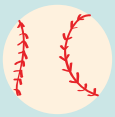

BASEBALL

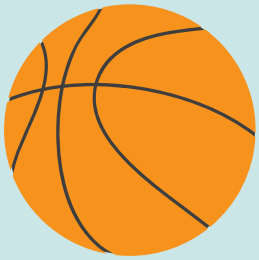

BASKETBALL

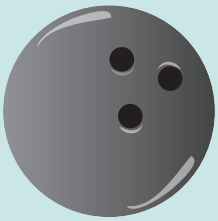

BOWLING BALL

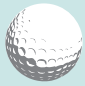

GOLF BALL

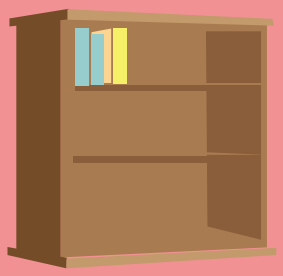

BOOKCASE

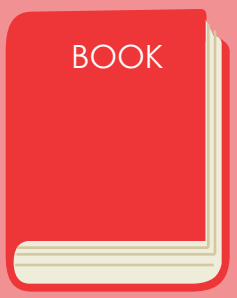

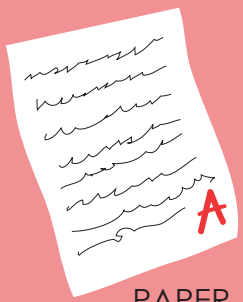

PAPER

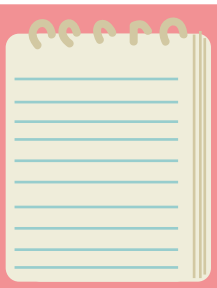

NOTEPAD

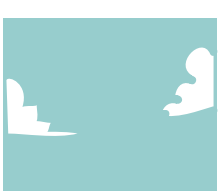

PHOTO

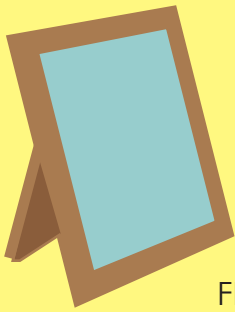

FRAME

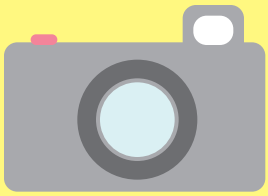

CAMERA

education.com Copyright © 2011-2012 by Education.com

Sort And Count Fruits

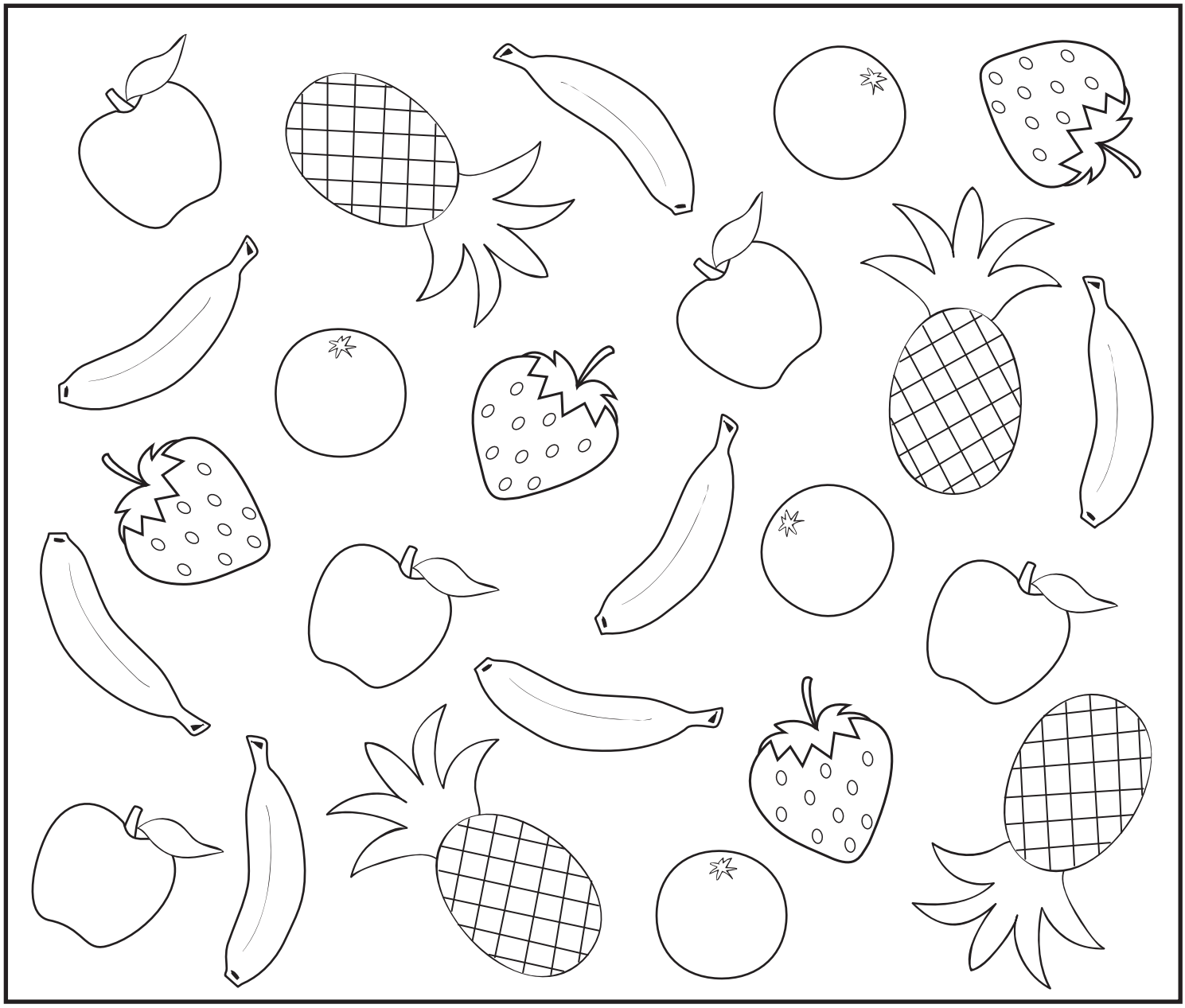

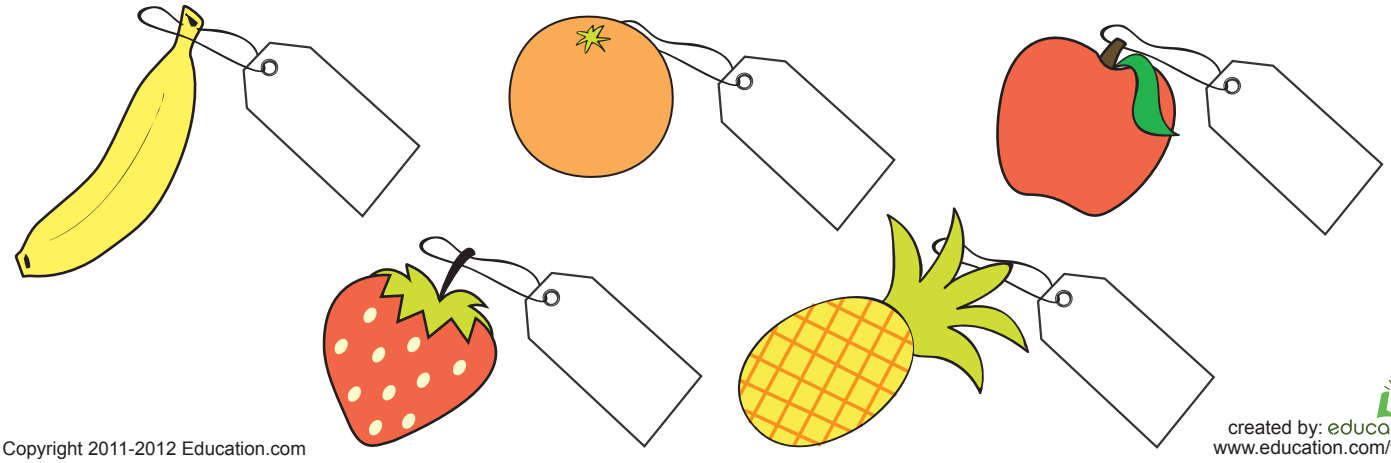

All the fruits are mixed up. Can you help sort them out by coloring the same fruit in a single color? Then count each type of fruit to find out how many there are, and write the number on the tag.
Parent tip: Ask your child to cross out each fruit as they count.

Copyright 2011-2012 Education.com

created by: education.com
www.education.com/worksheets

Math
Counting

Animal Jumble

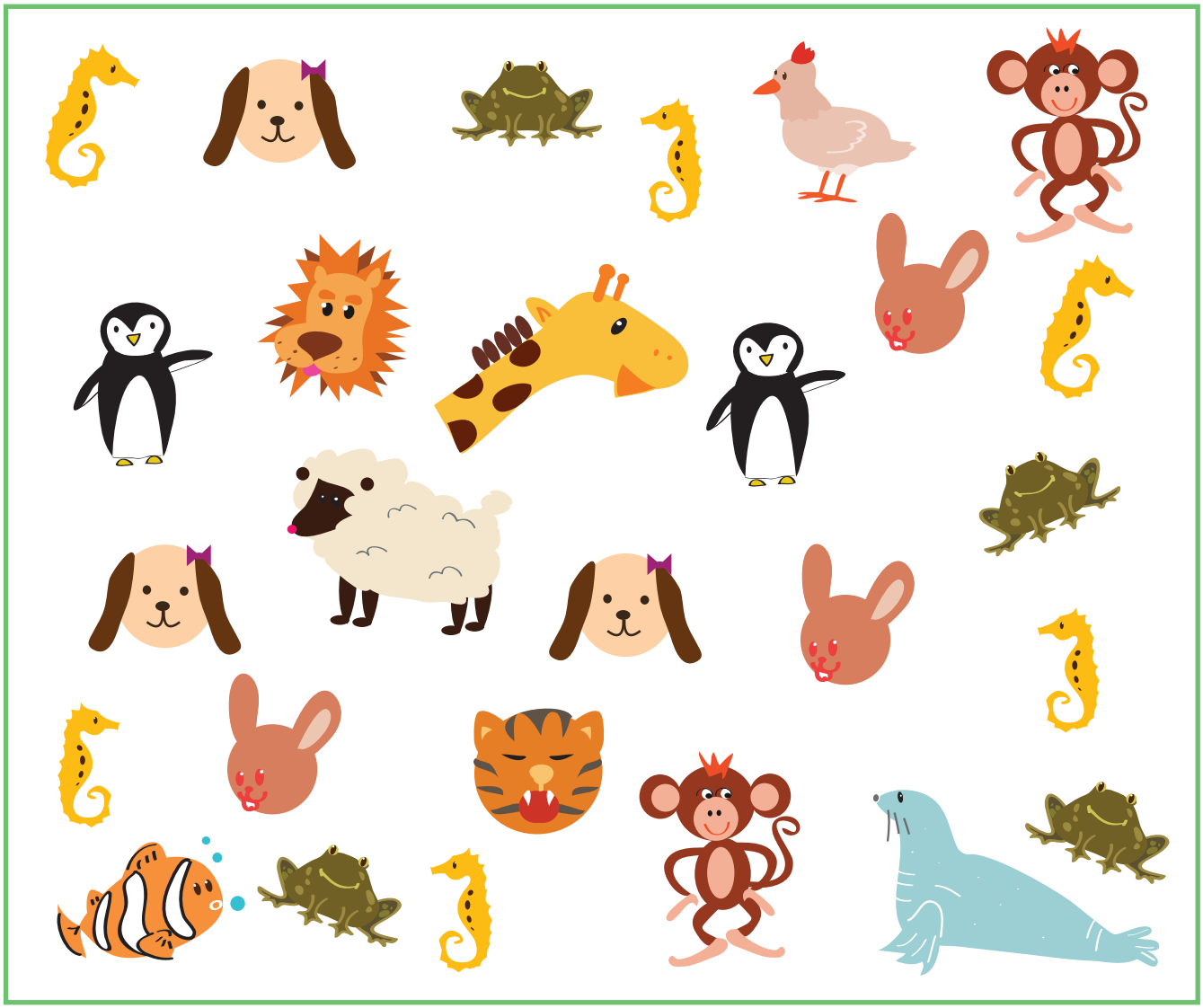

Look at the pictures, then follow the directions below.

1. Draw circles around the rabbits.
2. Draw squares around the monkeys.
3. Cross out the toads.
4. How many dogs are there?
5. How many penguins are there?
6. How many lions are there?
7. How many animals are there in all?

education.com Copyright © 2010-2011 by Education.com

Crowded Campground: Counting Campers

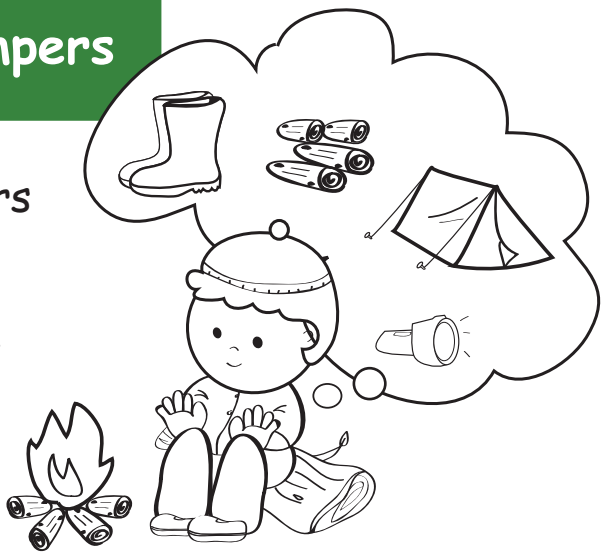

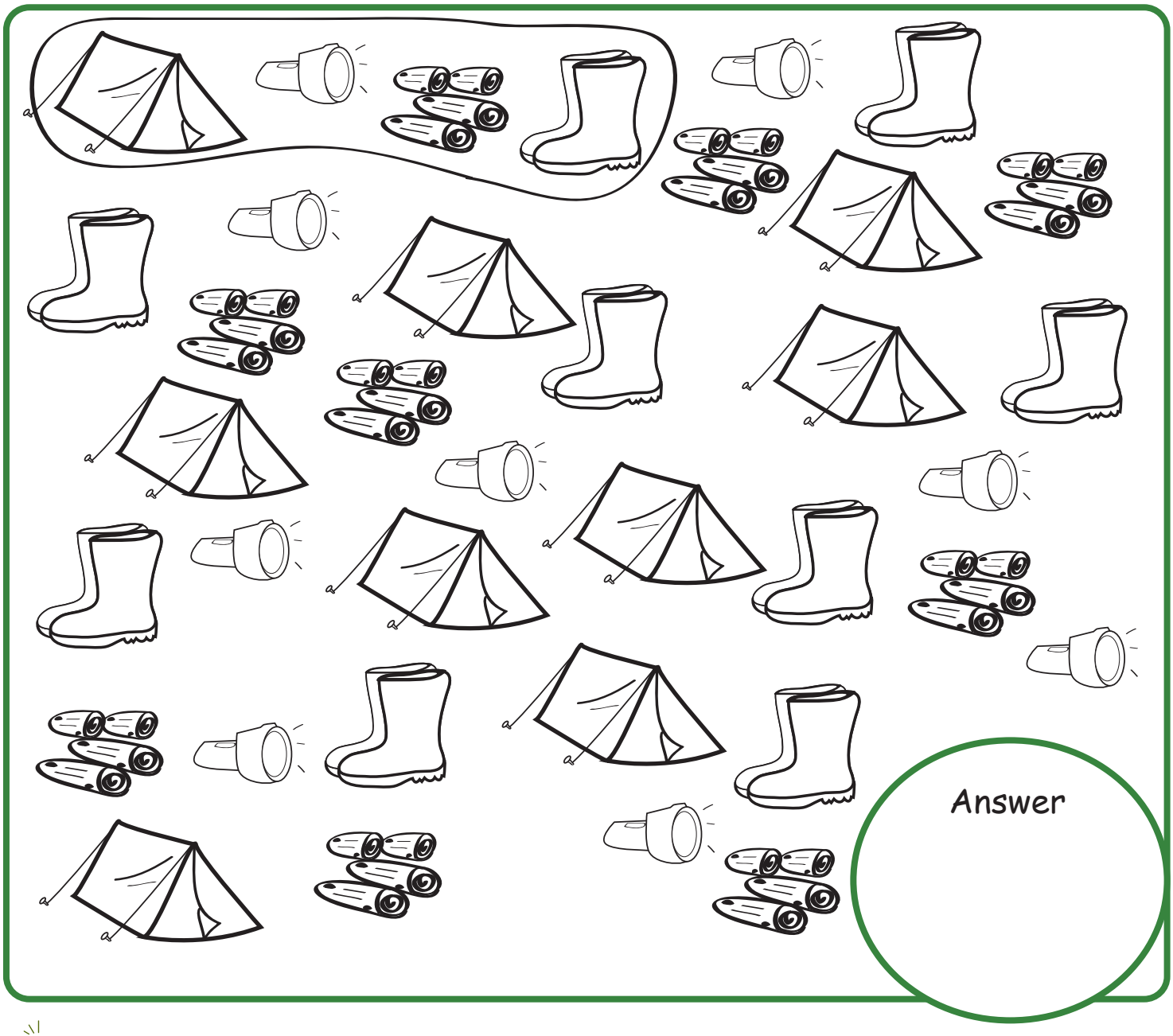

This campsite is crowded! How many campers are there? Each camper needs four items: rainboots, logs, a flash light, and a tent. Group these four items together to find out how many campers are in the camp.

education.com Copyright © 2009-2010 by Education.com

easy

Sudoku Colors

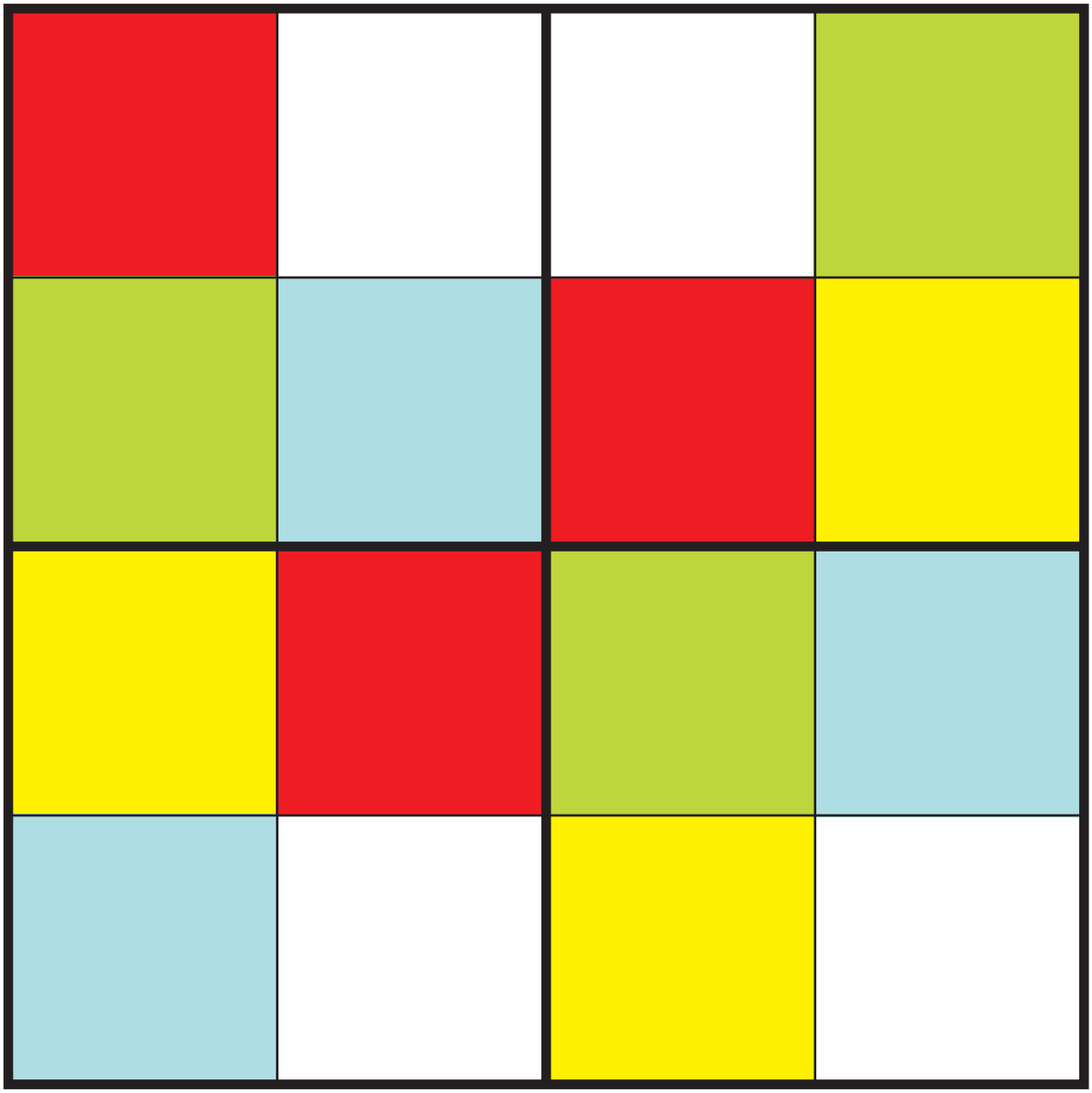

This is a Sudoku puzzle!
To play, color in the blank squares. Remember: The colors red, blue, green, and yellow each must appear only once in each row, column, and block.

Copyright 2008-2009 Education.com

Created by : education.com
www.education.com/worksheets

MATCH THE COINS

Draw a line to connect each coin on the left to its name on the right.

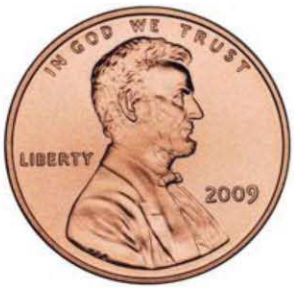

Quarter

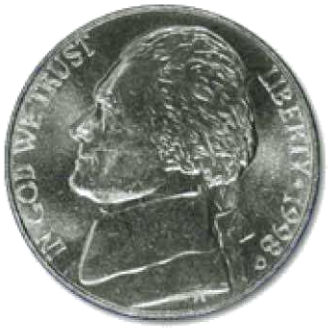

Penny

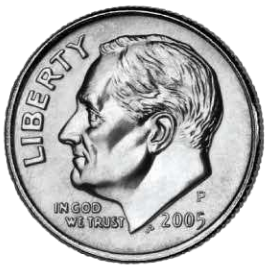

Nickel

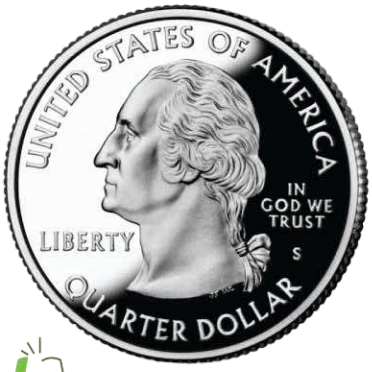

Dime

education.com Copyright © 2010-2011 by Education.com

Money Sort

Cut out the coins and glue them into the correct piggy bank.

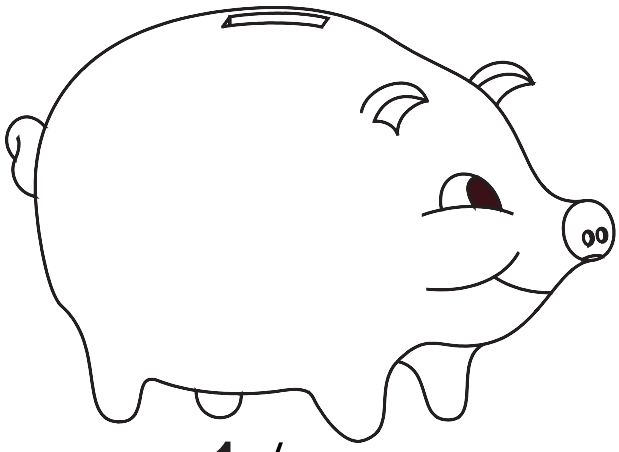

1¢

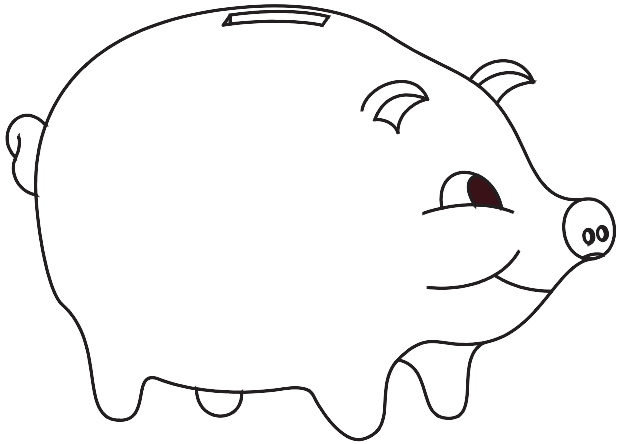

5¢

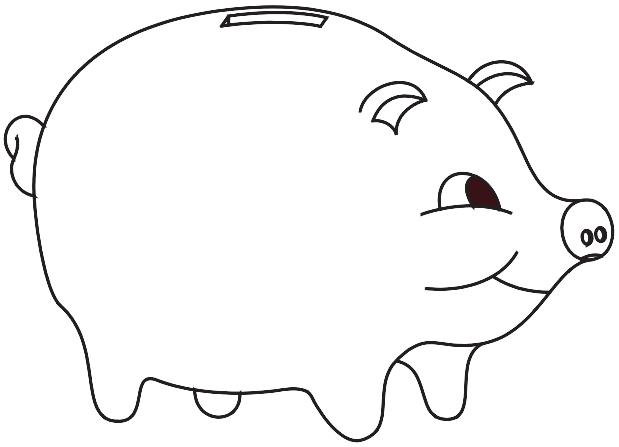

10¢

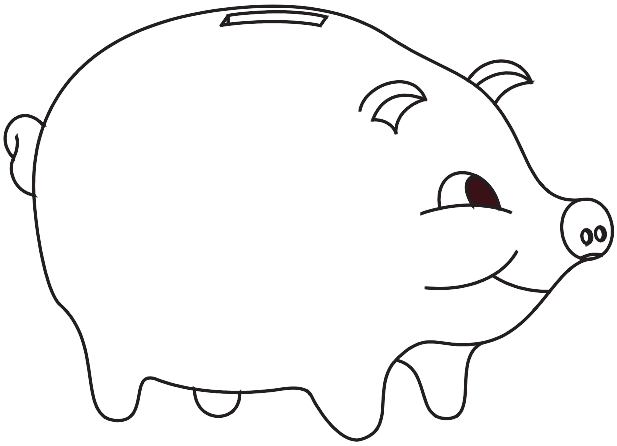

25¢

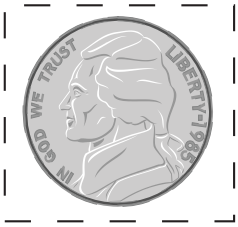

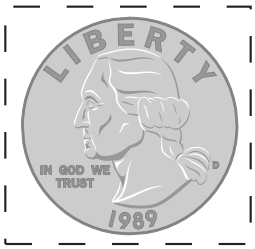

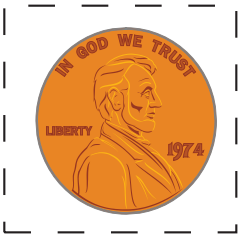

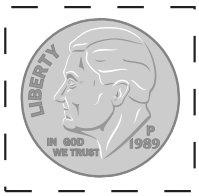

Copyright 2008-2009 Education.com

Created by : education.com
www.education.com/worksheets

Can You Find the Nickels?

This coin 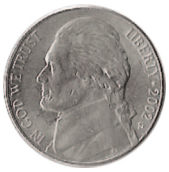 is called a **NICKEL**. Circle all of the **NICKELS** in this picture.

How many **NICKELS** did you find? Write the number below.

_____

_____

Copyright 2008-2009 Education.com

Created by : education.com
www.education.com/worksheets

My Coin Sorting Graph

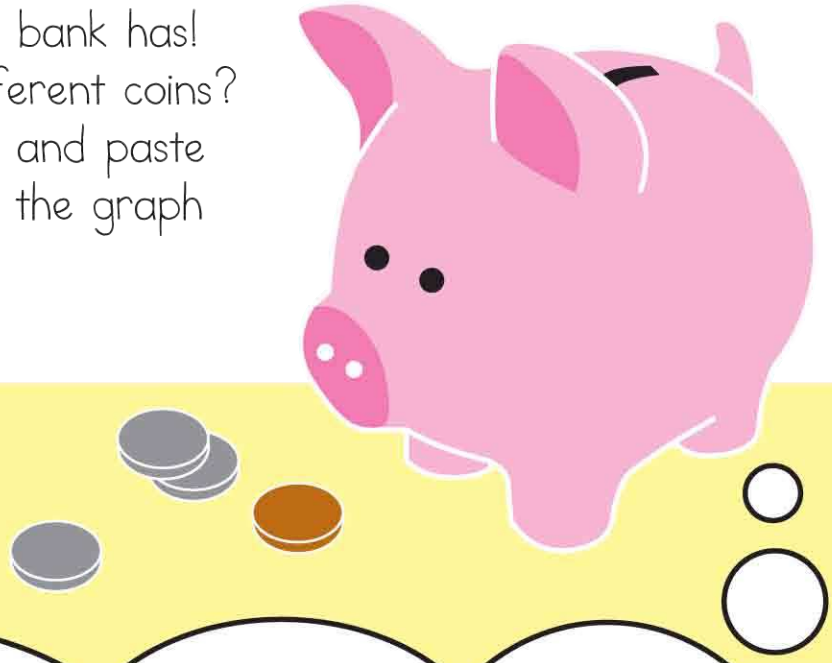

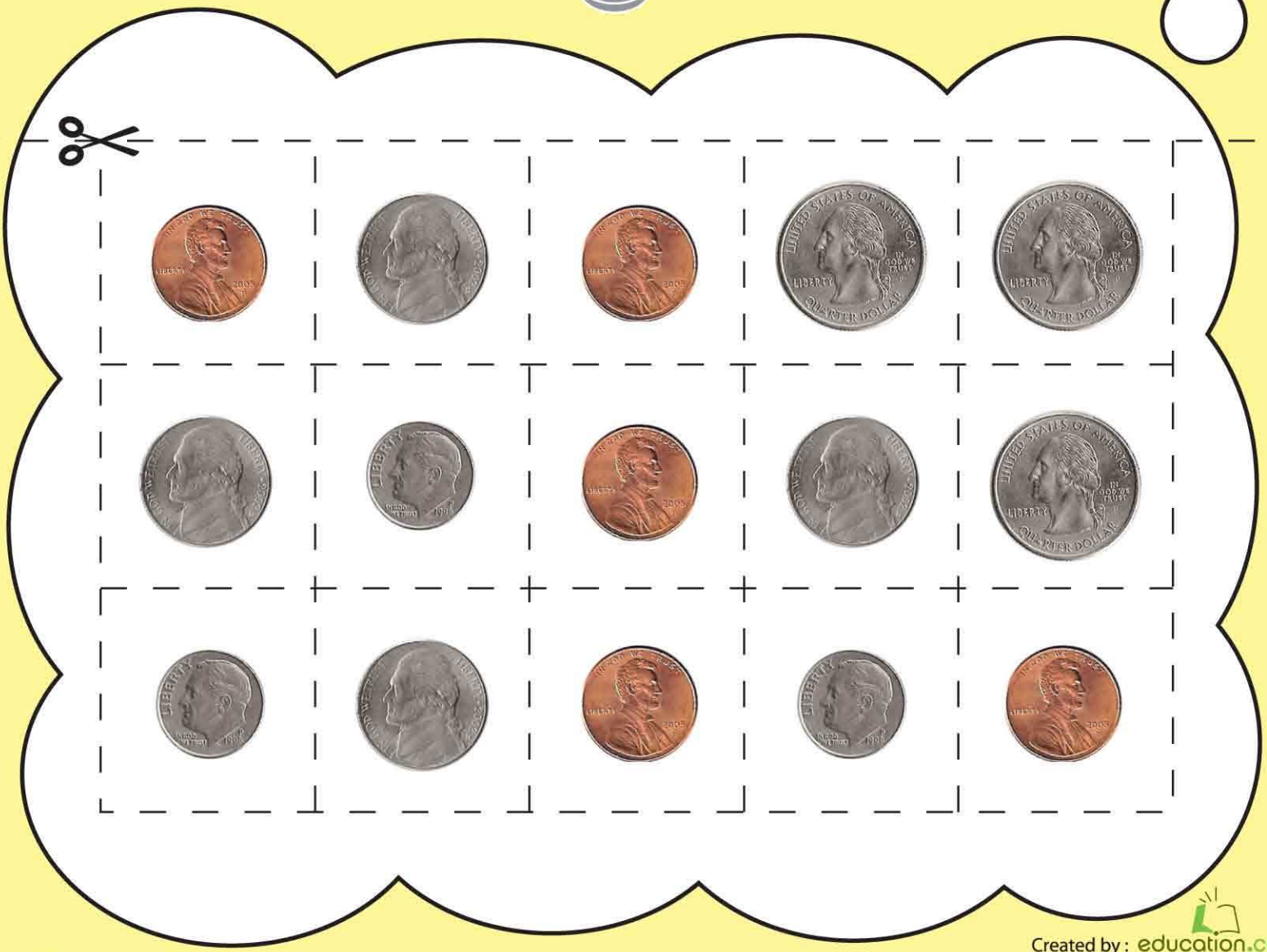

Look at all the coins the piggy bank has!
Will you help sort all of the different coins?
Cut out the coins on this page and paste
them in the correct column on the graph
on the next page.

Copyright 2008-2009 Education.com

Created by : education.com
www.education.com/worksheets

1¢	5¢	10¢	25¢
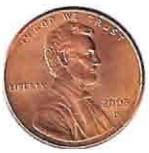	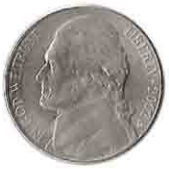	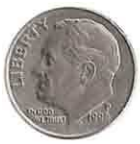	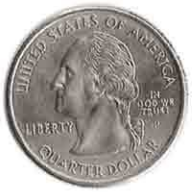

Copyright 2008-2009 Education.com

Created by : education.com
www.education.com/worksheets

Math
Counting

Draw to Add

Follow the directions to add more objects.
Then count them up to answer the questions.

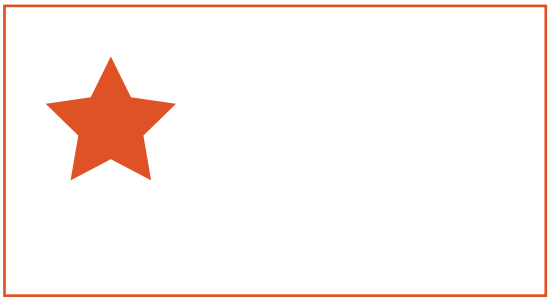

Draw 4 more stars.

Now there are _____ stars.

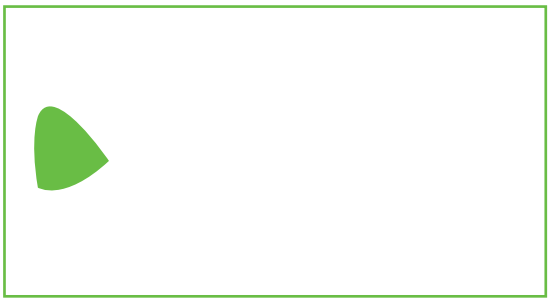

Draw 6 more jellybeans.

Now there are _____ jellybeans.

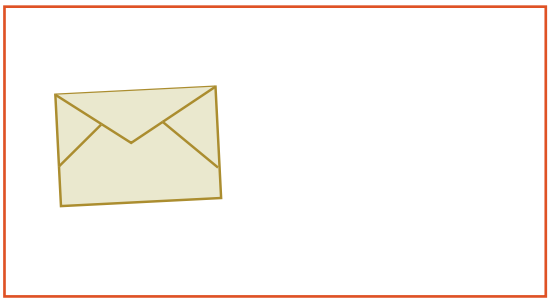

Draw 2 more envelopes.

Now there are _____ envelopes.

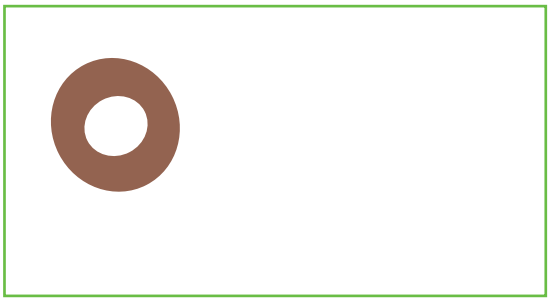

Draw 3 more donuts.

Now there are _____ donuts.

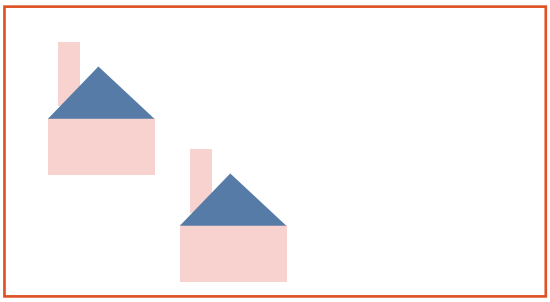

Draw 1 more house.

Now there are _____ houses.

education.com Copyright © 2010-2011 by Education.com

Twinkle, Twinkle

Addition

Add together the stars that are in each box and write your answer in the box on the right.

1	★★★ + ★★	3 +2 _____
2	★★ + ★★	2 +2 _____
3	★★★ + ★★★★	3 +4 _____
4	★★★★ + ★	4 +1 _____

education.com Copyright © 2011-2012 by Education.com

Number Maze 3

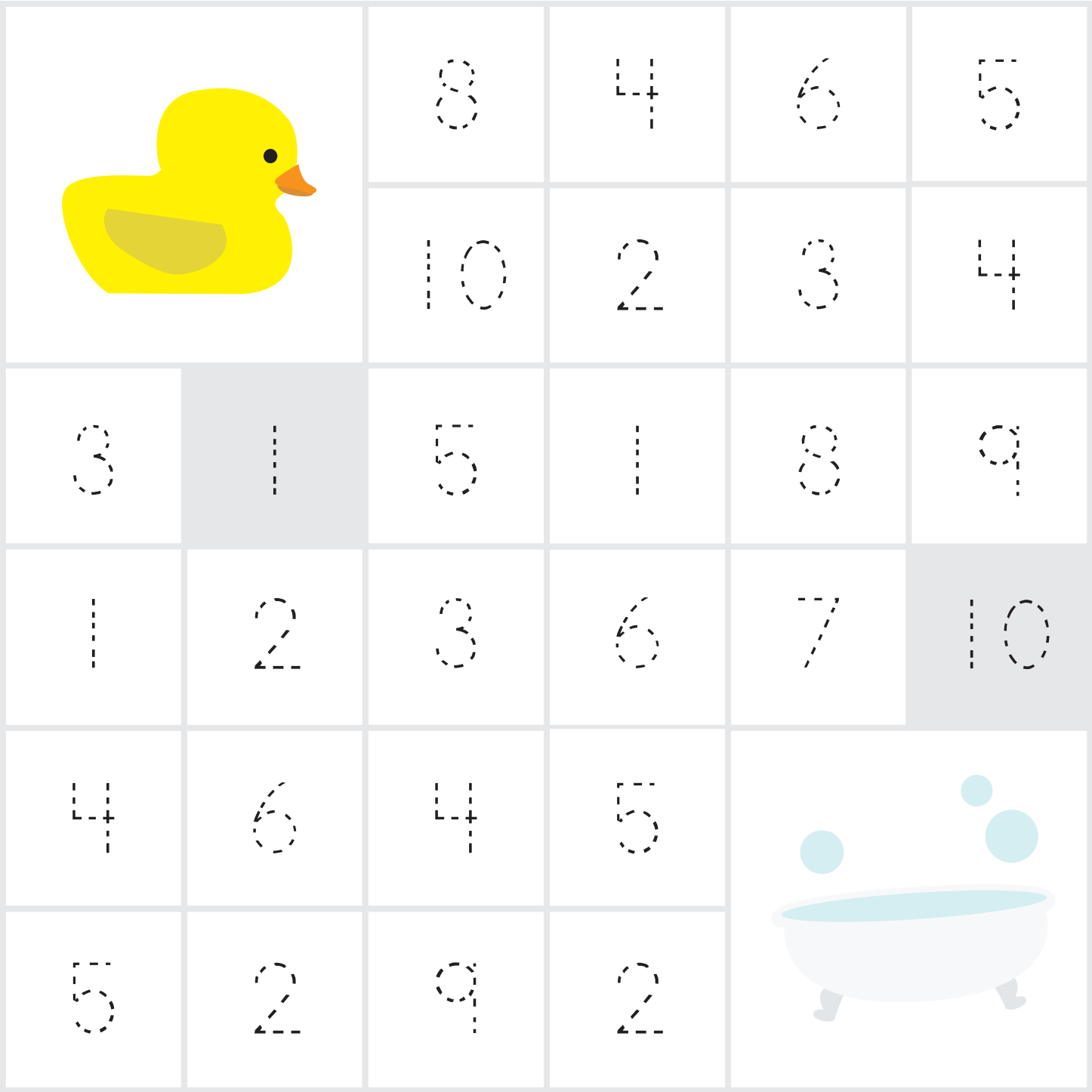

Can you help this rubber ducky take a bath? Draw a path from the rubber ducky to the bath tub by counting from 1 to 10 and tracing the numbers.

Copyright 2008-2009 Education.com

Created by : education.com
www.education.com/worksheets

Picture Puzzle

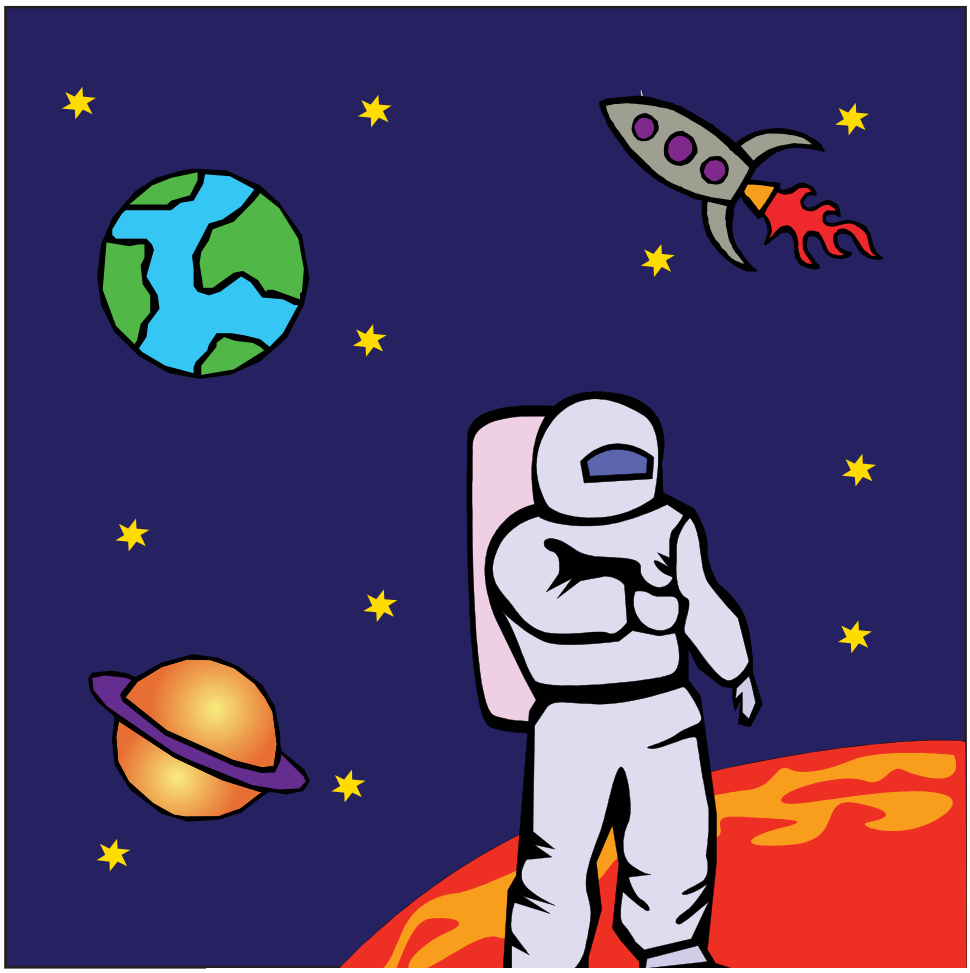

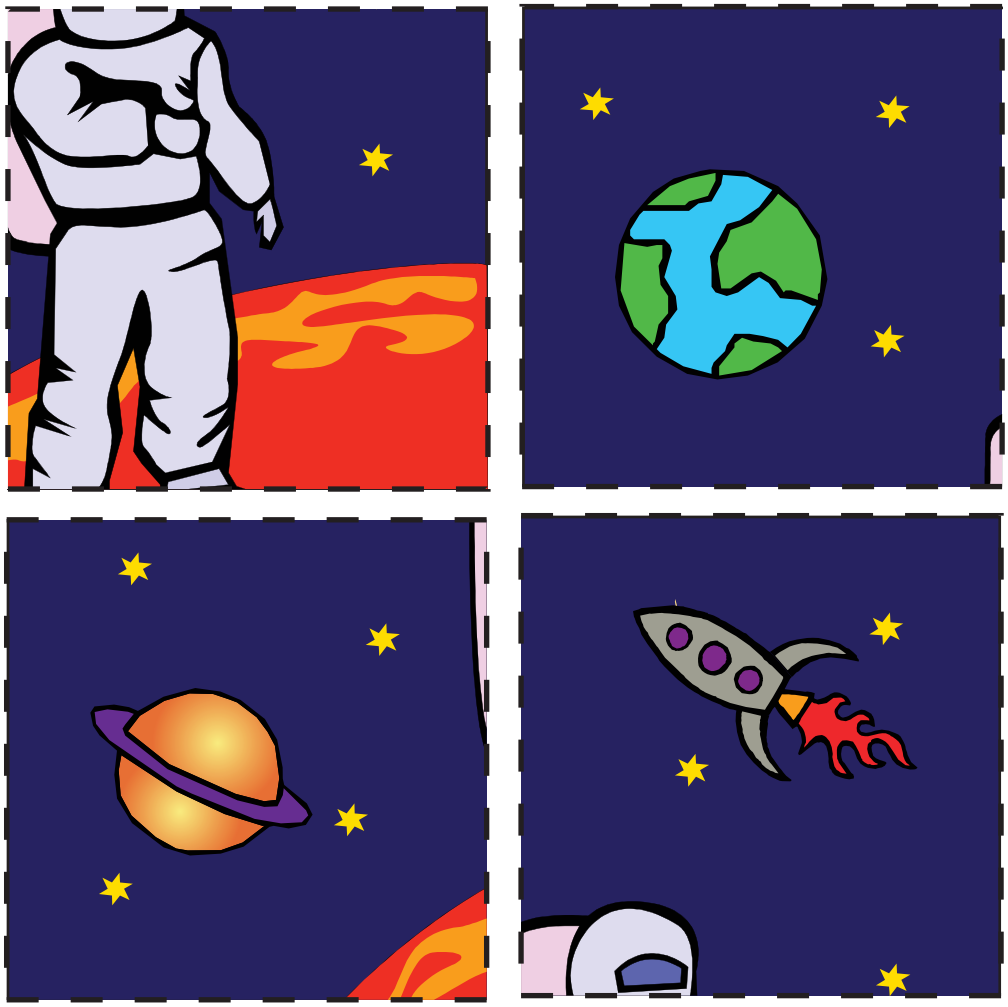

Cut out the mixed up picture pieces below and arrange them to look like the correct picture.

Copyright 2008-2009 Education.com

Created by : education.com
www.education.com/worksheets

Great job!

_____

is an Education.com math superstar

education.com