For Good

measure

K

Kindergarten

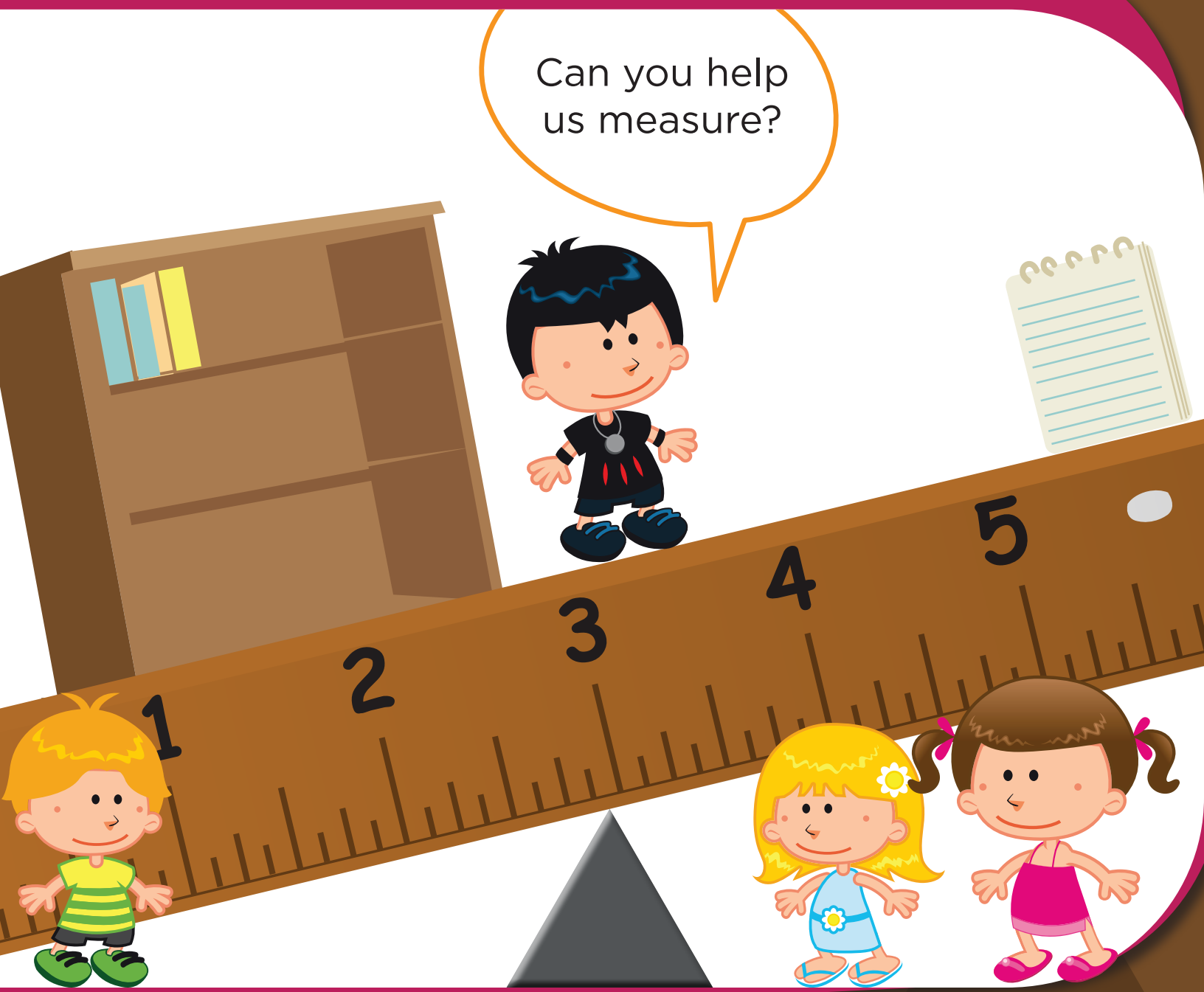

education.com

Table of Contents

For Good Measure

Measure Your Ice Cream
Measure the Shapes
Measure Using a Ruler
Hat Graph
Measure the Numbers #1
Measure the Numbers #2
Measure the Numbers #3
Graph It! What Kind of Pet Do You Have?
Measure Space
Measure Vehicles
Graph It! What Color is Your Hair?
Compare Weights
Which Shark is the Longest?
Graph It! How Many Siblings Do You Have?
Compare Sizes: Small, Medium, Large
Let's Compare
Graph It! What is Your Favorite Holiday?

Certificate of Completion

Want more workbooks? Join Education.com Plus to save time and money.
http://www.education.com/education-plus/

Copyright © 2012 Education.com. All Rights Reserved

Measure Your Ice Cream

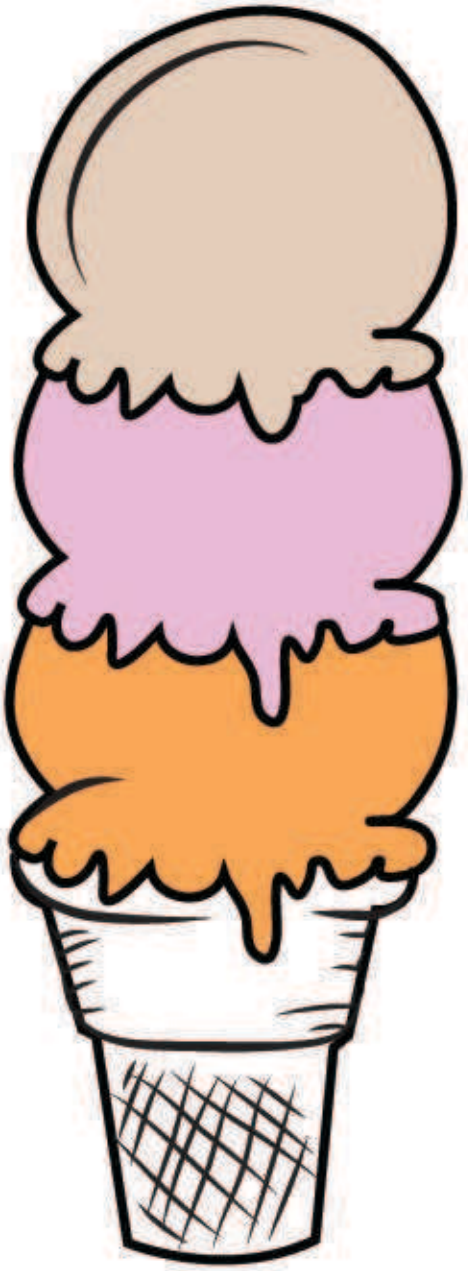

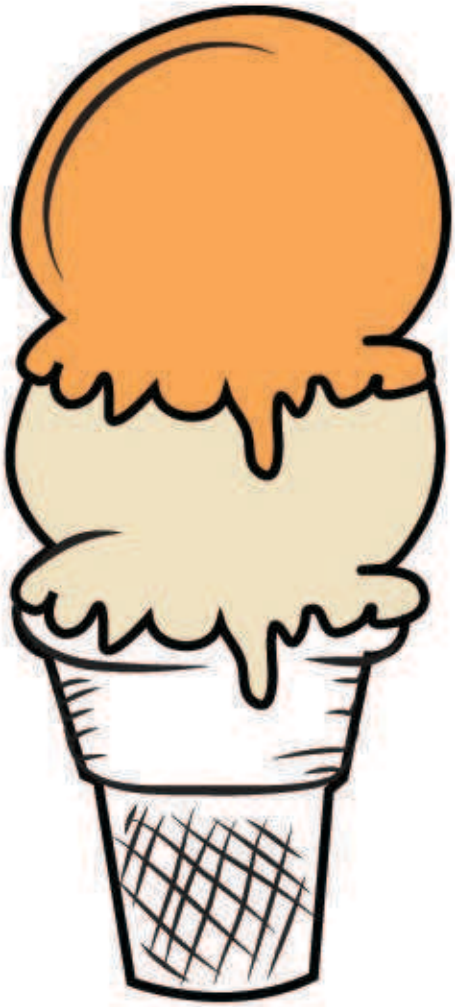

Find out the height of each ice cream scoop!

1 scoop = 1 inch.

A. _____

B. _____

education.com

Copyright © 2011-2012 by Education.com

More worksheets at www.education.com/worksheets

Measure the Shapes

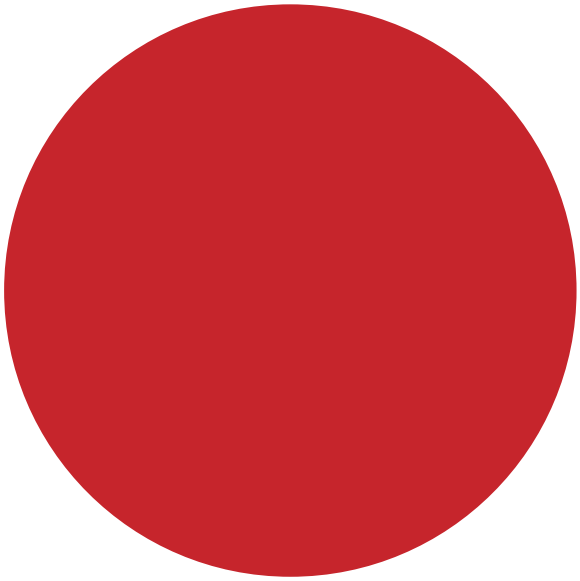

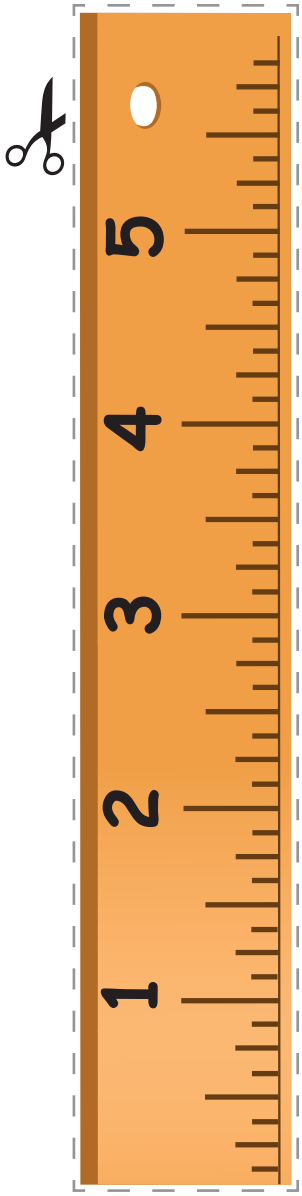

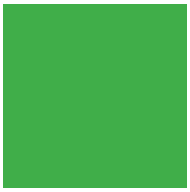

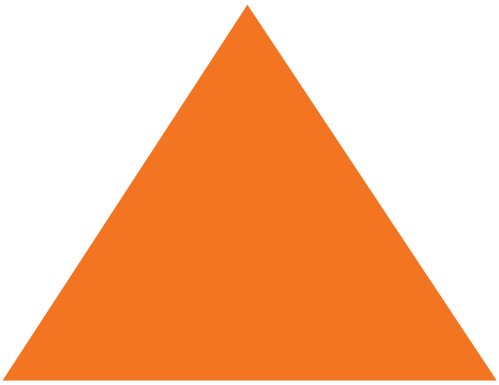

Cut out the ruler and write
how many inches tall each shape is.

education.com Copyright © 2011-2012 by Education.com

Measure Using a Ruler

Cut out the ruler and measure the pencil, footprint, and fork.

Circle the smallest object.

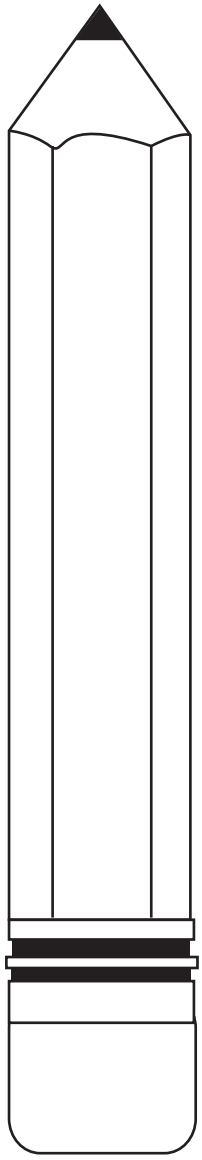

_____ inches

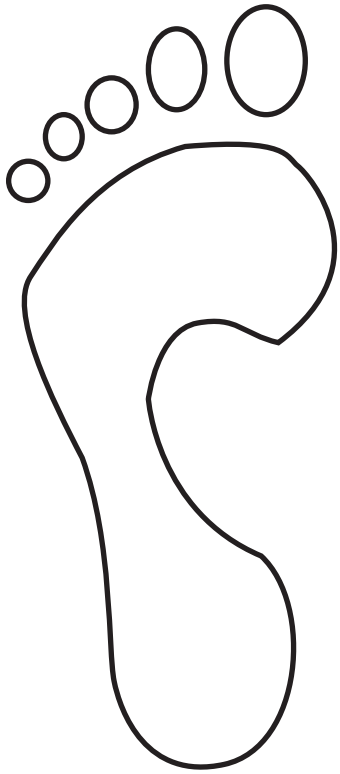

_____ inches

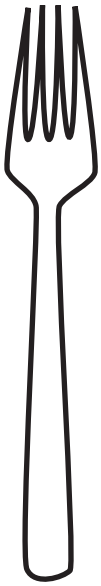

_____ inches

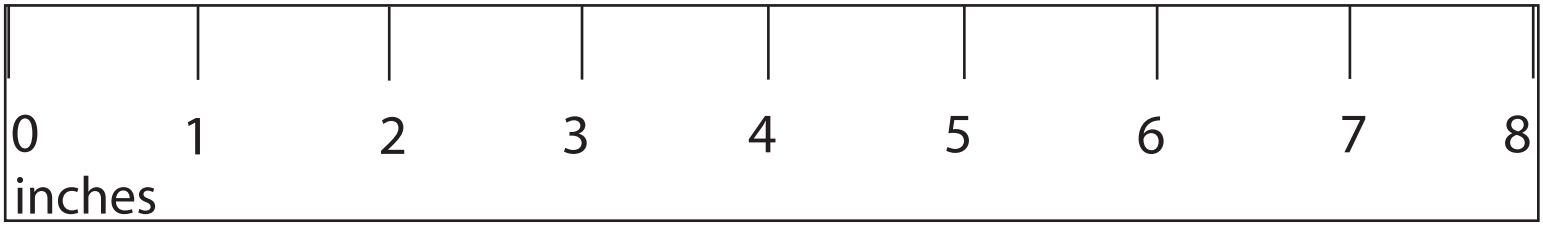

Copyright 2011-2012 Education.com

Hat Graph

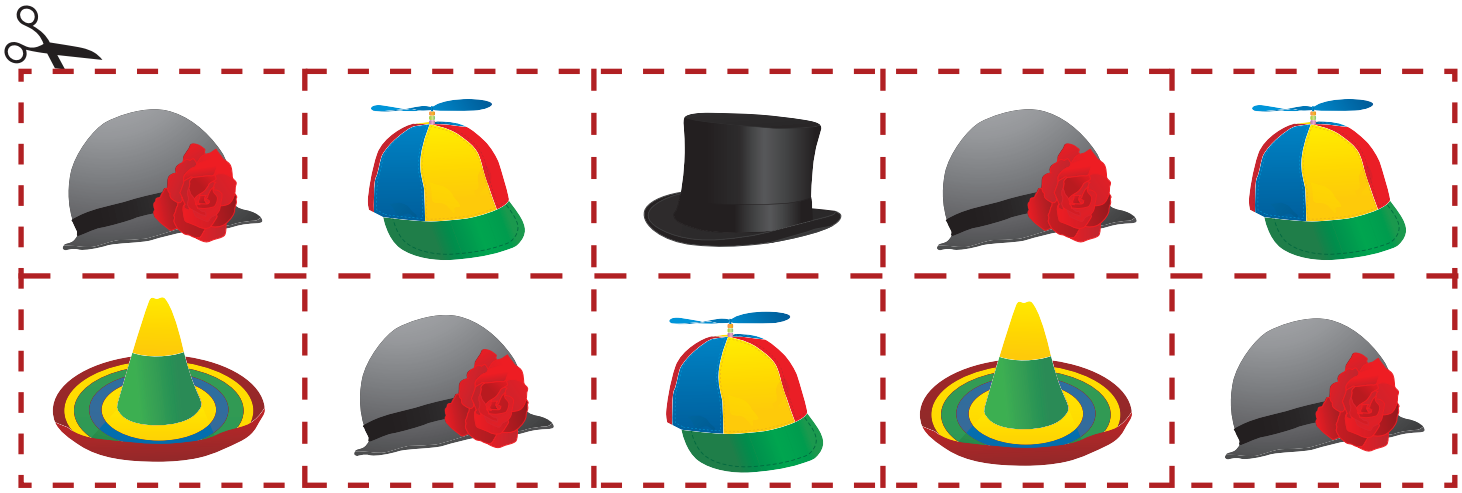

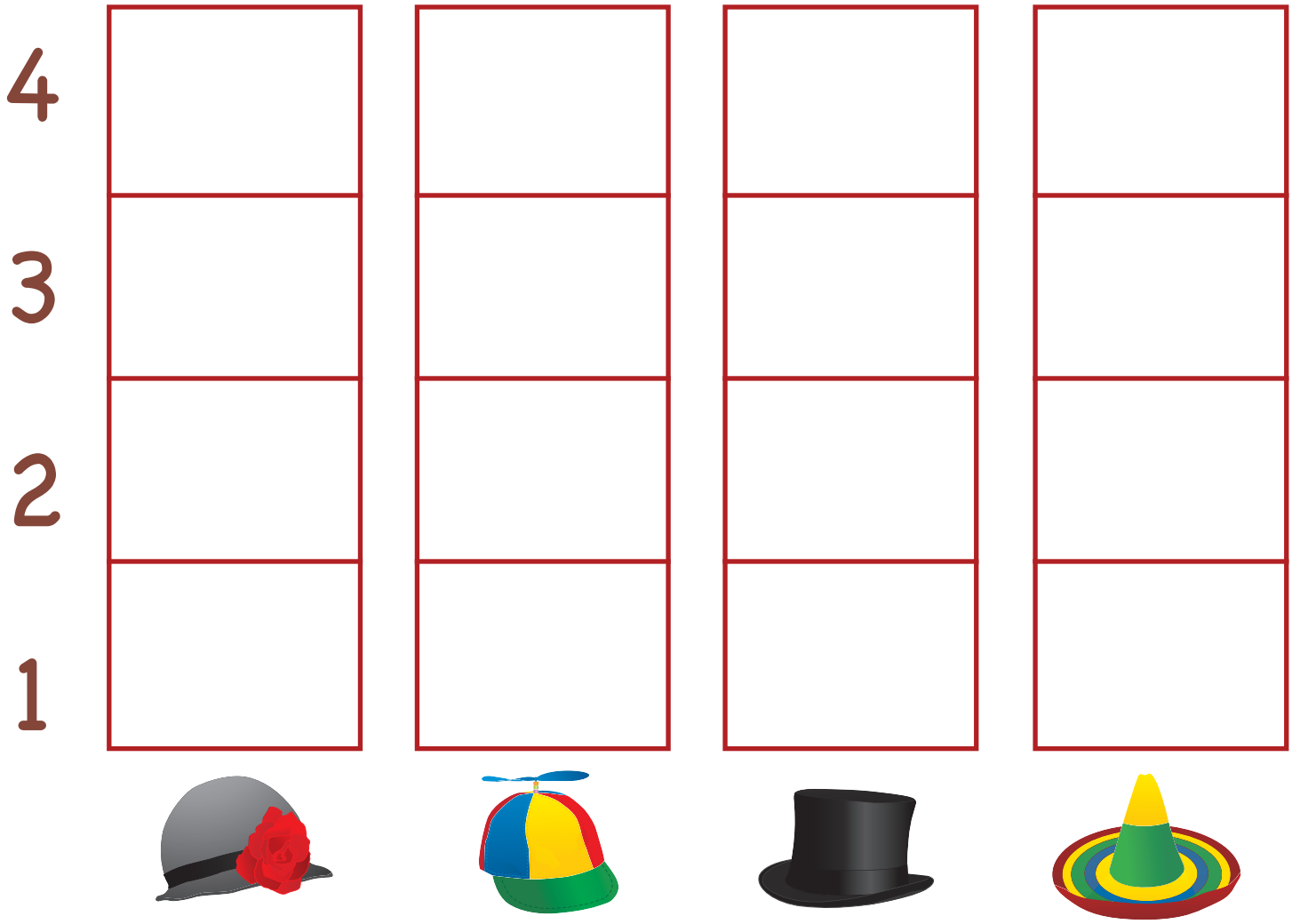

Cut out the hats and arrange each kind in a column.
Which row has the most? Which has the least?

education.com Copyright © 2010-2011 by Education.com

Measure the Numbers

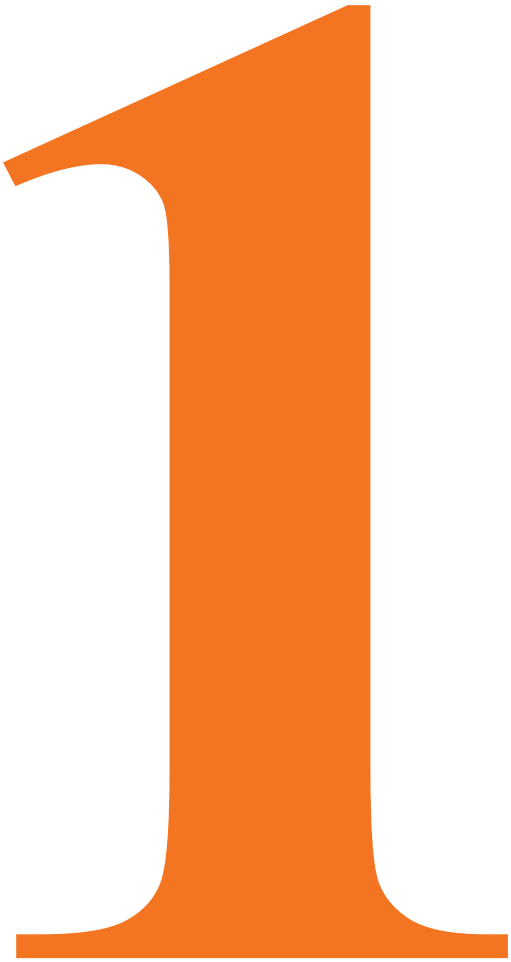

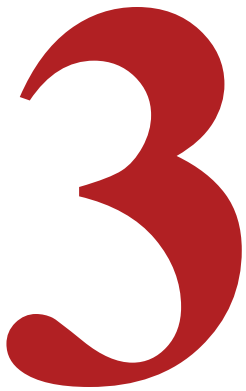

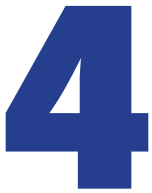

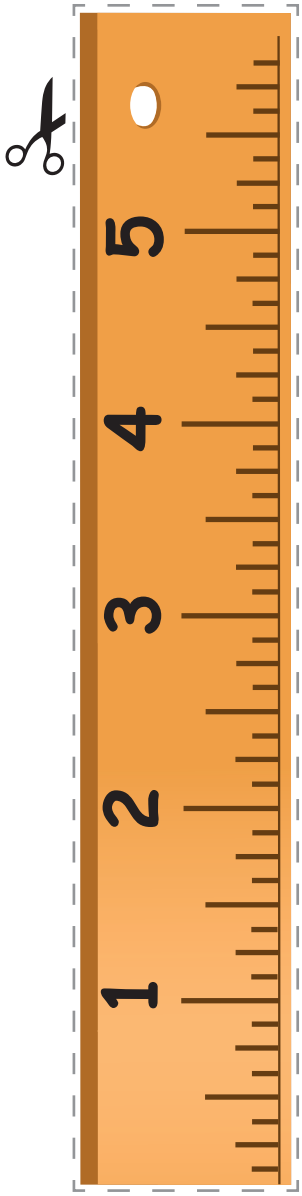

Cut out the ruler and write
how many inches tall each number is.

education.com Copyright © 2011-2012 by Education.com

Measure the Numbers

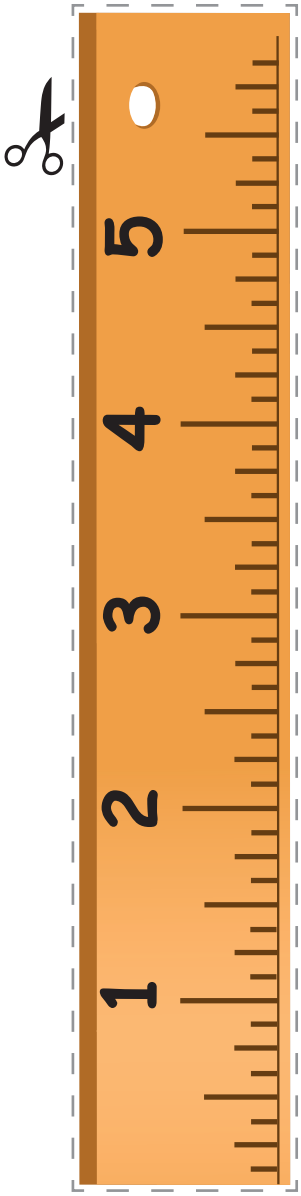

Cut out the ruler and write
how many inches tall each number is.

8

6

7

5

education.com Copyright © 2011-2012 by Education.com

Measure the Numbers

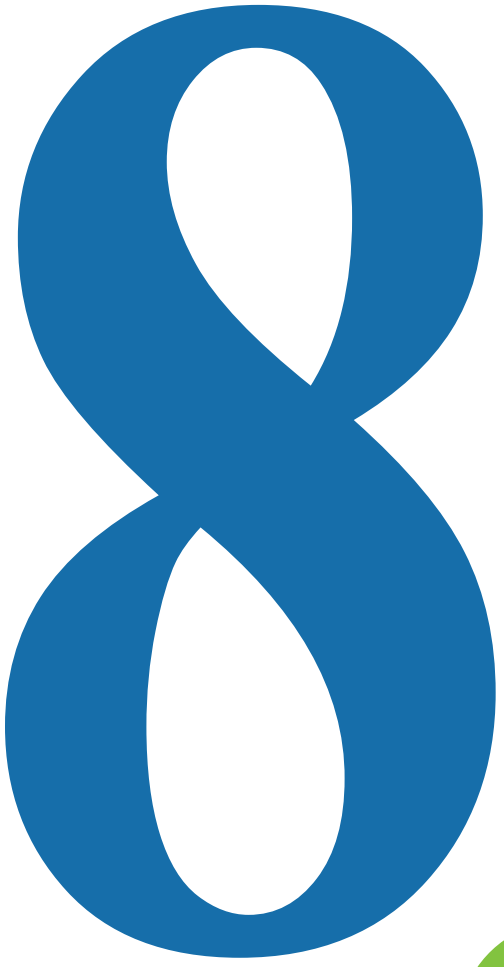

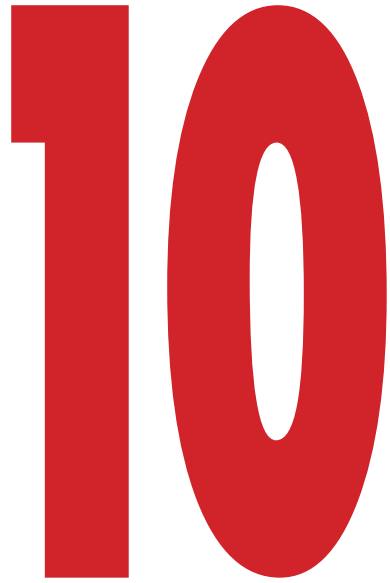

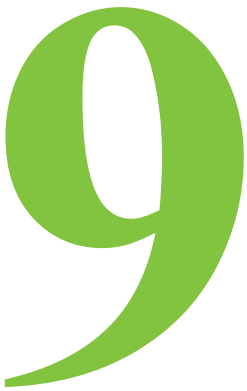

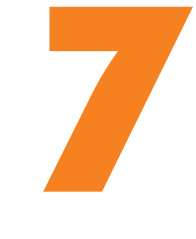

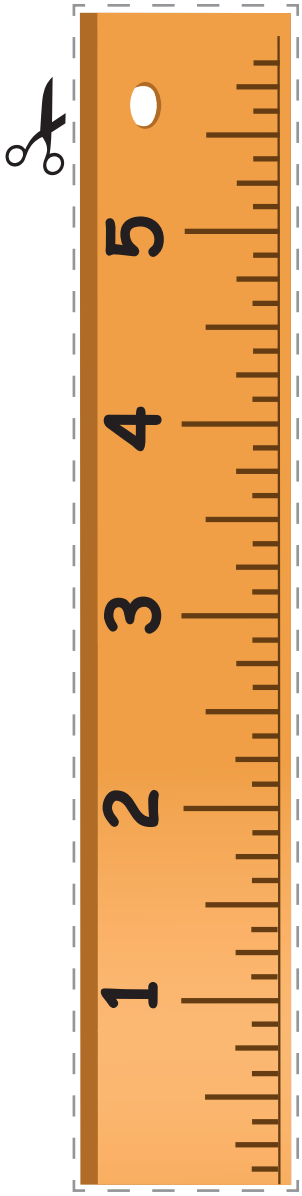

Cut out the ruler and write
how many inches tall each number is.

education.com Copyright © 2011-2012 by Education.com

Graph It!

What Kind of Pet Do You Have?

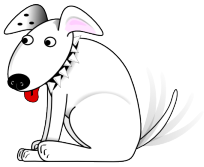

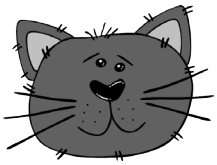

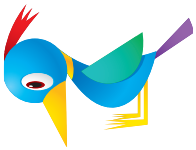

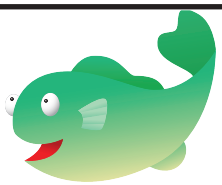

Ask your friends and family what kind of pet they have then write their names in the columns below.

	Dog	Cat	Bird	Other
5				
4				
3				
2				
1				

education.com Copyright © 2010-2011 by Education.com

MEASURE SPACE

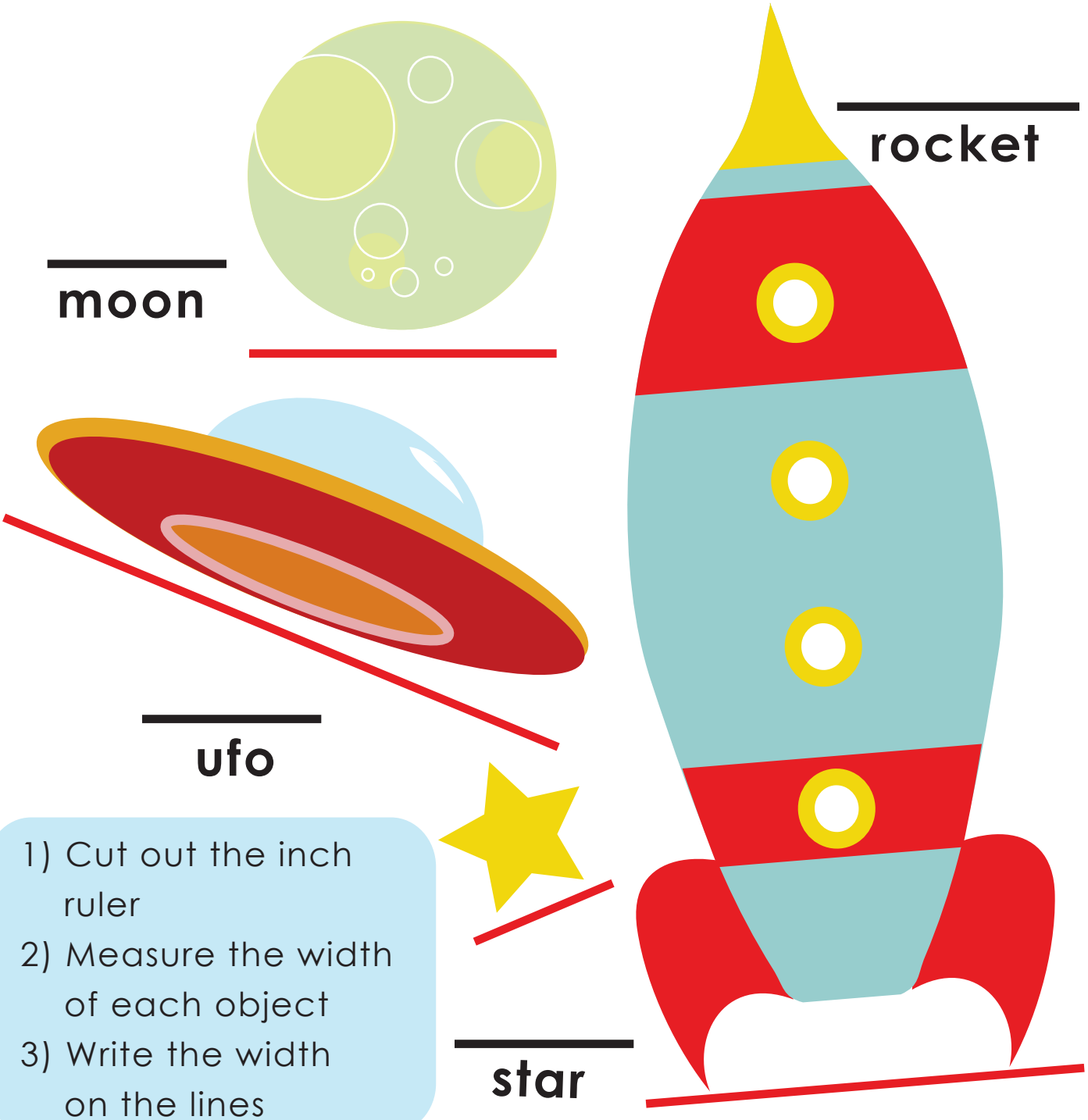

1)

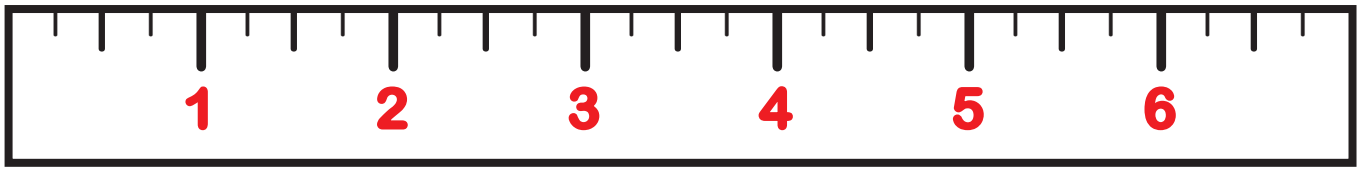

Cut out the inch ruler
2) Measure the width of each object
3) Write the width on the lines

education.com Copyright © 2011-2012 by Education.com

More worksheets at www.education.com/worksheets

MEASURE

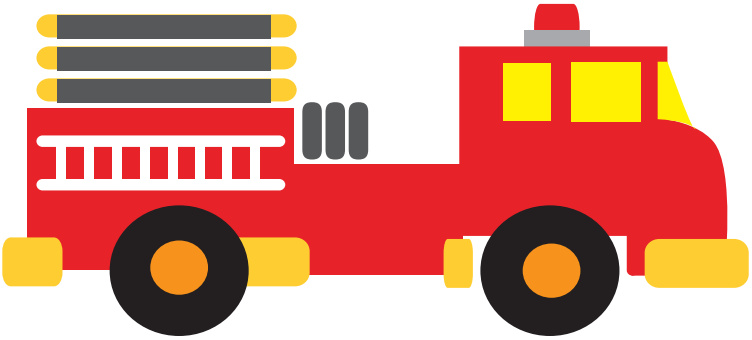

VEHICLES

1) Cut out the inch ruler
2) Measure the length of each object
3) Write the length on the lines

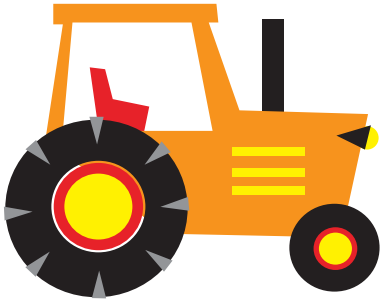

firetruck _____

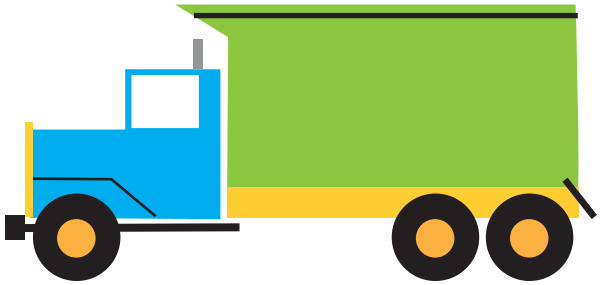

tractor _____

truck _____

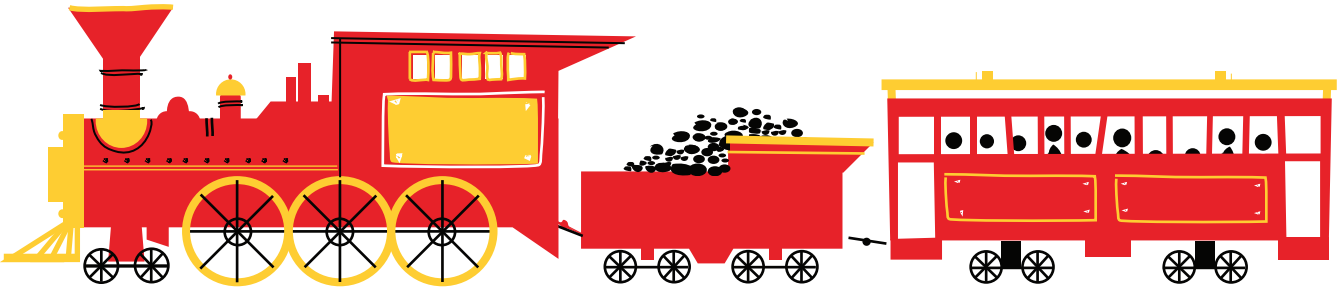

train _____

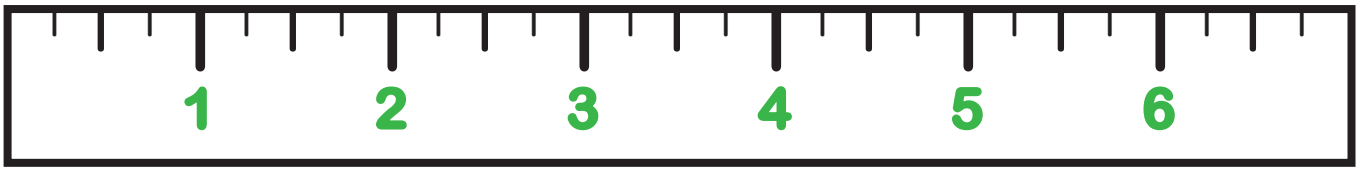

education.com Copyright © 2011-2012 by Education.com

Graph It!

What Color is Your Hair?

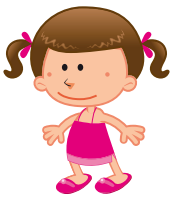

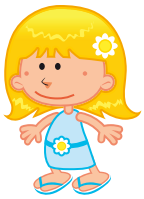

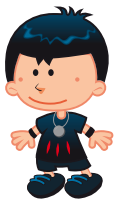

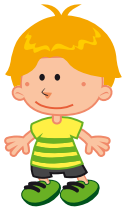

Ask your friends and family what color their hair is, then write their names in the columns below.

	Brown	Blonde	Black	Red / Other
5				
4				
3				
2				
1				

education.com Copyright © 2010-2011 by Education.com

COMPARE WEIGHTS

Number the objects from lightest to heaviest.

ACORN

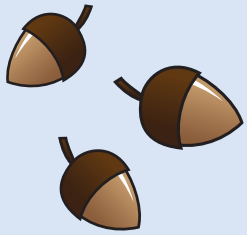

SWAN

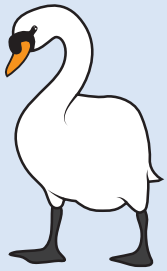

BISON

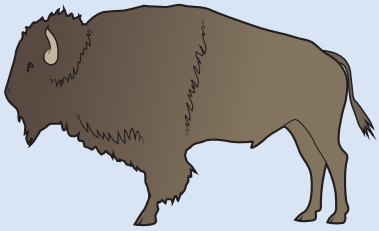

_____ _____ _____

NARWHAL

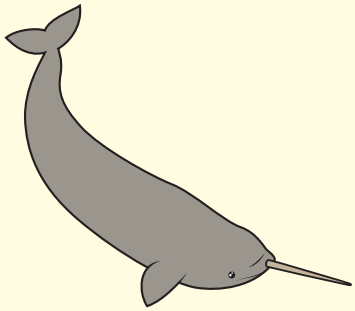

WOODPECKER

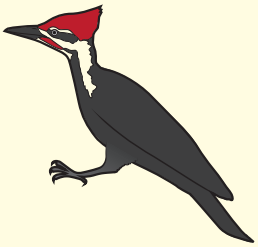

DRAGONFLY

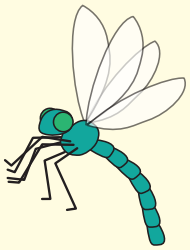

_____ _____ _____

BELUGA

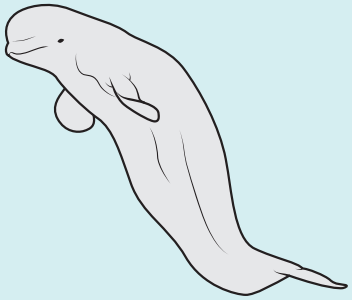

LIZARD

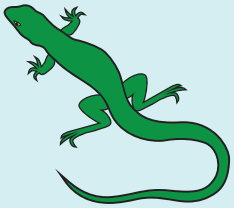

EAGLE

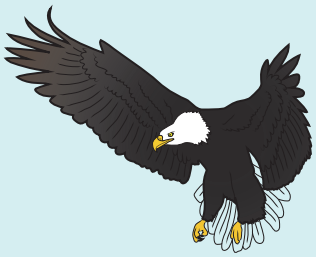

_____ _____ _____

education.com Copyright ©2012-2013 by Education.com

More worksheets at www.education.com/worksheets

WHICH SHARK IS THE LONGEST?

Number each shark from longest to shortest.

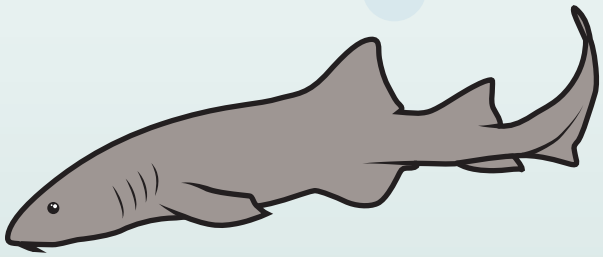

NURSE SHARK _____

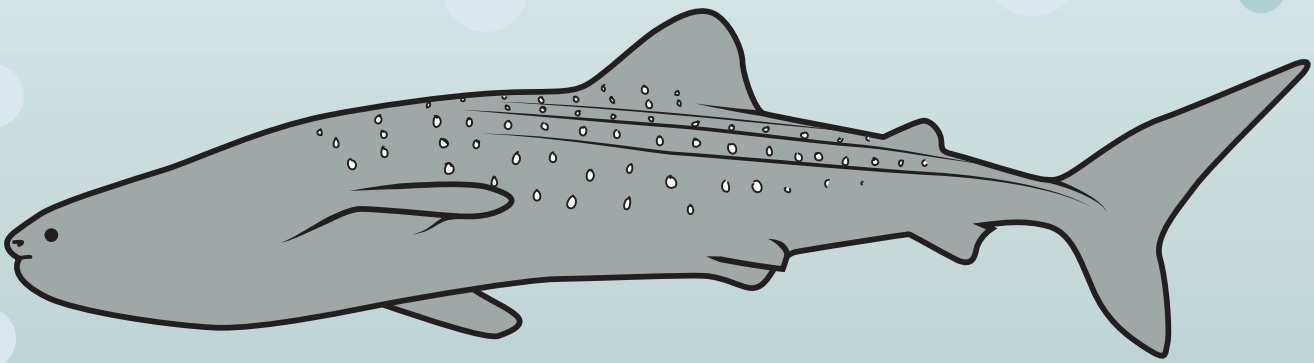

WHALE SHARK _____

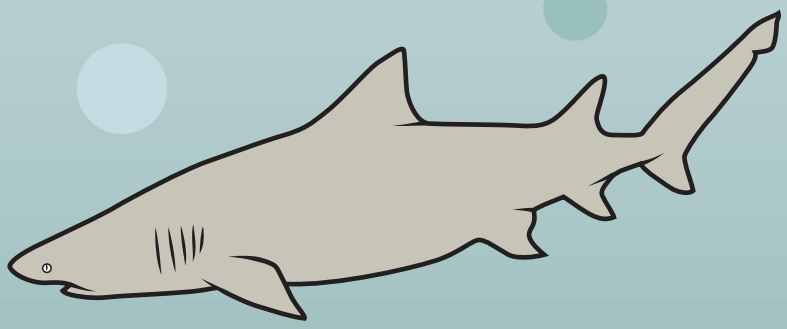

LEMON SHARK _____

education.com Copyright © 2012-2013 by Education.com

Graph It!

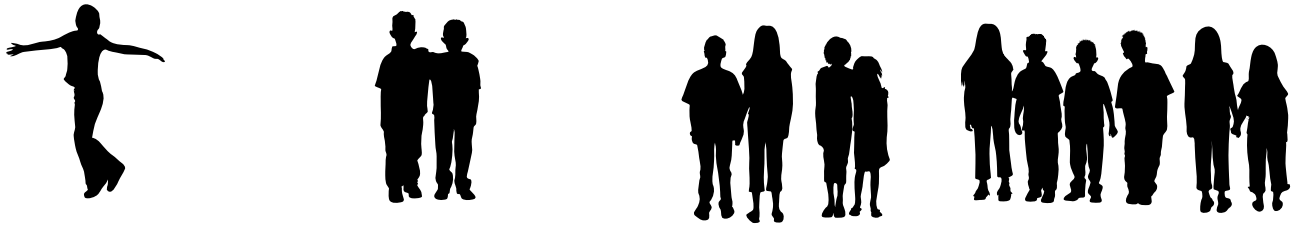

How Many Siblings Do You Have?

Ask your friends and family how many siblings they have then write their names in the columns below.

	none	1-2	3-4	5 or more
5				
4				
3				
2				
1				

education.com Copyright © 2010-2011 by Education.com

COMPARE SIZES

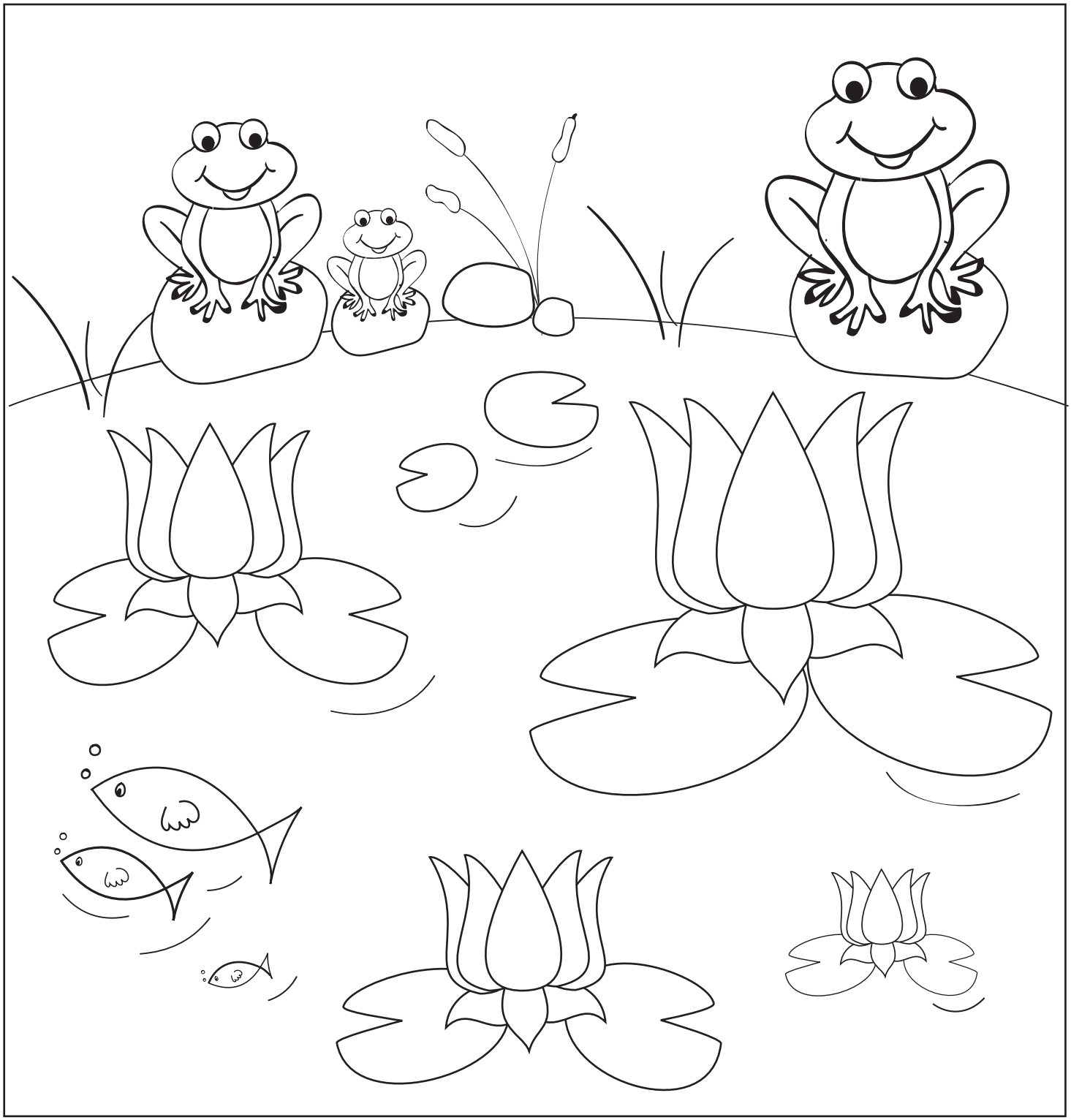

Small Medium **Large**

Color the large lotus pink, small frog green and the medium fish blue.

Copyright 2011-2012 Education.com

created by: education.com
www.education.com/worksheets

Let's Compare!

Please look at the pictures.
Then circle the correct answer.

Example:

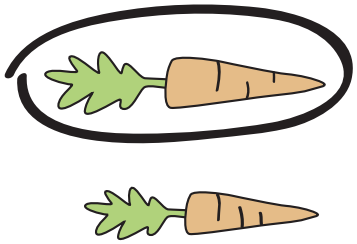

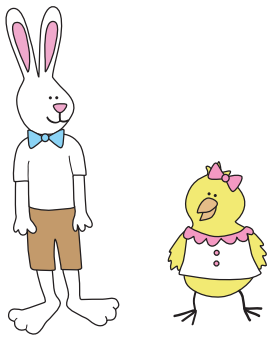

Which carrot is **longer**?

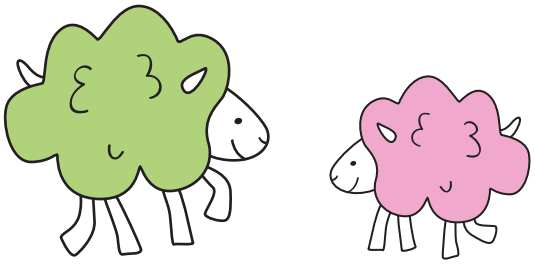

Who is **shorter**?

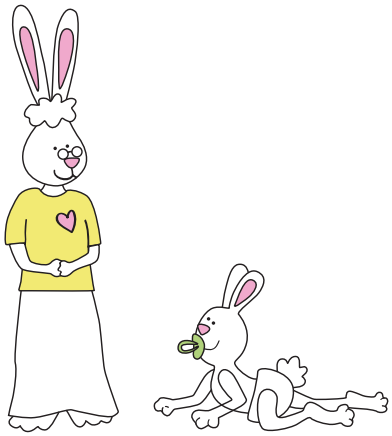

Who is **bigger**?

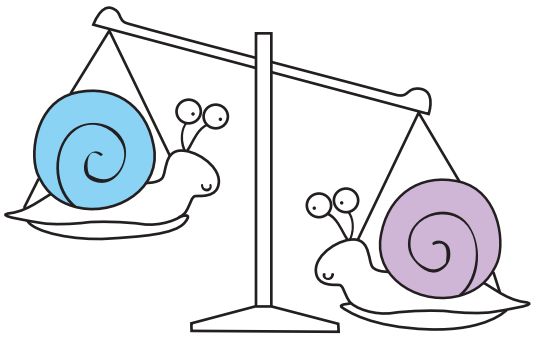

Who is **older**?

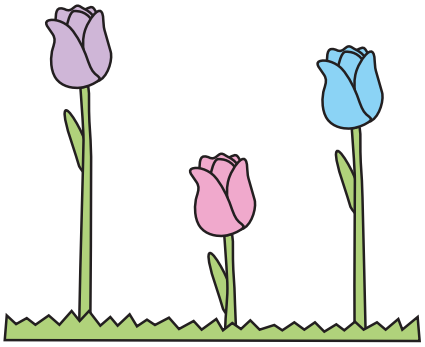

Who is **heavier**?

Which flower is the **shortest**?

education.com Copyright © 2011-2012 by Education.com

Graph It!

What is Your Favorite Holiday?

Ask your friends and family what their favorite holiday is, then write their names in the columns below.

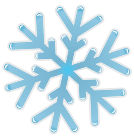

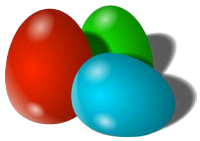

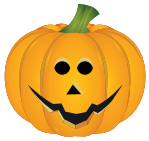

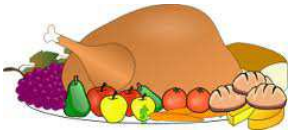

	Christmas / Hanukkah	Easter	Halloween	Thanksgiving
5				
4				
3				
2				
1				

education.com Copyright © 2010-2011 by Education.com

Great job!

_____

is an Education.com math superstar

education.com