2-D and 3-D Shapes

2nd GRADE

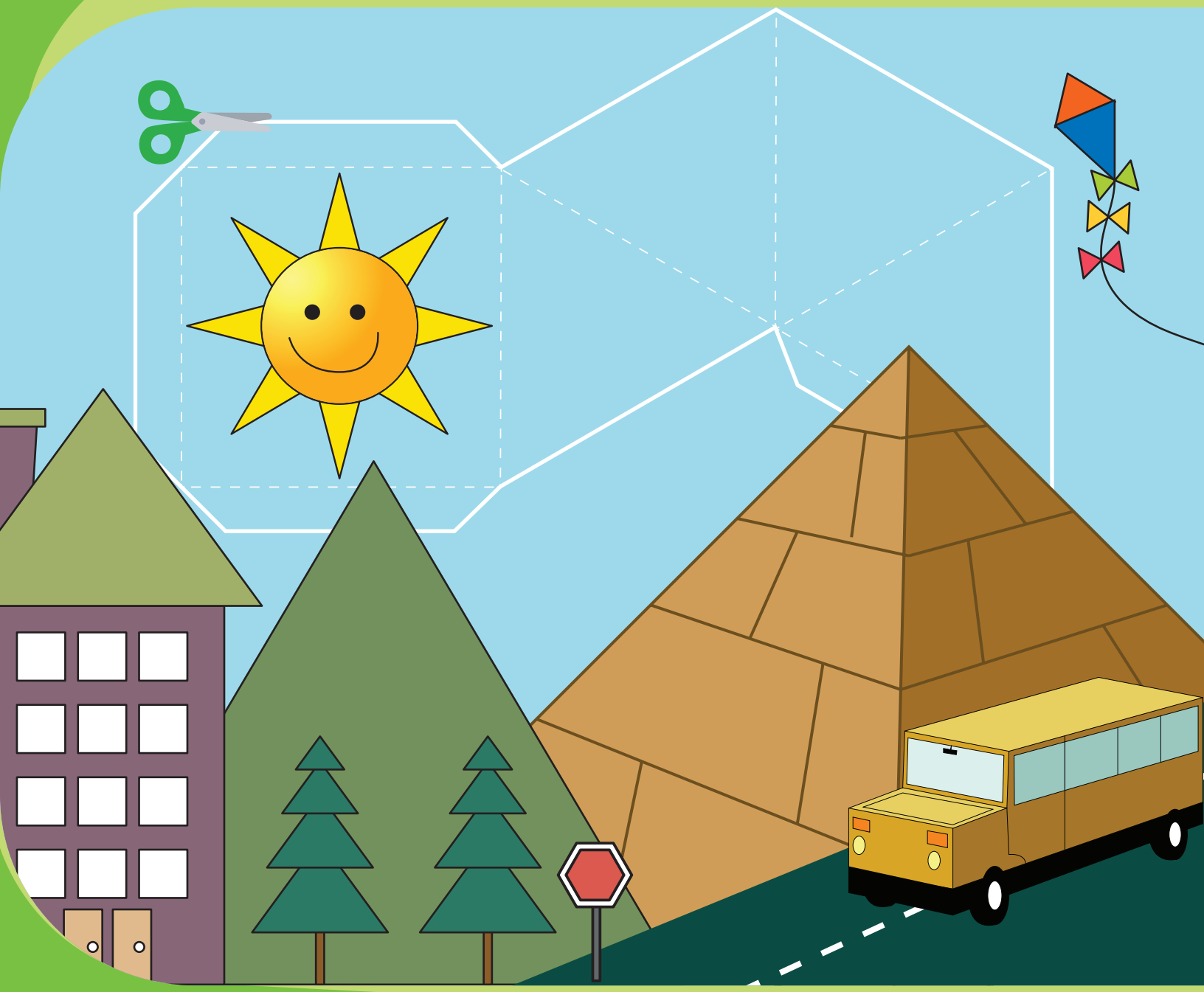

education.com

Table of Contents

2-D and 3-D Shapes

Plane Figures
2-Dimensional Shapes
Name That Shape #1
Name That Shape #2
Sphere to Apple
Triangle to Pyramid
Prism to Bus
Jack-in-the-Box
Ice Cream Cone
The Cylinder
3-D Shapes
Shapes Within Shapes
Math Models: Cube
Math Models: Triangular Prism
Math Models: Rectangular Prism
Math Models: Triangle Pyramid
Math Models: Pyramid
Math Models: Cone
3-D Art

Certificate of Completion

Want more workbooks? Join Education.com Plus to save time and money.
http://www.education.com/education-plus/

Copyright © 2013 Education.com. All Rights Reserved

Plane Geometry

Plane Figures

Plane geometry is about shapes like lines, circles, and triangles. Plane figures are made up of a set of sides or curved segments. These are called edges of the figure. The rectangle, the triangle, the square, the hexagon, and the circle are just a few plane figures. Color the picture below using the same color for each shape.

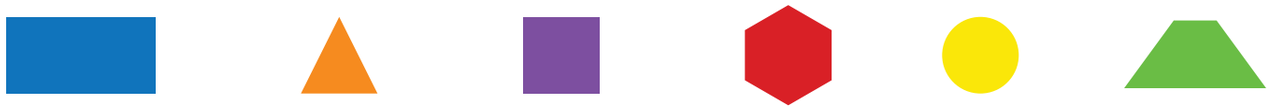

rectangle triangle square hexagon circle trapezoid

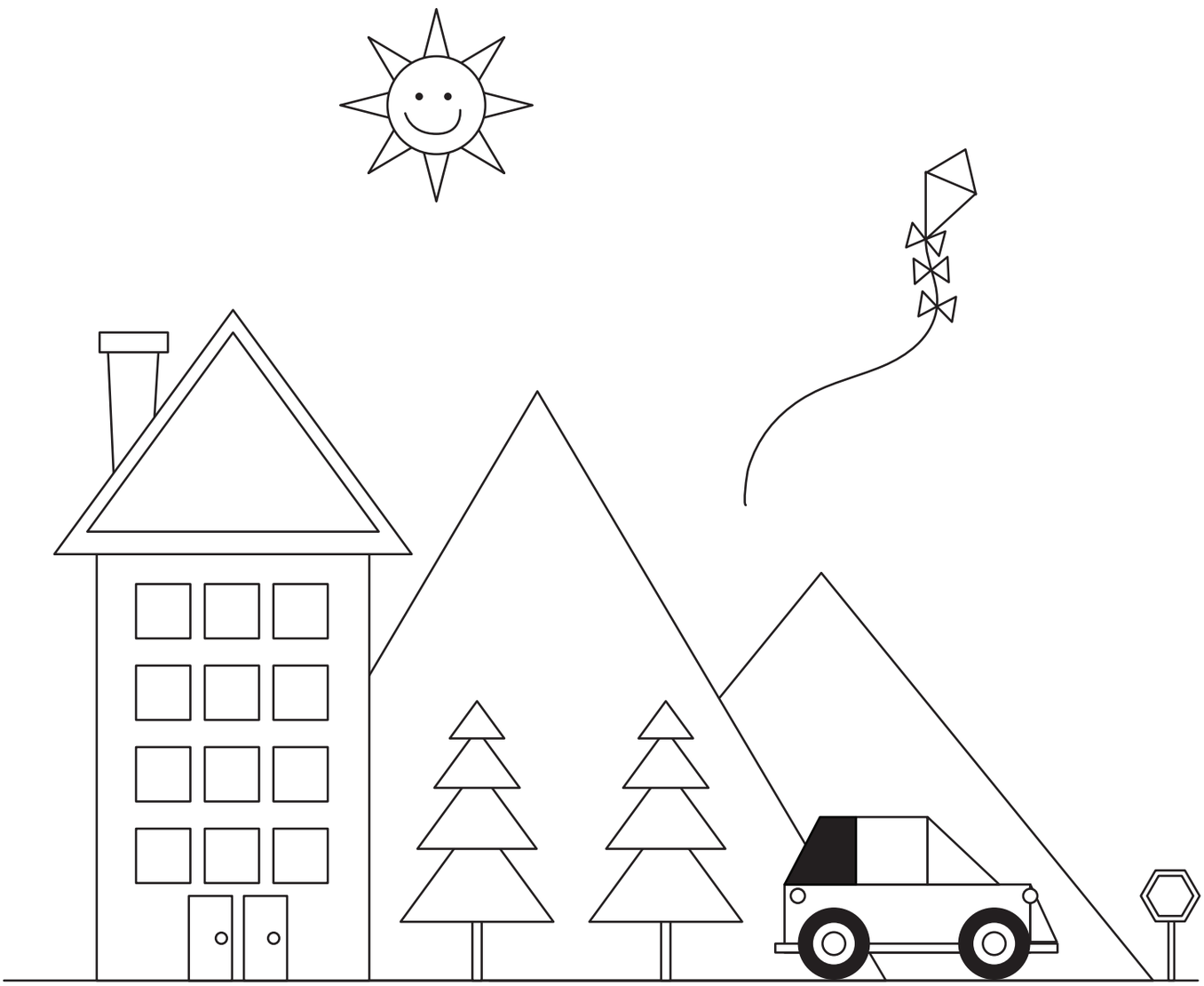

education.com Copyright © 2013-2014 by Education.com

Plane Geometry

2-Dimensional Shapes

In plane geometry, shapes are made up of a set of sides or curved segments; these are the edges of a shape. A vertex (plural: vertices) is a point where two or more straight lines meet, like a corner. An edge is a line segment that joins two vertices. Draw or label each shape, and write how many edges and vertices it has.

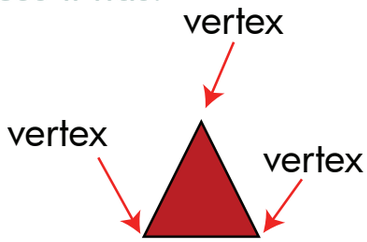

This triangle has 3 vertices.

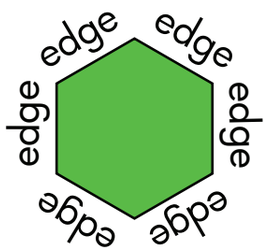

This hexagon has 6 edges.

Shape	Name	Number of Edges	Number of Vertices
	circle	0 or undefined/infinite	0 or undefined/infinite
	kite		
	rectangle		
		4 (same size)	4
	triangle		
	hexagon		

education.com Copyright © 2013-2014 by Education.com

Plane Geometry

Name That Shape

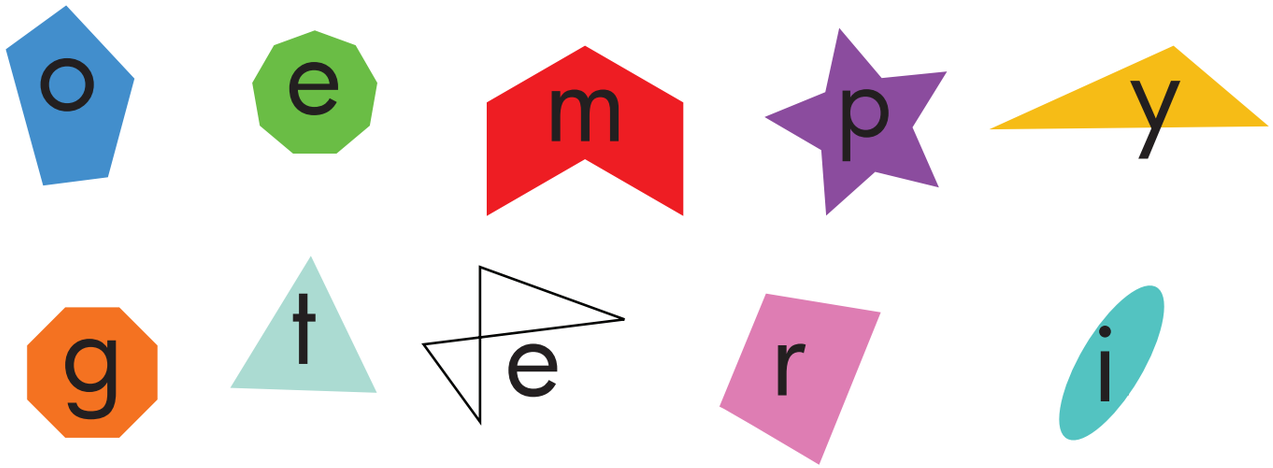

Match each clue to the correct shape. Then take each letter inside the shape and write it in order to spell out the answer to the riddle.

This shape is called an *octagon*. It has 8 sides and is used for stop signs.

This shape is called a *nonagon* and has 9 sides.

This shape is called an *irregular pentagon* because the sides are not the same size.

This hexagon has one *vertice concave* or has a "cave" in it.

When two sides cross over, you call it a "complex" quadrilateral.

This triangle is an *acute triangle* because all of its angles are less than 90°.

Any four-sided shape is a quadrilateral.

This triangle is an *obtuse triangle* because one of its angles is greater than 90°.

What kind of tree does a math teacher climb?

___ ___ ___ ___ ___ ___ ___ ___

education.com Copyright © 2013-2014 by Education.com

Plane Geometry

Name That Shape

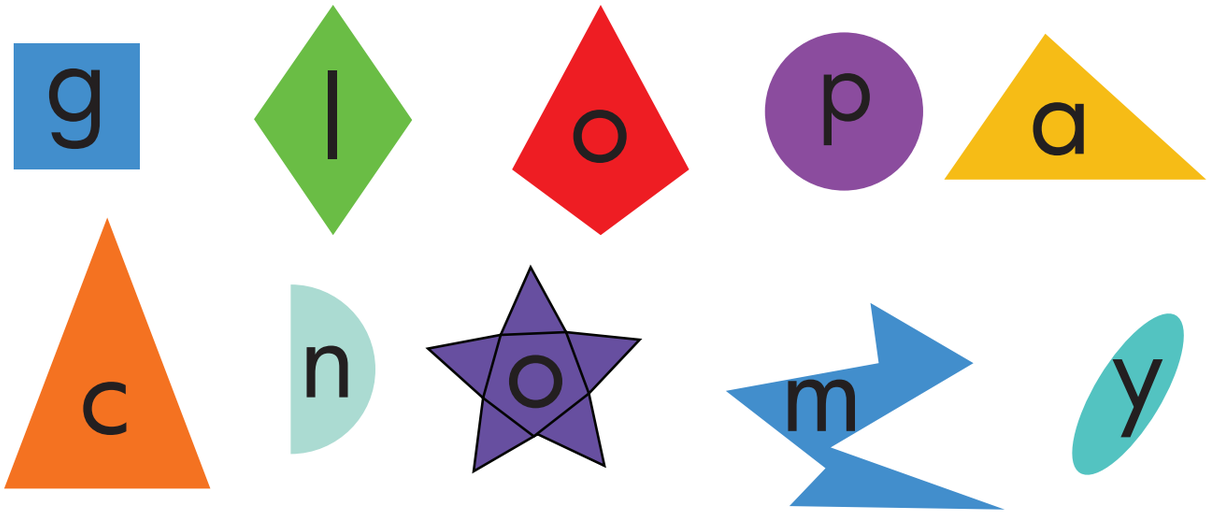

Match each clue to the correct shape. Then take each letter inside the shape and write it in order to spell out the answer to the riddle.

The 3-D version of this shape is called a *sphere*.

This shape is made out of a pentagon and is called a *pentagram*.

This shape has 4 equal sides and is called a *rhombus*.

This shape looks like a squashed circle and is called an *ellipse*.

This shape has 4 right angles.

This shape is called a *kite* and has 2 pairs of equal adjacent sides.

This shape has 2 vertices and is called a *semicircle*.

What do you say when you see an empty parrot cage?

___ ___ ___ ___ ___ ___ ___

education.com Copyright © 2013-2014 by Education.com

Plane Geometry

Name That Shape

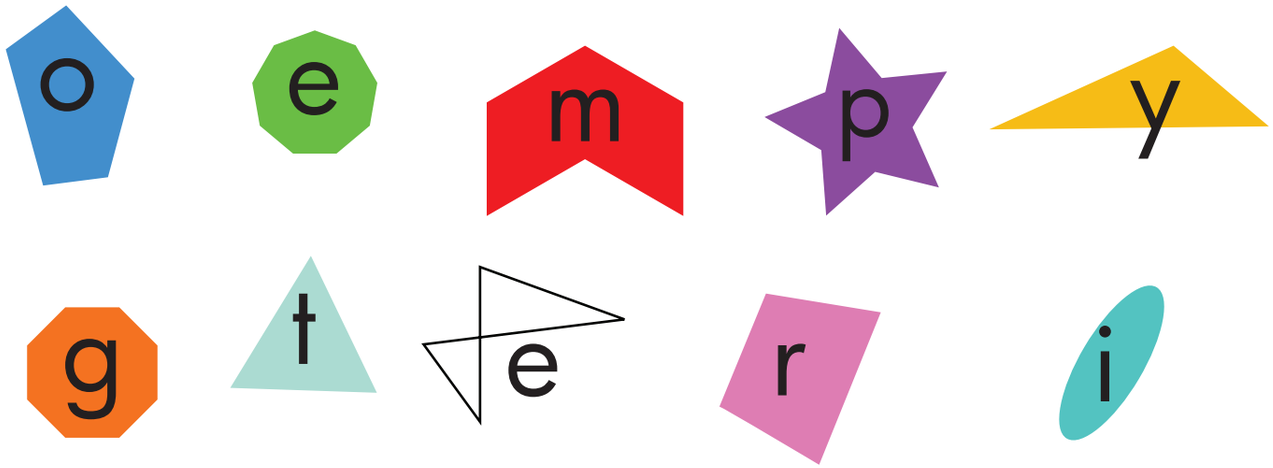

Match each clue to the correct shape. Then take each letter inside the shape and write it in order to spell out the answer to the riddle.

This shape is called an *octagon*. It has 8 sides and is used for stop signs.

This shape is called a *nonagon* and has 9 sides.

This shape is called an *irregular pentagon* because the sides are not the same size.

This hexagon has one *vertice concave* or has a "cave" in it.

When two sides cross over, you call it a "complex" quadrilateral.

This triangle is an *acute triangle* because all of its angles are less than 90°.

Any four-sided shape is a quadrilateral.

This triangle is an *obtuse triangle* because one of its angles is greater than 90°.

What kind of tree does a math teacher climb?

___ ___ ___ ___ ___ ___ ___ ___

education.com Copyright © 2013-2014 by Education.com

Solid Geometry

Sphere To Apple

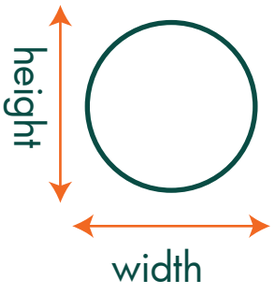

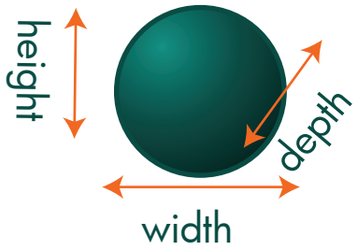

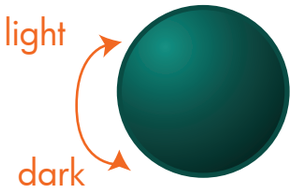

Every 3-D shape has three dimensions: width, depth and height. For example, compare the circle and the sphere. A sphere has *depth*, which a 2-D circle does not have. Let's use this knowledge to draw a 3-D apple.

Shading (effect of light): goes from light (presence of light) to dark (absence of light).

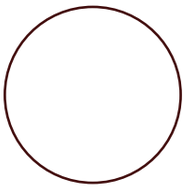 Let's start with a circle.	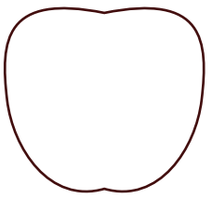 Now change the circle so it has an apple-like shape.	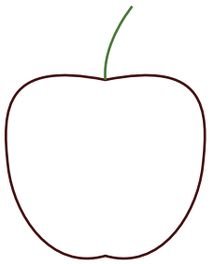 Draw a small curve for one side of the stem.	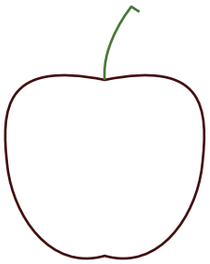 Add the top of the stem.
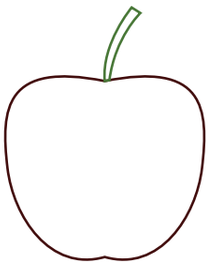 Add the other side to form the stem.	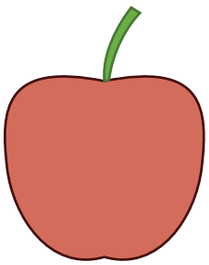 Color the apple red and add green to the stem.	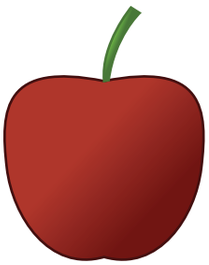 Add a darker red to the bottom of the apple and dark green to the stem.	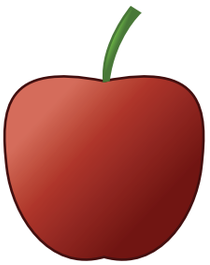 Add a lighter red at the top, and softly blur one color into another.

education.com Copyright © 2013-2014 by Education.com

Solid Geometry

Triangle To Pyramid

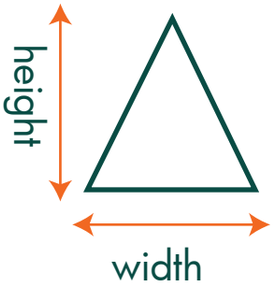

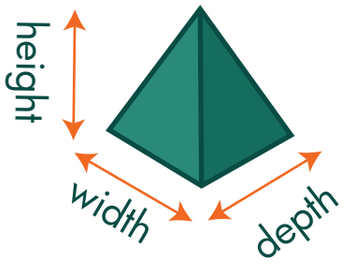

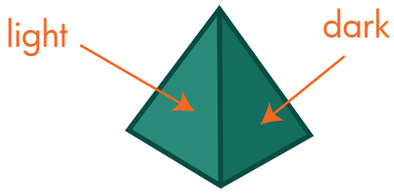

Solid geometry is the study of 3-D shapes. For example, compare the triangle to the pyramid. A pyramid has an extra dimension called *depth*. Let's turn a triangle into a pyramid.

Shading (effect of light): goes from light (presence of light) to dark (absence of light).

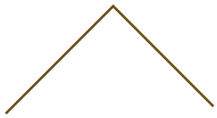 Let's start with the top sides of a triangle.	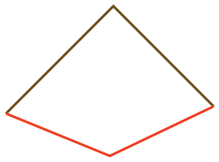 Add an upside-down triangle to the bottom.	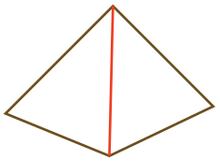 Add a line to form the two sides of the pyramid.	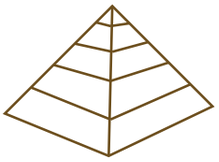 Divide the sides of the pyramid with lines to form the bricks.
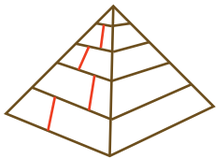 Draw lines to make the various bricks of the pyramid.	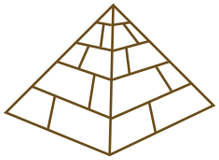 Make the bricks for the other side.	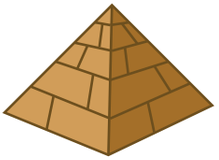 Add a lighter sand color and a darker sand color to the sides of the pyramid.	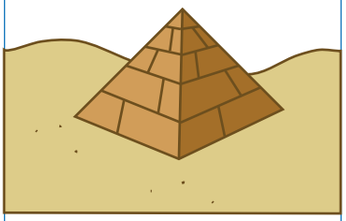 Add some hills and use dots to add texture to the sand.

education.com Copyright © 2013-2014 by Education.com

Solid Geometry

Prism To Bus

A prism is a polyhedron. That means that the cross-section will be a polygon (a straight-edged figure), so all sides will be flat!

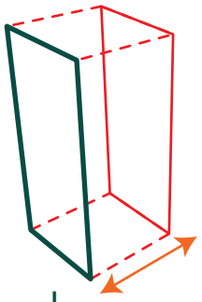

Draw a shape and extend it out.

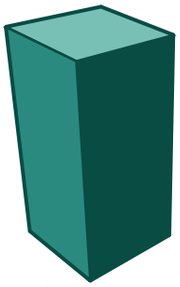

This is a rectangular prism.

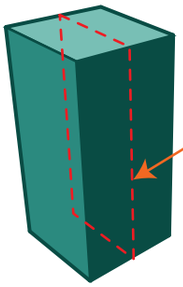

This cross-section will always be a rectangle.

A slice from this is called a cross-section.

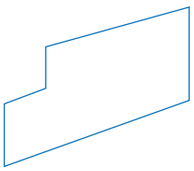

Let's start with a six-sided polygon shaped like a bus.

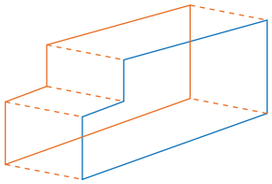

Extend the shape to form a 3-D bus.

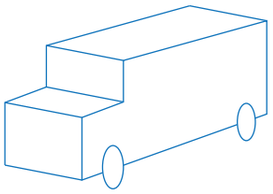

Erase some of the lines that we don't need and add wheels.

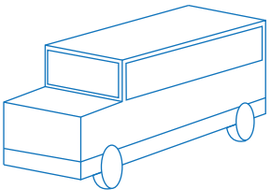

Add rectangles for windows, extend the wheels, and add a line to form the bumper.

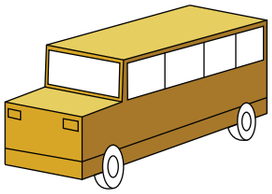

Let's shade in the side, front and top with lighter to darker yellows.

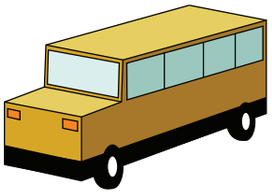

Color in the windows, lights and bumper of the bus.

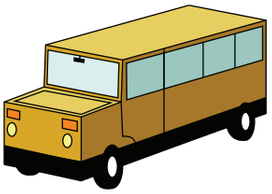

It's time to have fun and add more details to the bus.

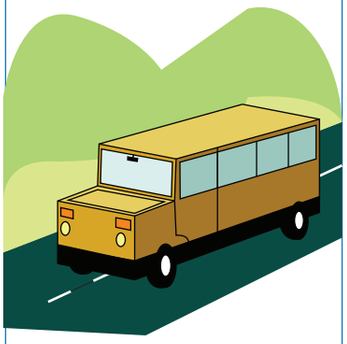

Add some hills and a road, and you are done!

education.com Copyright © 2013-2014 by Education.com

Solid Geometry

Jack-In-The-Box

By combining simple shapes, we can create complex drawings. Let's draw a jack-in-the-box toy!

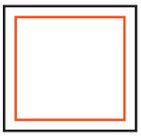

Start with a square and add a smaller square inside.

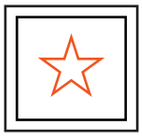

Now add a star in the middle to decorate it.

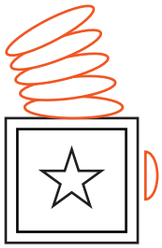

Draw the some ellipses and a half circle for the lever.

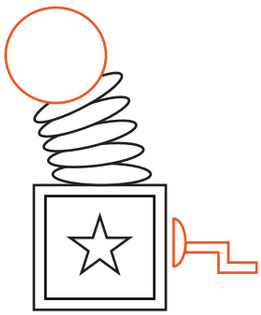

Add a circle for the head and a zigzag shape for the lever.

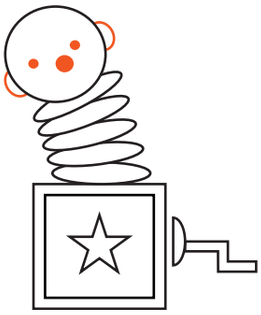

Now add circles for the face and half-circles for the ears.

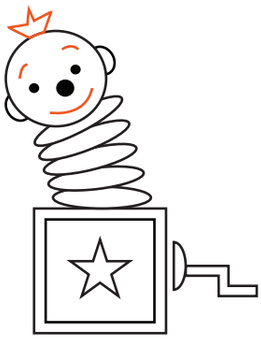

Add curves for the eyebrows and a puff of hair.

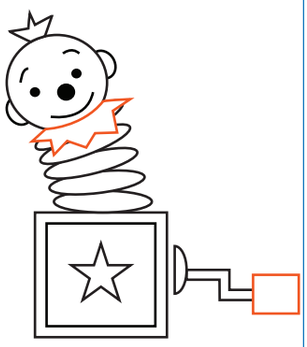

Let's add the handle and a decoration below the neck.

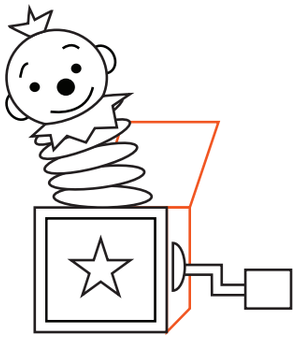

Now extend the box and add the cover.

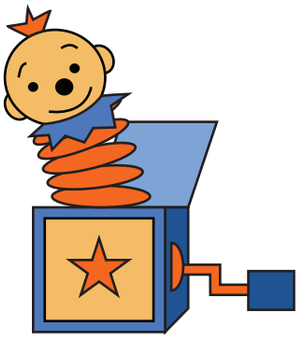

Add some colors!

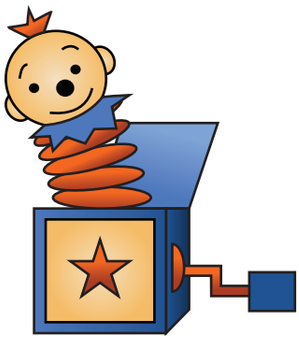

Use darker colors and lighter colors to shade him.

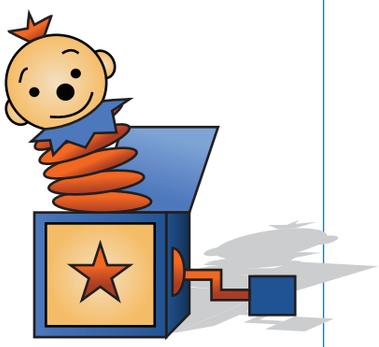

Then add a little shadow.

Great job! You are done!

education.com Copyright © 2013-2014 by Education.com

Solid Geometry

Ice Cream Cone

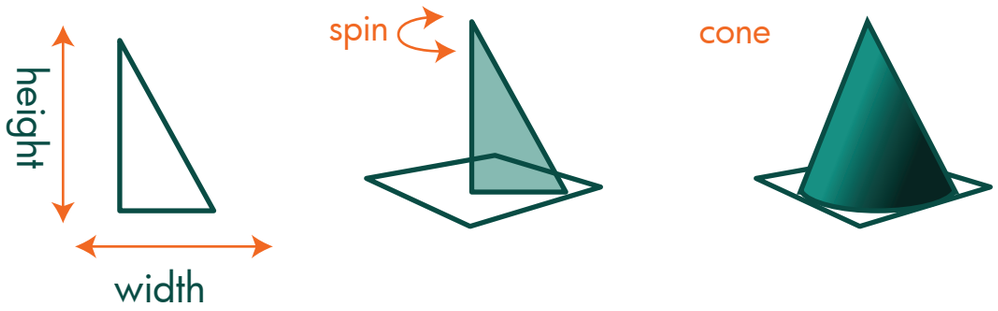

The cone is another 3-D solid. It is made by spinning a right-angled triangle. The cone can be used to draw many things. Let's draw an ice cream cone!

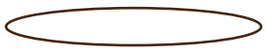 First, start with a ellipse.	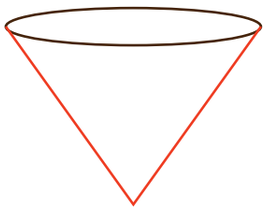 Now draw an upside-down triangle.	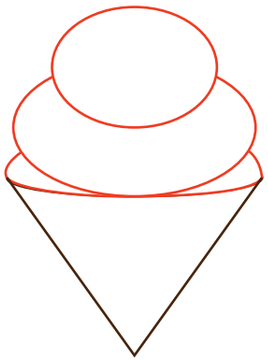 Add some circles for the ice cream.	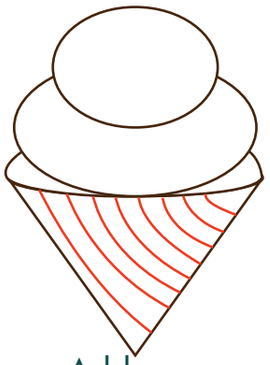 Add some parallel curves to the ice cream cone.
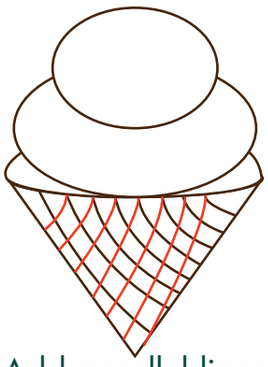 Add parallel lines going in the opposite direction.	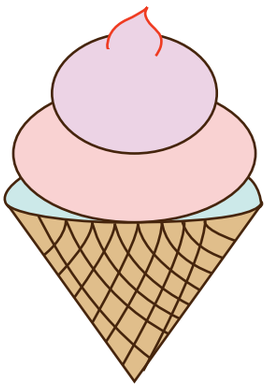 Add some color and a rounded triangle.	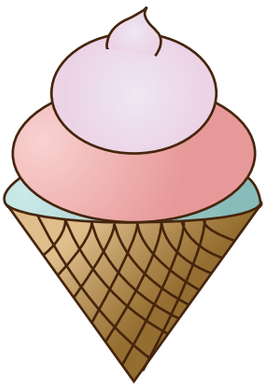 Now shade with darker colors.	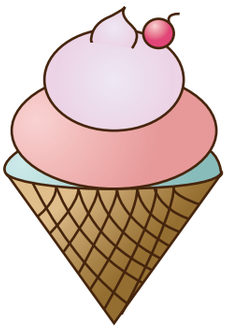 Finally, add a cherry on top!

education.com Copyright © 2013-2014 by Education.com

Solid Geometry

The Cylinder

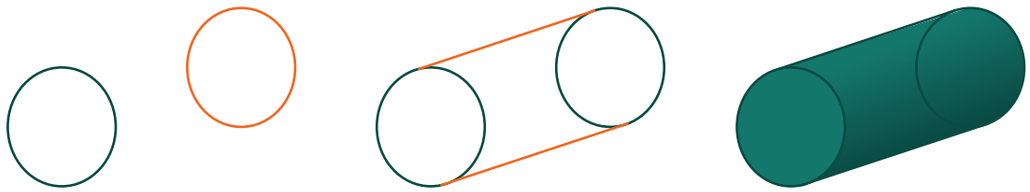

The cylinder is another 3-D solid. It is made by drawing an ellipse (or circle), then adding another ellipse that is farther away, and finally connecting them with 2 lines. The cylinder can be used to draw many things.

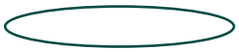 Let's start with an ellipse.	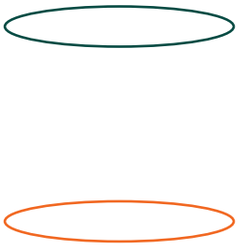 Add another ellipse.	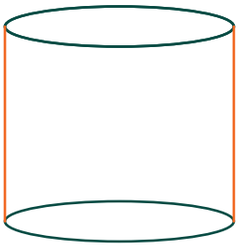 Connect with 2 lines.	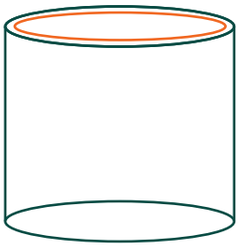 Add another ellipse.
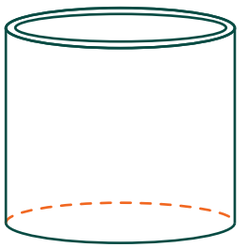 Erase this line.	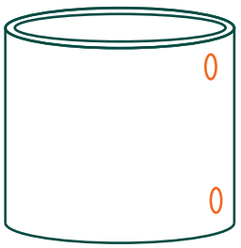 Now draw two tiny ellipses.	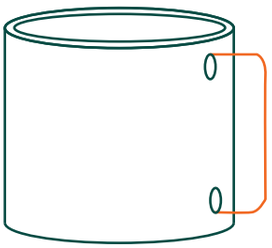 Connect the ellipses with a curved line.	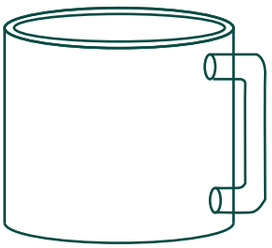 Add another curved line for a handle.
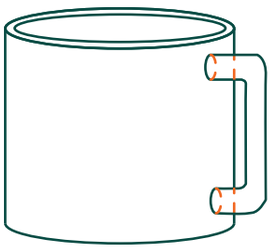 Erase these lines.	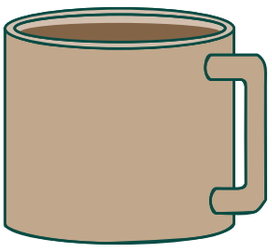 Let's add color.	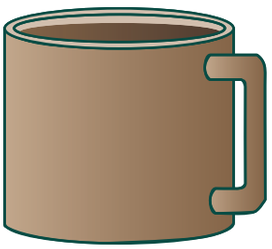 Shade with darker colors.	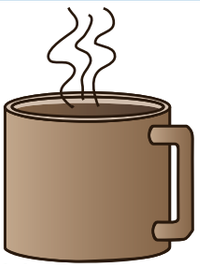 Add some curves to make a hot cup of chocolate.

education.com Copyright © 2013-2014 by Education.com

Solid Geometry

3-D Shapes

Look at the shapes below. Fill out the table by writing the number of faces, edges, and vertices each shape has.

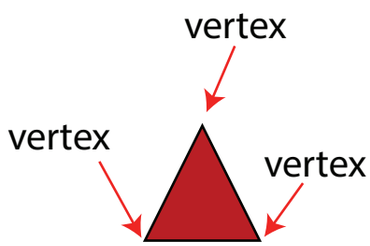

A vertex is a point where two or more straight lines meet. It is a corner.

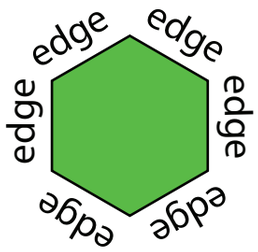

An edge is a line segment that joins two vertices.

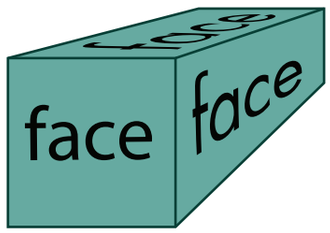

A face is an individual surface. This rectangle has 6 faces. (There are 3 faces you can't see.)

Shape	# of Faces	# of Edges	# of Vertices
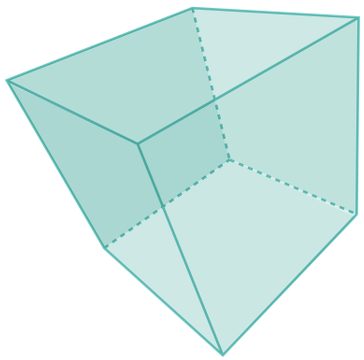 cube			
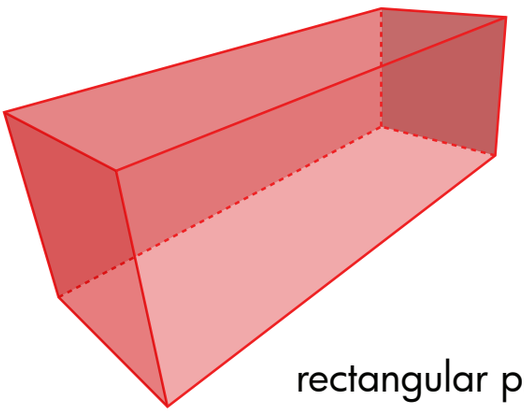 rectangular prism			

education.com Copyright © 2013-2014 by Education.com

Shape	# of Faces	# of Edges	# of Vertices
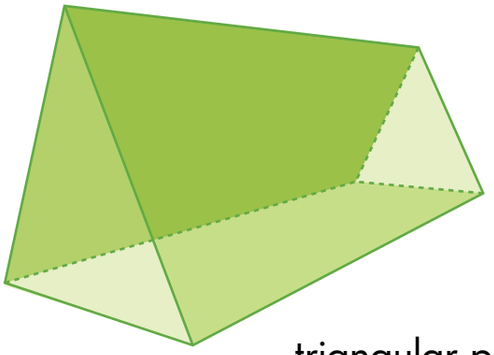 triangular prism			
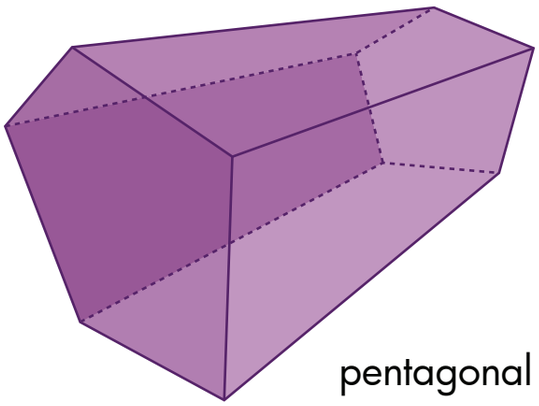 pentagonal prism			
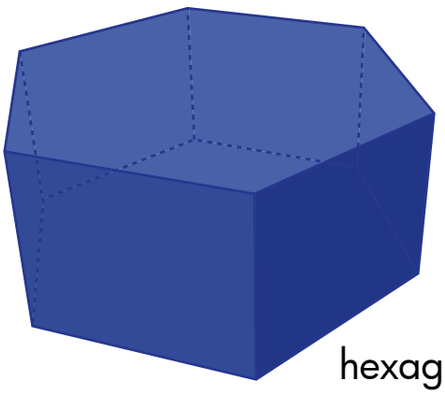 hexagonal prism			
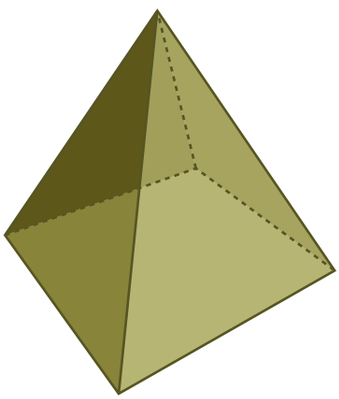 pyramid			

education.com Copyright © 2013-2014 by Education.com

Shape	# of Faces	# of Edges	# of Vertices
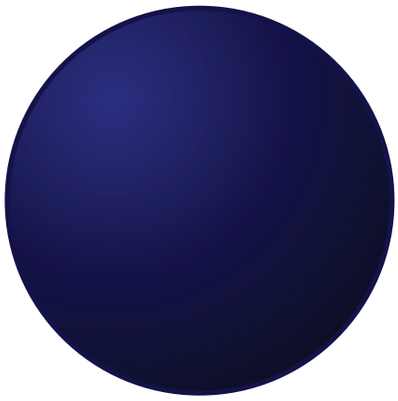 sphere			
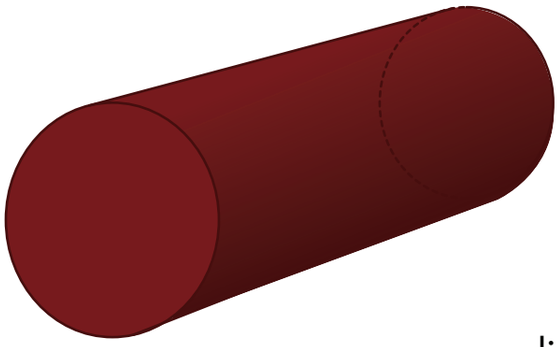 cylinder			
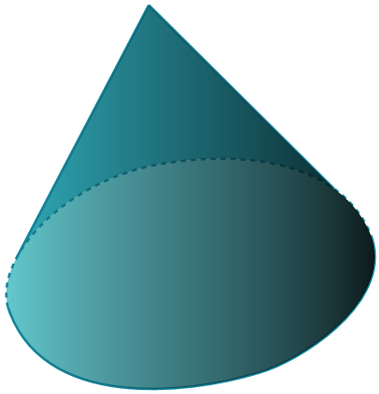 cone			
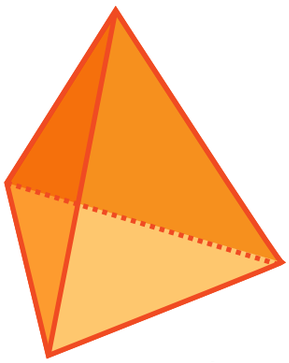 triangular-based pyramid			

education.com Copyright © 2013-2014 by Education.com

Solid Geometry

Shapes Within Shapes

Did you know that many 3-D shapes are made of 2-D shapes? Look at the 3-D shapes below. Write which 2-D shapes, and how many, you can see!

3-D Shape	2-D Shapes
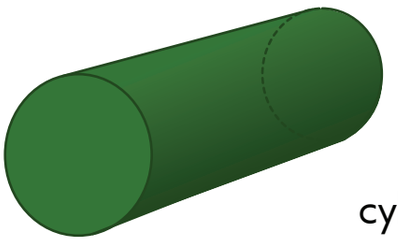 cylinder	
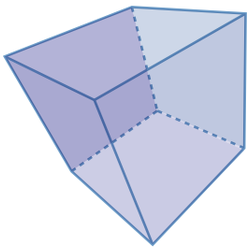 cube	
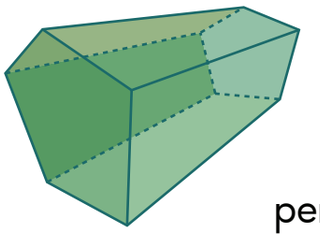 pentagonal prism	
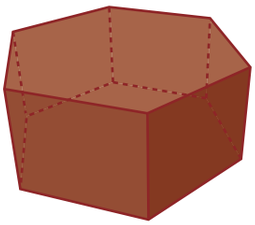 hexagonal prism	
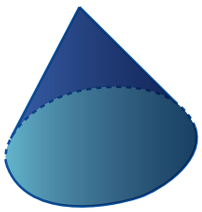 cone	

education.com Copyright © 2013-2014 by Education.com

MATH MODELS CUBE

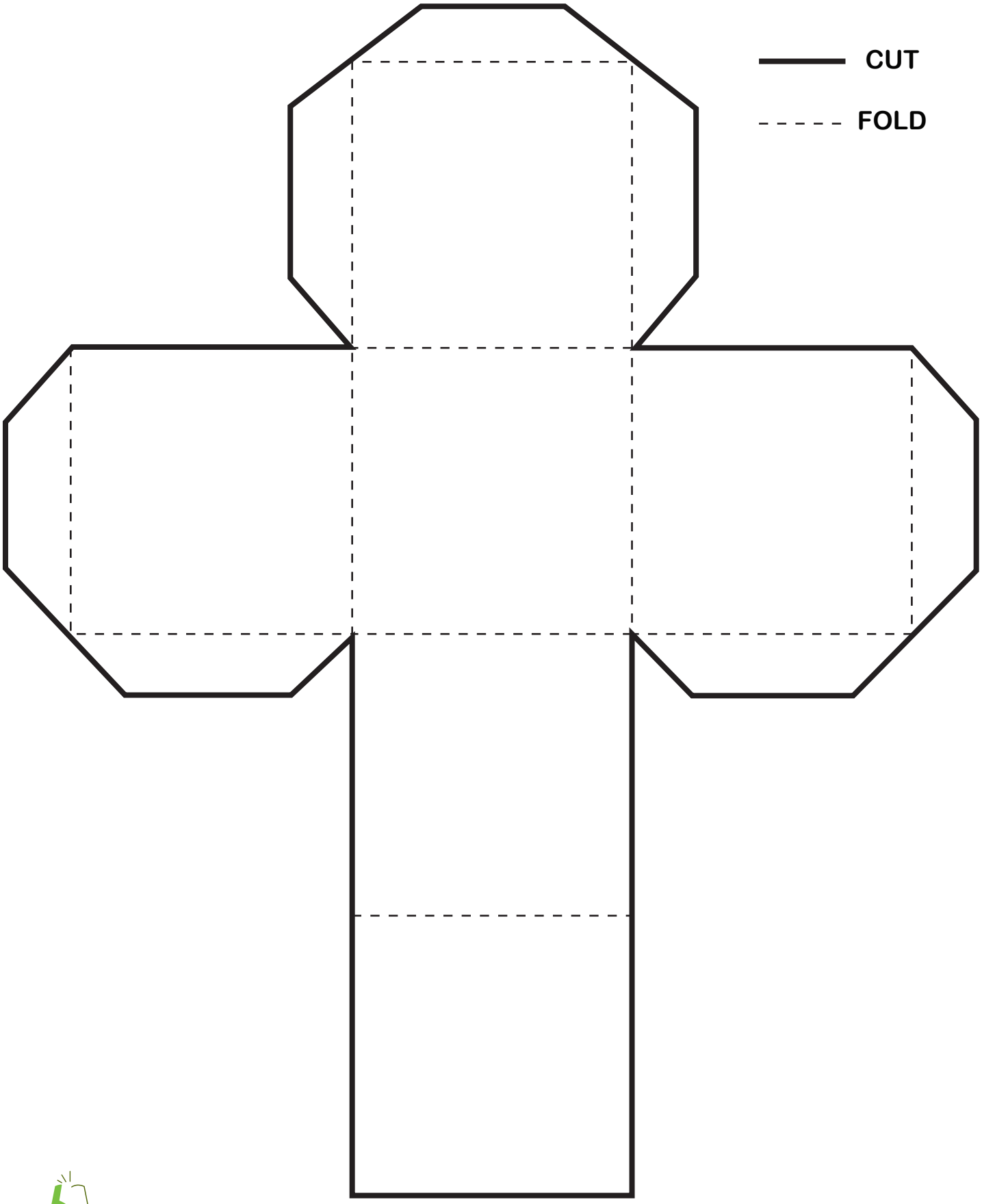

education.com Copyright © 2011-2012 by Education.com

MATH MODELS

TRIANGULAR PRISM

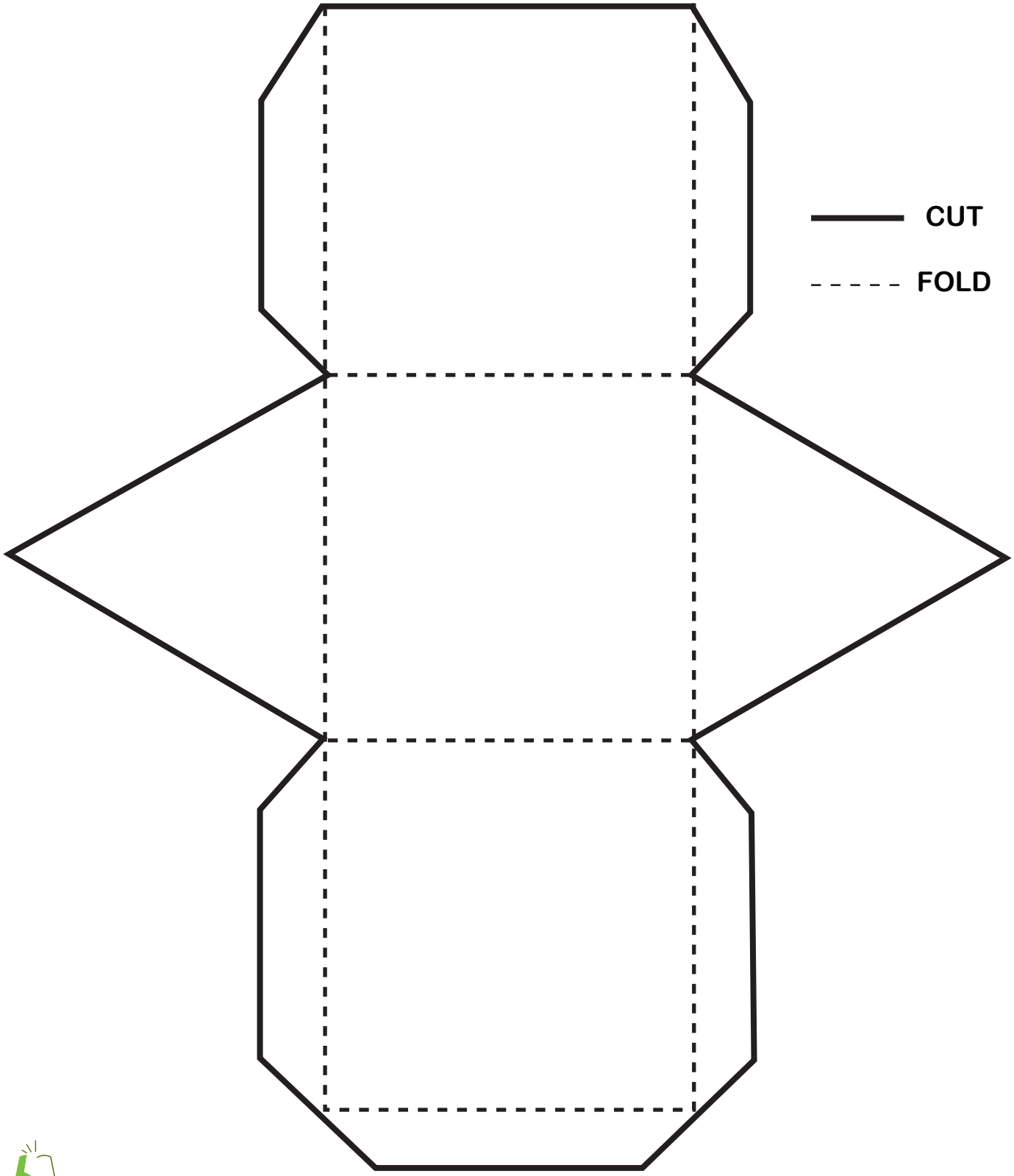

education.com Copyright © 2011-2012 by Education.com

MATH MODELS

RECTANGULAR PRISM

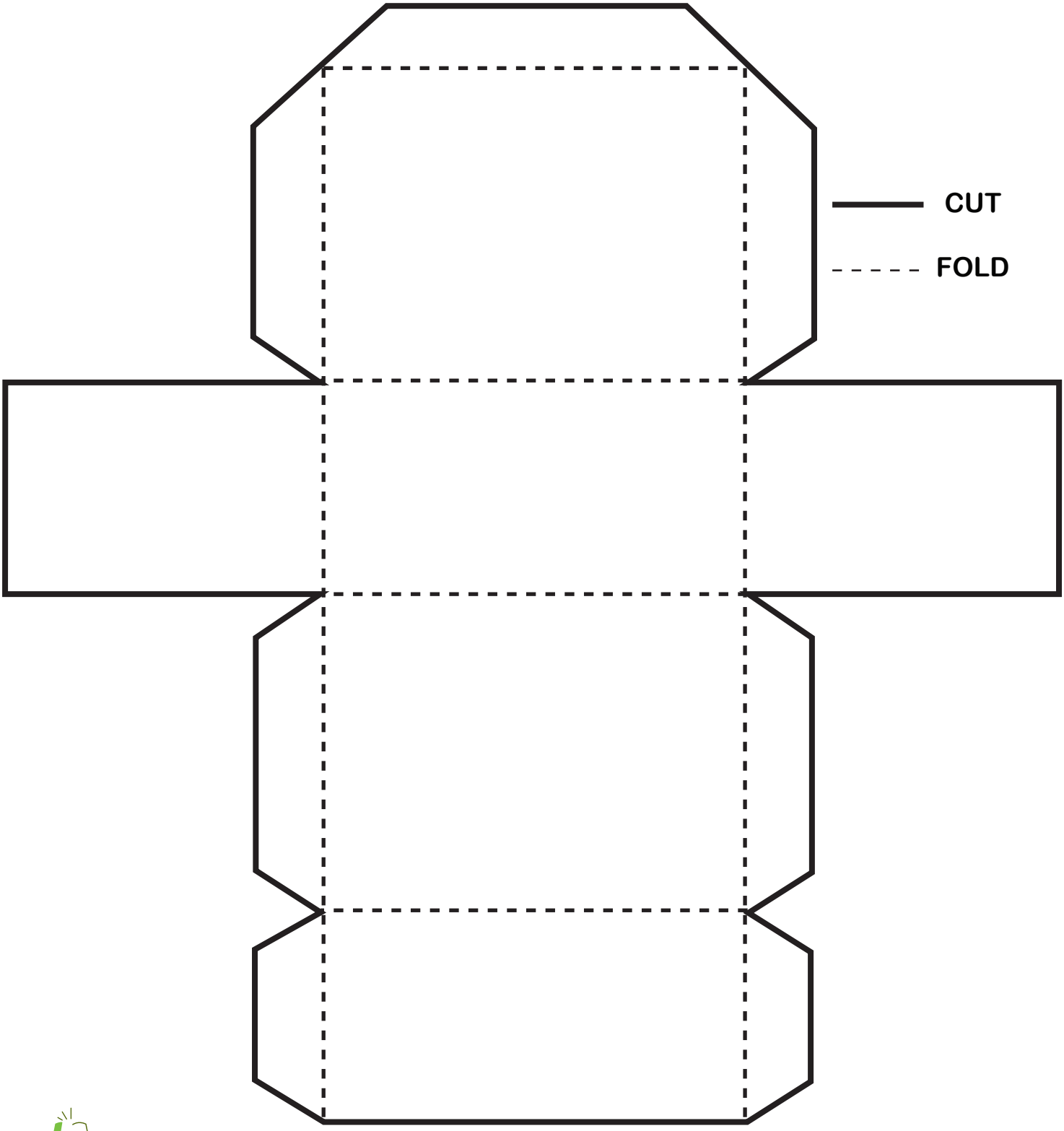

education.com Copyright © 2011-2012 by Education.com

MATH MODELS

TRIANGLE PYRAMID

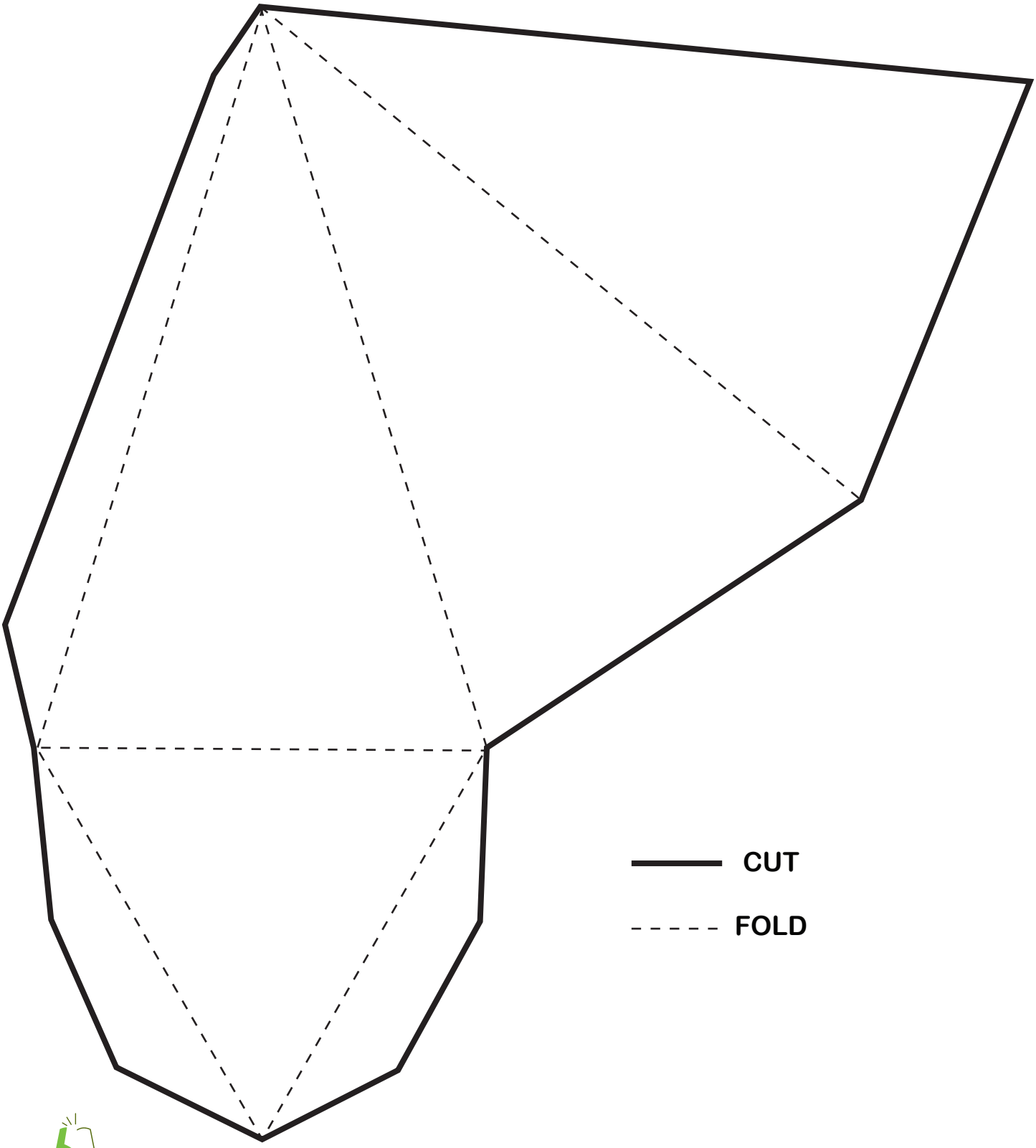

education.com Copyright © 2011-2012 by Education.com

MATH MODELS

PYRAMID

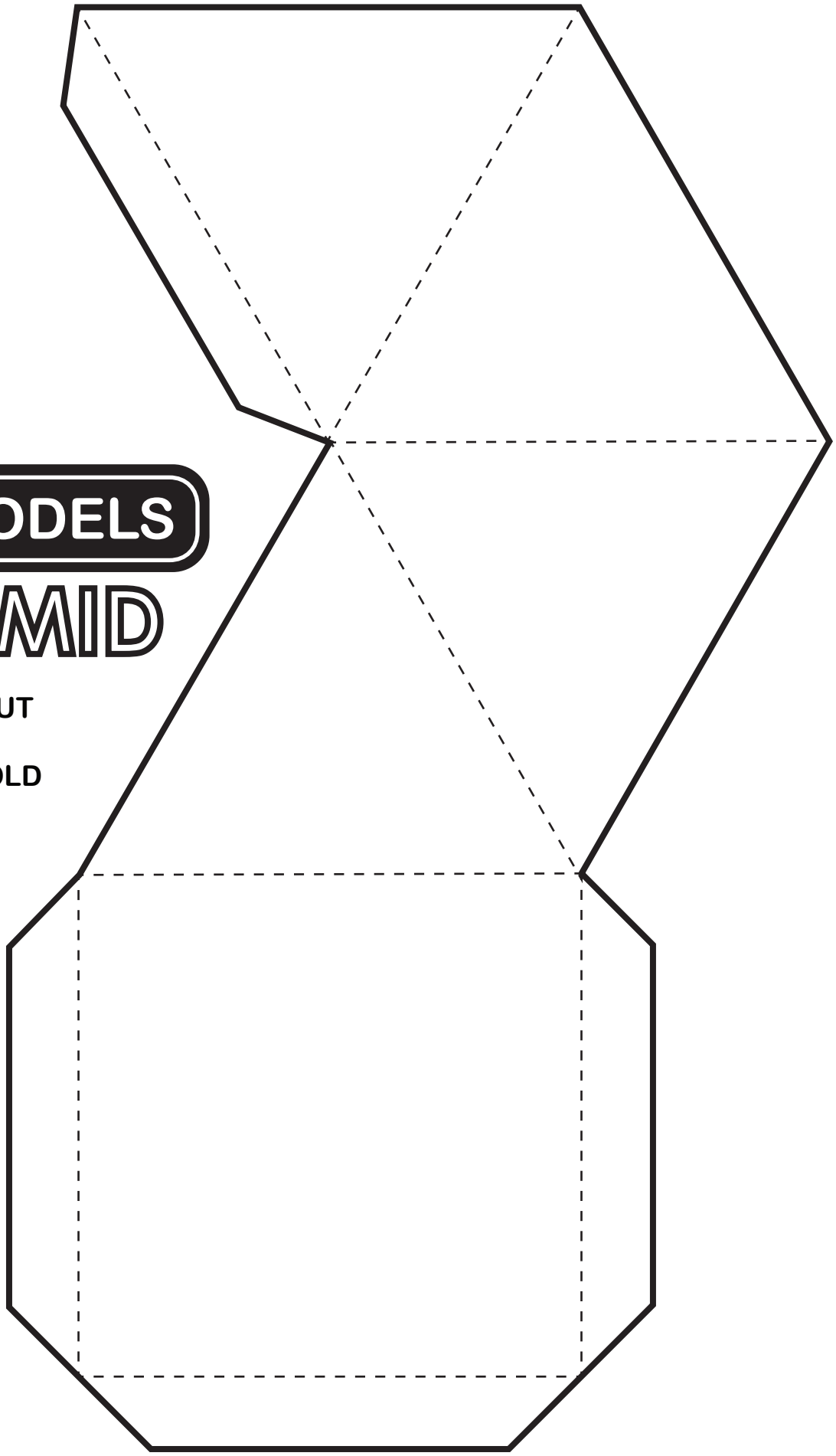

CUT

FOLD

education.com Copyright © 2011-2012 by Education.com

MATH MODELS CONE

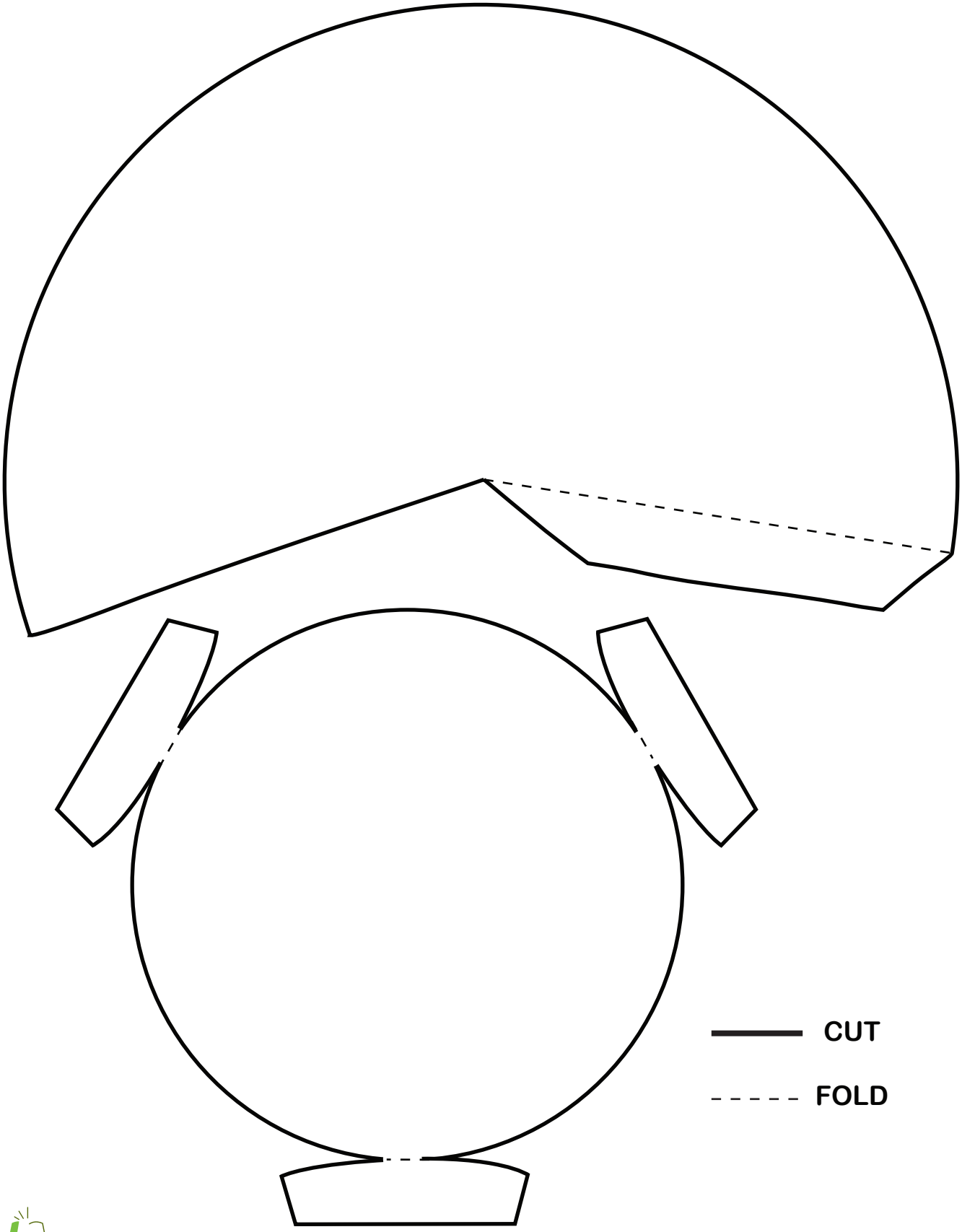

education.com Copyright © 2011-2012 by Education.com

Solid Geometry

3-D Art

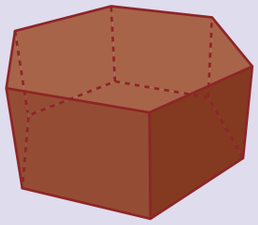

Let's make some 3-D art! Print the hexagonal prism on the next page. Then follow the instructions below to construct your paper prism.

hexagonal prism

1. Color and decorate the shapes in the cut-out.

2. Cut out the entire shape.

3. Fold up along all dotted lines.

4. Glue the flaps to the interior of the shape.

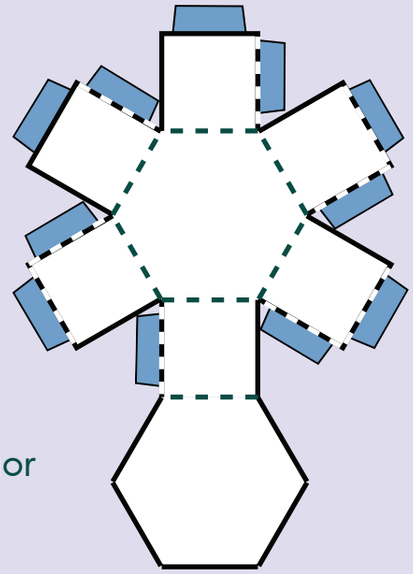

Cut out the pieces below and glue them to your prism to make a silly monster box!

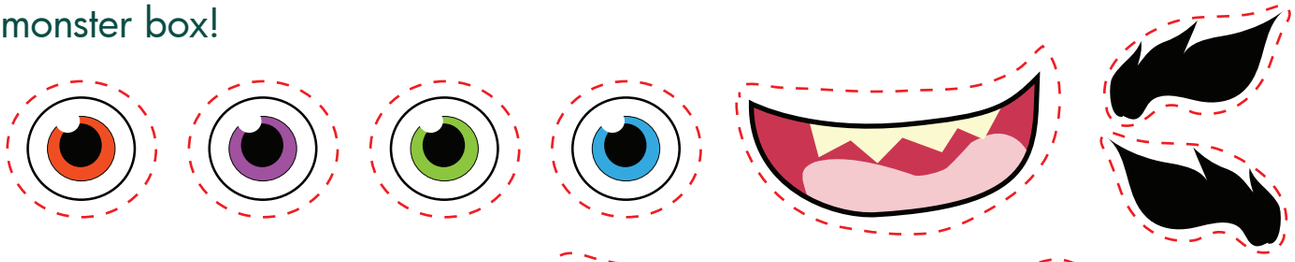

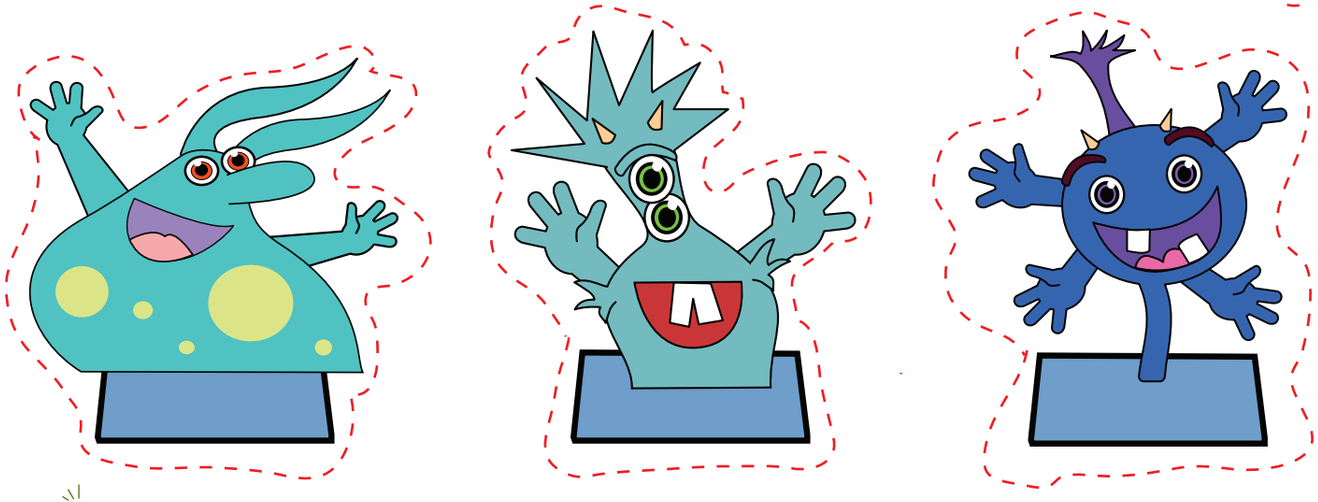

education.com Copyright © 2013-2014 by Education.com

3-

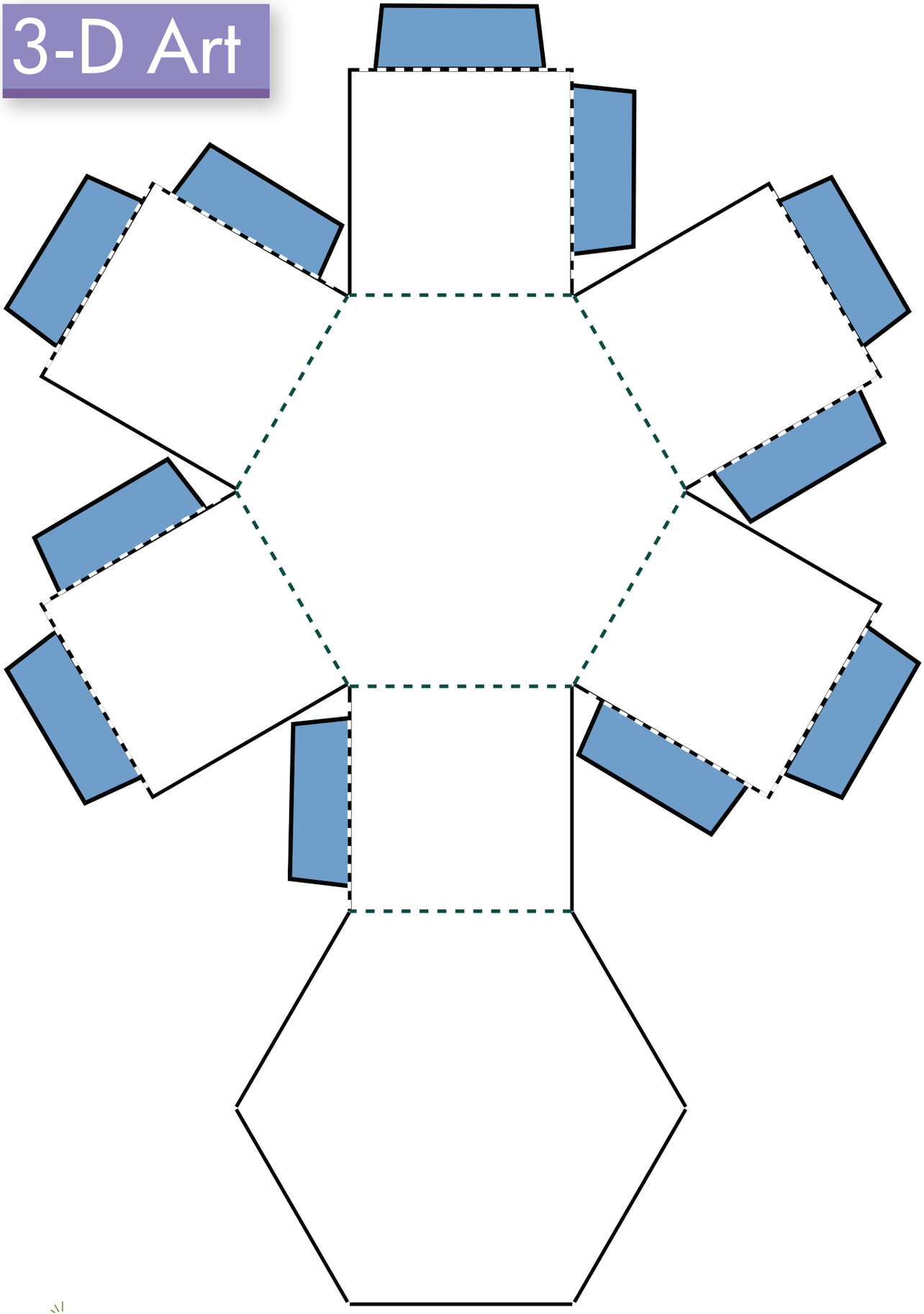

D Art

education.com Copyright © 2013-2014 by Education.com

Great job!

_____

is an Education.com math superstar

education.com