

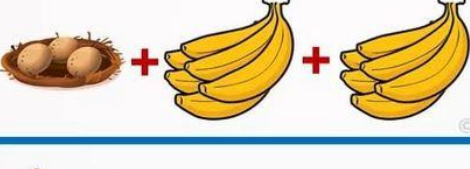



Enigmes mathématiques 2


 = 60
©ENTÉRATE DE ALGO


 = 26
©ENTÉRATE DE ALGO


 = 15
©ENTÉRATE DE ALGO


 = ??
ENTÉRATE DE ALGO

Can You Solve This?

 = 30

 = 22

 = 11

 = ?