Name : _____ Score : _____

Bar Graph - Book Reading

Sheet 1

Frank, Maria, Scott, Susan and Linda walk through the library and grabbed books on each of their interest. The data shows the number of pages read by each of them. Draw a bar graph to represent the data. Answer the questions.

Adam	Maria	Scott	Frank	Linda
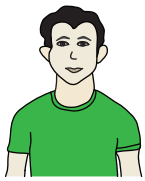	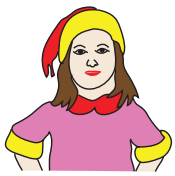	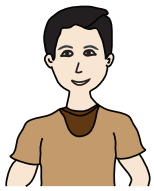	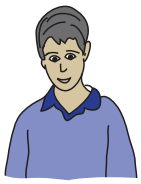	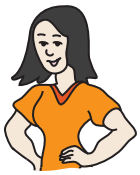
40	24	64	32	56

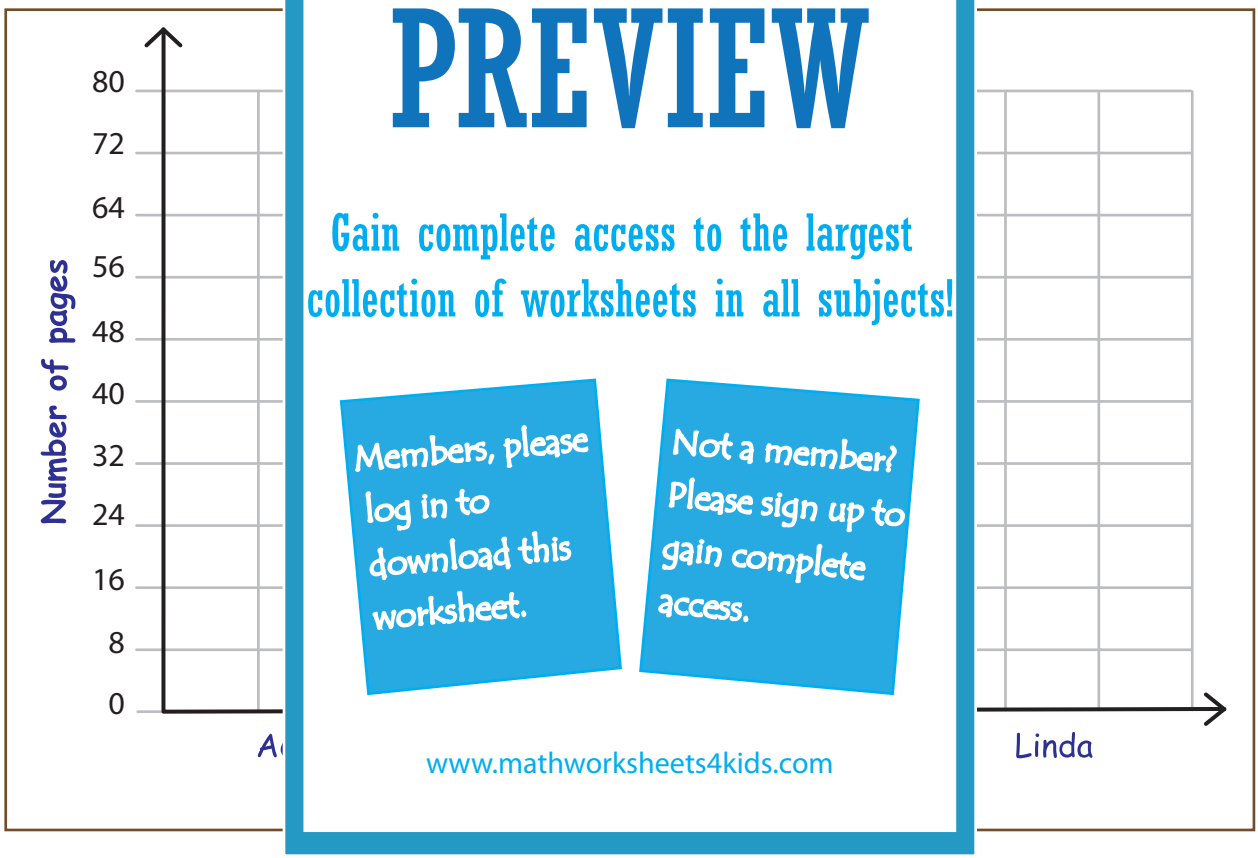

PREVIEW

Gain complete access to the largest collection of worksheets in all subjects!

Members, please log in to download this worksheet.

Not a member? Please sign up to gain complete access.

www.mathworksheets4kids.com

1) What unit of scale is used to display the number of pages read? _____

2) Write the names who have read less than 40 pages. _____

3) How many pages do Frank, Maria and Scott read in all? _____

4) If Adam and Linda read the same book, how many more pages does Adam read to reach Linda? _____

Name : _____ Score : _____

Answer Key

Bar Graph - Book Reading

Sheet 1

Frank, Maria, Scott, Susan and Linda walk through the library and grabbed books on each of their interest. The data shows the number of pages read by each of them. Draw a bar graph to represent the data. Answer the questions.

Adam	Maria	Scott	Frank	Linda
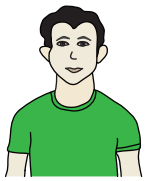	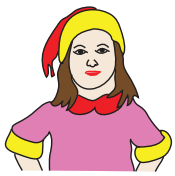	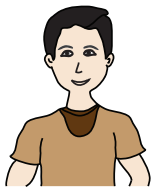	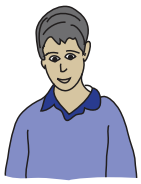	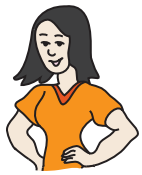
40	24	64	32	56

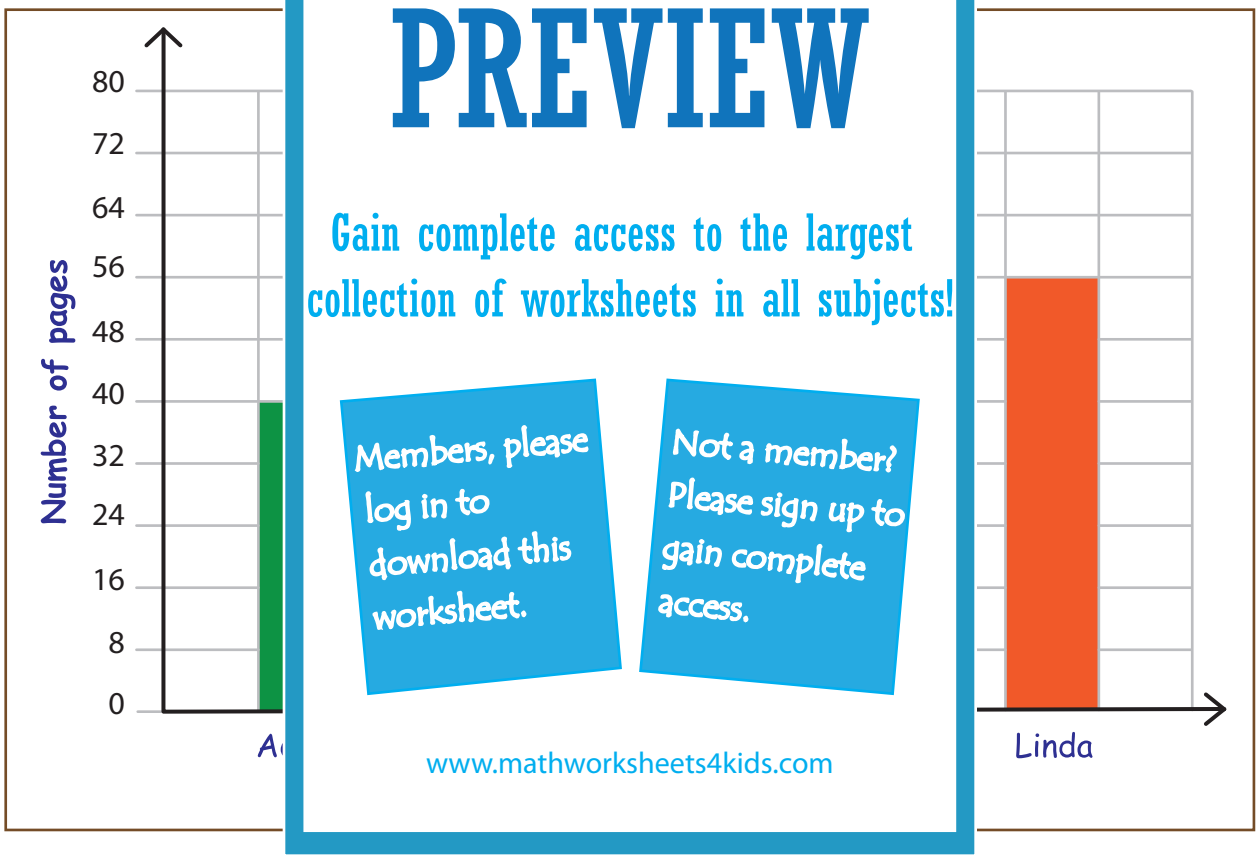

PREVIEW

Gain complete access to the largest collection of worksheets in all subjects!

Members, please log in to download this worksheet.

Not a member? Please sign up to gain complete access.

www.mathworksheets4kids.com

1) What unit of scale is used to display the number of pages read? **8 units**

2) Write the names who have read less than 40 pages. **Maria and Frank**

3) How many pages do Frank, Maria and Scott read in all? **120**

4) If Adam and Linda read the same book, how many more pages does Adam read to reach Linda? **16**