Name : _____ Score : _____

Sheet 2

Bar Graph - Favorite Soups

Tom took a survey among his classmates on their favorite soup. Draw a bar graph to represent the data given below. Answer the questions.

Vegetable Soup	Tomato Soup	Chicken Soup	Mushroom Soup
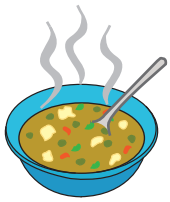	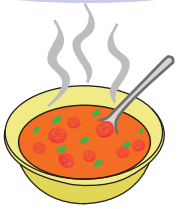	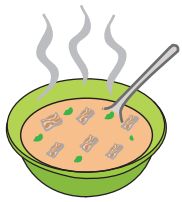	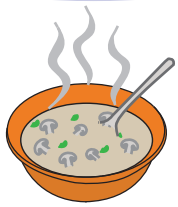
6			8

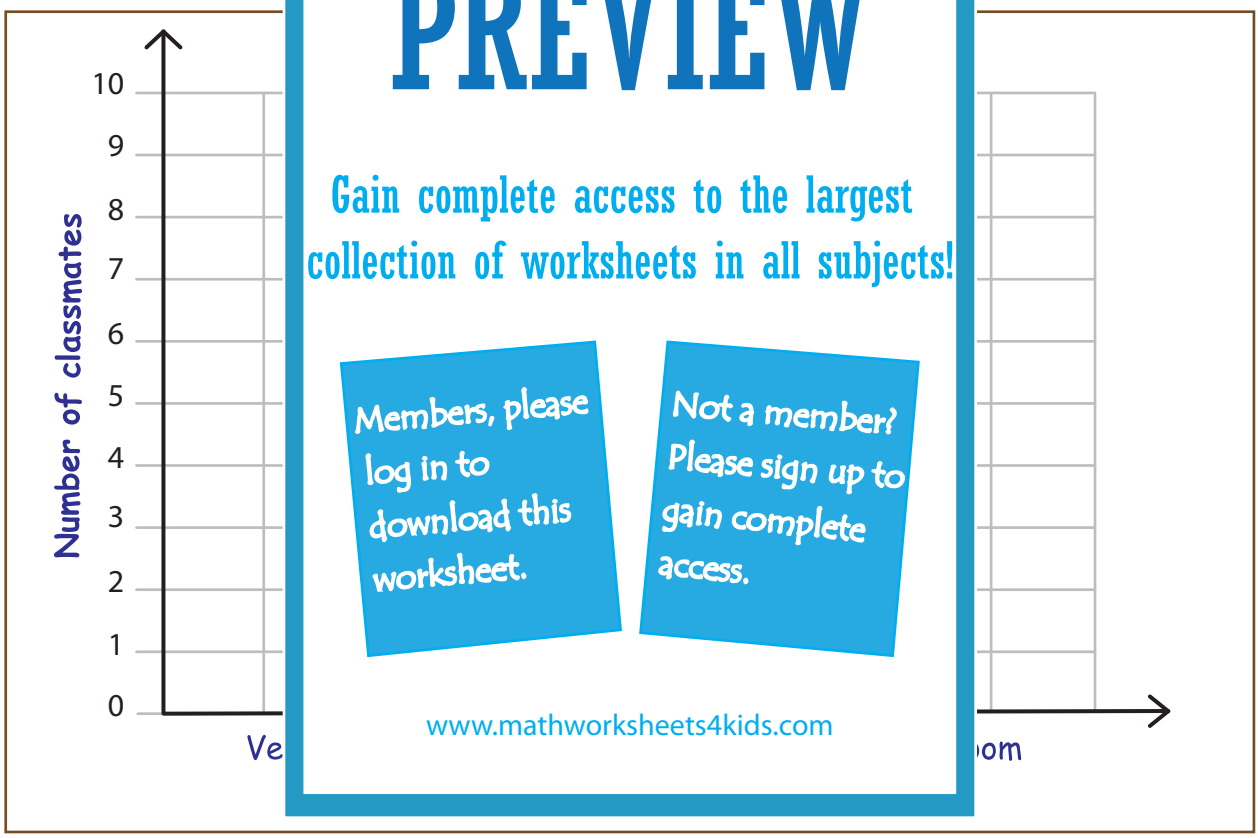

PREVIEW

Gain complete access to the largest collection of worksheets in all subjects!

Members, please log in to download this worksheet.

Not a member? Please sign up to gain complete access.

www.mathworksheets4kids.com

1) Which is the least popular soup? _____

2) How many classmates have voted for tomato soup and chicken soup altogether? _____

3) Which soup got the most number of votes? _____

4) How many classmates have participated in the survey? _____

Name : _____ Score : _____

Answer Key

Sheet 2

Bar Graph - Favorite Soups

Tom took a survey among his classmates on their favorite soup. Draw a bar graph to represent the data given below. Answer the questions.

Vegetable Soup	Tomato Soup	Chicken Soup	Mushroom Soup
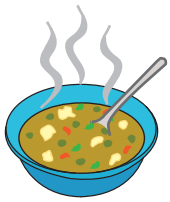	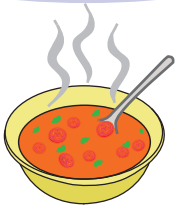	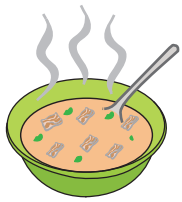	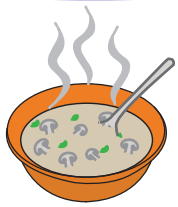
6	[illegible]	[illegible]	8

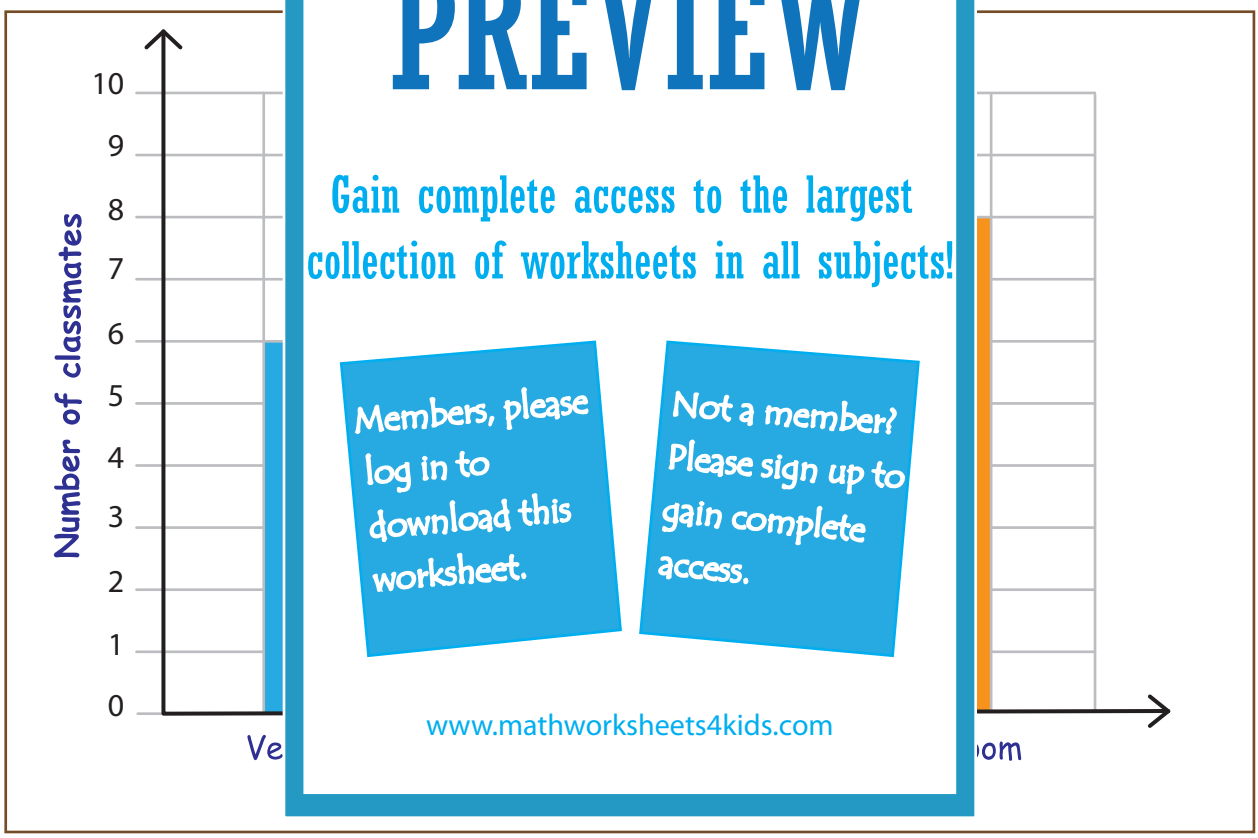

PREVIEW

Gain complete access to the largest collection of worksheets in all subjects!

Members, please log in to download this worksheet.

Not a member? Please sign up to gain complete access.

www.mathworksheets4kids.com

1) Which is the least popular soup? Tomato

2) How many classmates have voted for tomato soup and chicken soup altogether? 12

3) Which soup got the most number of votes? Chicken

4) How many classmates have participated in the survey? 26