Name : _____ Score : _____

Teacher : _____ Date : _____

Sketch Each Line and Write the Equation

1) 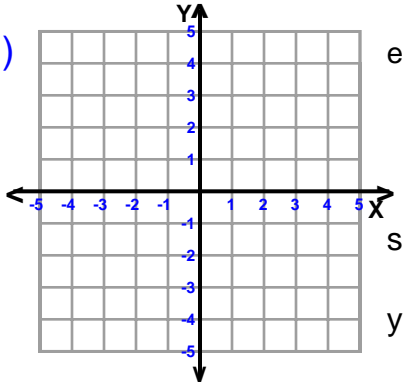

equation _____

slope (m) = $-\frac{2}{5}$

y-intercept = - 2

2) 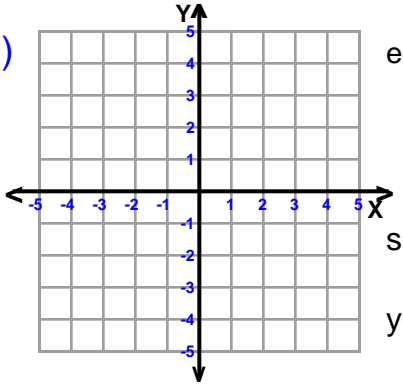

equation _____

slope (m) = $-\frac{4}{3}$

y-intercept = 1

3) 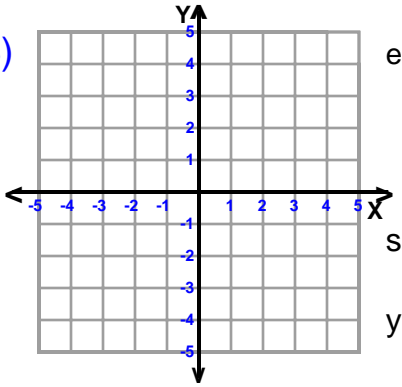

equation _____

slope (m) = - 1

y-intercept = 4

4) 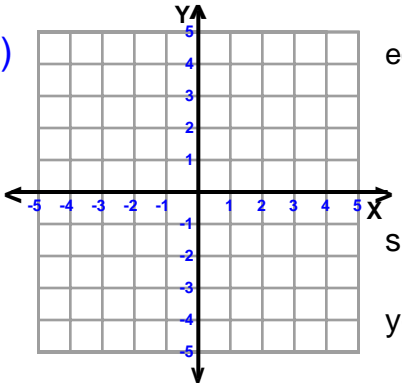

equation _____

slope (m) = 2

y-intercept = - 2

5) 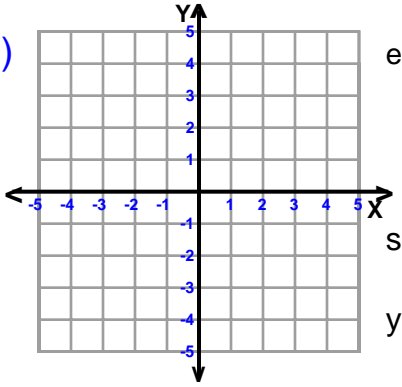

equation _____

slope (m) = $\frac{8}{3}$

y-intercept = - 5

6) 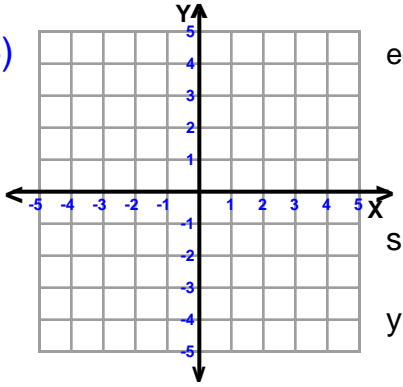

equation _____

slope (m) = $-\frac{2}{3}$

y-intercept = - 2

7) 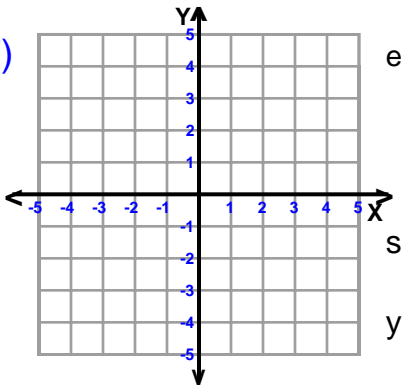

equation _____

slope (m) = - 3

y-intercept = - 3

8) 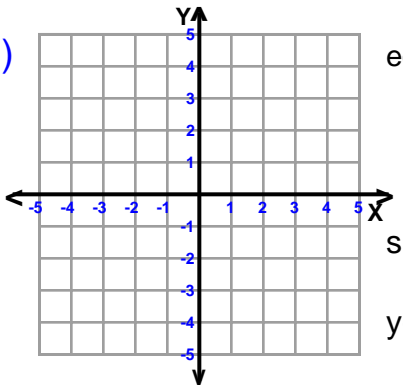

equation _____

slope (m) = $-\frac{7}{3}$

y-intercept = 4

Math-Aids.Com

Name : _____ Score : _____

Teacher : _____ Date : _____

Sketch Each Line and Write the Equation

1)

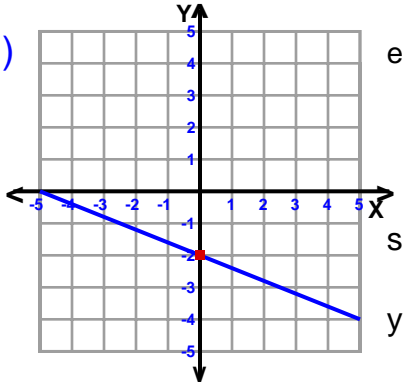

equation $y = -\frac{2}{5}x - 2$

slope (m) = $-\frac{2}{5}$

y-intercept = -2

2)

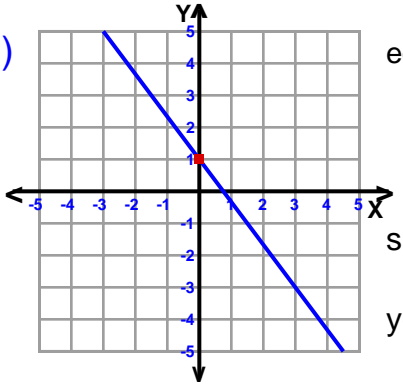

equation $y = -\frac{4}{3}x + 1$

slope (m) = $-\frac{4}{3}$

y-intercept = 1

3)

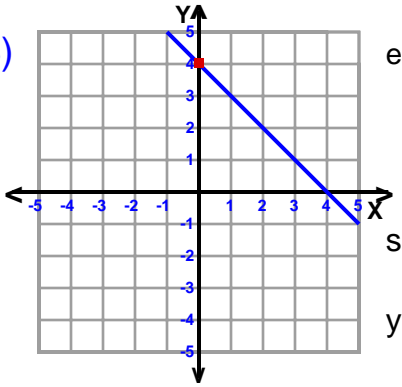

equation $y = -x + 4$

slope (m) = -1

y-intercept = 4

4)

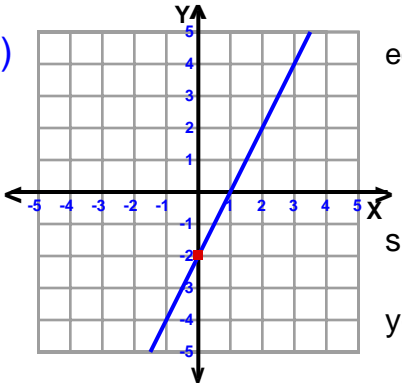

equation $y = 2x - 2$

slope (m) = 2

y-intercept = -2

5)

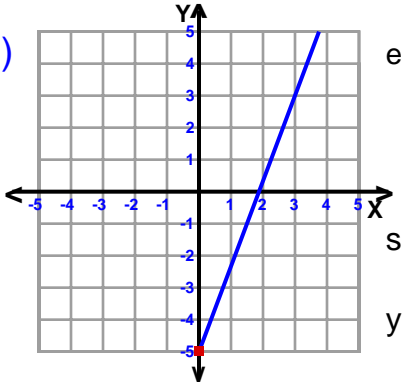

equation $y = \frac{8}{3}x - 5$

slope (m) = $\frac{8}{3}$

y-intercept = -5

6)

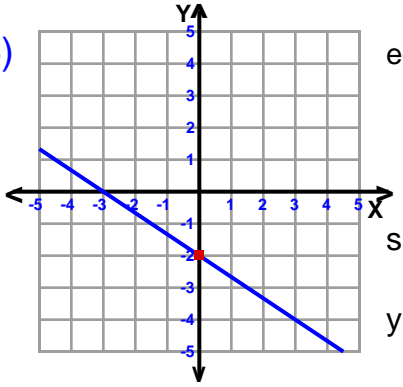

equation $y = -\frac{2}{3}x - 2$

slope (m) = $-\frac{2}{3}$

y-intercept = -2

7)

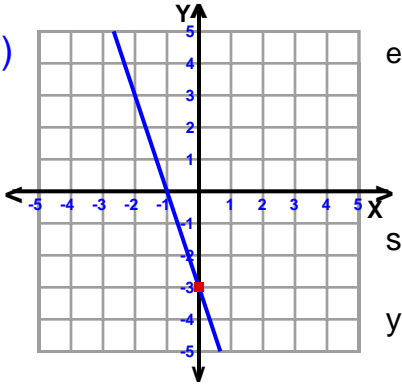

equation $y = -3x - 3$

slope (m) = -3

y-intercept = -3

8)

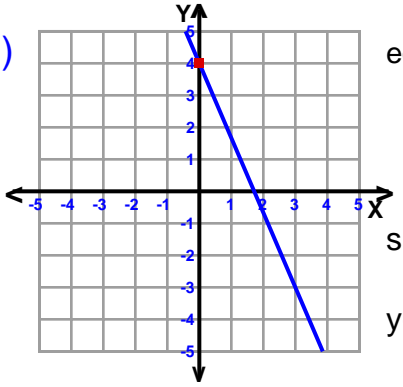

equation $y = -\frac{7}{3}x + 4$

slope (m) = $-\frac{7}{3}$

y-intercept = 4

Math-Aids.Com